EXAM DATE : 14-September-2017
EXAM NAME : SSC Examination
TOTAL MARKS : 200

EXAM START TIME : 10:00:00
EXAM DURATION : 02:00 Hrs
TOTAL NO OF QUESTIONS : 200

QID : 1 - In the following question, select the missing number from the given series.

3, 7, 13, 27, 53, ?

निम्नलिखित प्रश्न में दिए गए विकल्पों में से लुप्त अंक ज्ञात कीजिए।

3, 7, 13, 27, 53, ?
Options:
1) 107
2) 111
3) 109
4) 105
Correct Answer: 107
Candidate Answer: 107

QID : 2 - In the following question, select the missing number from the given series.

35, 50, 63, 82, ?, 122

निम्नलिखित प्रश्न में दिए गए विकल्पों में से लुप्त अंक ज्ञात कीजिए।

35, 50, 63, 82, ?, 122
Options:
1) 101
2) 99
3) 100
4) None of these
इनमें से कोई नहीं
Correct Answer: 99
Candidate Answer: 99

QID : 3 - In the following question, select the missing number from the given series.

14, 22, 37, 61, 96, ?

निम्नलिखित प्रश्न में दिए गए विकल्पों में से लुप्त अंक ज्ञात कीजिए।

14, 22, 37, 61, 96, ?
Options:
1) 152
2) 132
3) 144
4) 162
Correct Answer: 144
Candidate Answer: [NOT ANSWERED]

QID : 4 - In the following question, select the missing number from the given series.

263, 277, 290, 302, 313, ?

निम्नलिखित प्रश्न में दिए गए विकल्पों में से लुप्त अंक ज्ञात कीजिए।

263, 277, 290, 302, 313, ?
Options:
1) 323
2) 329
3) 321
4) 331
Correct Answer: 323
Candidate Answer: 323

QID : 5 - A series is given with one term missing. Select the correct alternative from the given ones that will complete the series.

ABC, EXG, ITK, ?

एक अनुक्रम दिया गया है, जिसमें से एक पद लुप्त है। दिए गए विकल्पों में से वह सही विकल्प चुनिए, जो अनुक्रम को पूरा करे।

ABC, EXG, ITK, ?
Options:
1) MPO
2) NQL
3) MPL
4) NQO
Correct Answer: MPO
Candidate Answer: MPO

QID : 6 - A series is given with one term missing. Select the correct alternative from the given ones that will complete the series.

AN, ET, IZ, OF, ?

एक अनुक्रम दिया गया है, जिसमें से एक पद लुप्त है। दिए गए विकल्पों में से वह सही विकल्प चुनिए, जो अनुक्रम को पूरा करे।

AN, ET, IZ, OF, ?
Options:
1) AL
2) UL
3) AM
4) UM
Correct Answer: UL
Candidate Answer: UM

QID : 7 - A series is given with one term missing. Select the correct alternative from the given ones that will complete the series.

ST, TV, VY, ?, CH

एक अनुक्रम दिया गया है, जिसमें से एक पद लुप्त है। दिए गए विकल्पों में से वह सही विकल्प चुनिए, जो अनुक्रम को पूरा करे।

ST, TV, VY, ?, CH
Options:
1) VC
2) YH
3) YC
4) YZ
Correct Answer: YC
Candidate Answer: YC

QID : 8 - Which word will appear **third** when arranged in order of dictionary?

1. Crumble
2. Crop
3. Croatia
4. Crow
5. Crown

शब्दकोश के अनुसार व्यवस्थित करने पर कौन सा शब्द **तीसरे** स्थान पर आएगा?

1. Crumble
2. Crop
3. Croatia
4. Crow
5. Crown
Options:
1) Crow
2) Crown
3) Crop
4) Croatia
Correct Answer: Crow
Candidate Answer: Crow

QID : 9 - Arrange the given words in the sequence in which they occur in the dictionary.

1. Home
2. House
3. Houston
4. Honor
5. Horror

निम्नलिखित शब्दों को शब्दकोश में आने वाले क्रम के अनुसार लिखें।

1. Home
2. House
3. Houston
4. Honor
5. Horror

Options:
1) 15432
2) 14523
3) 14532
4) 15423

Correct Answer: 14523

Candidate Answer: 14523

QID : 10 - Which word will appear **second** when arranged in order of dictionary?

शब्दकोश के अनुसार व्यवस्थित करने पर कौन सा शब्द **दूसरे** स्थान पर आएगा?

Options:
1) Russia
2) Rusted
3) Rumble
4) Royal

Correct Answer: Rumble

Candidate Answer: Rumble

QID : 11 - Arrange the given words in the sequence in which they occur in the dictionary.

1. Range
2. Radar
3. Race
4. Rack
5. Rant

निम्नलिखित शब्दों को शब्दकोश में आने वाले क्रम के अनुसार लिखें।

1. Range
2. Radar
3. Race
4. Rack
5. Rant

Options:
1) 34215
2) 34251
3) 32415
4) 32451

Correct Answer: 34215

Candidate Answer: 34215

QID : 12 - In the following question, select the odd number pair from the given alternatives.

निम्नलिखित प्रश्न में दिए गए विकल्पों में से विषम संख्या युग्म को चुनिए।

Options:
1) 138 – 12
2) 237 – 11
3) 438 – 15
4) 961 – 16

Correct Answer: 237 – 11

Candidate Answer: [NOT ANSWERED]

QID : 13 - In the following question, select the odd number from the given alternatives.

निम्नलिखित प्रश्न में दिए गए विकल्पों में से विषम संख्या को चुनिए।

Options:
1) 41
2) 97
3) 63
4) 59

Correct Answer: 63

Candidate Answer: 63

QID : 14 - In the following question, select the odd letters from the given alternatives.

निम्नलिखित प्रश्न में दिए गए विकल्पों में से विषम अक्षरों को चुनिए।

Options:
1) AD
2) VY
3) MQ
4) IL

Correct Answer: MQ

Candidate Answer: MQ

QID : 15 - In the following question, select the odd letters from the given alternatives.

निम्नलिखित प्रश्न में दिए गए विकल्पों में से विषम अक्षरों को चुनिए।

Options:
1) CY
2) NJ
3) RN
4) SN

Correct Answer: SN

Candidate Answer: SN

QID : 16 - In the following question, select the odd word pair from the given alternatives.

निम्नलिखित प्रश्न में दिए गए विकल्पों में से विषम शब्द युग्म को चुनिए।

Options:
1) Car – Vehicle
गाड़ी – वाहन
2) Potato – Vegetable
आलू – सब्ज़ी
3) Fruit – Grapes
फल – अंगूर
4) Square – Shape
वर्ग – आकृति

Correct Answer: Fruit – Grapes
फल – अंगूर

Candidate Answer: Fruit – Grapes
फल – अंगूर

QID : 17 - In the following question, select the odd word pair from the given alternatives.

निम्नलिखित प्रश्न में दिए गए विकल्पों में से विषम शब्द युग्म को चुनिए।

Options:
1) Organs – Body
अंग – शरीर
2) Rainbow – Colours
इंद्रधनुष – रंग
3) Book – Pages
पुस्तक – पृष्ठ
4) Tyre – Rubber
पहिया – रबर

Correct Answer: Organs – Body
अंग – शरीर

Candidate Answer: Organs – Body
अंग – शरीर

QID : 18 - In the following question, select the odd word from the given alternatives.

निम्नलिखित प्रश्न में दिए गए विकल्पों में से विषम शब्द को चुनिए।

Options:
1) Red
लाल
2) Green
हरा
3) Yellow
पीला
4) Dull
फीका

Correct Answer: Dull
फीका

Candidate Answer: Dull
फीका

QID : 19 - In the following question, select the related number from the given alternatives.

431 : 12 : : 345 : ?

निम्नलिखित प्रश्न में दिए गए विकल्पों में से संबंधित संख्या को चुनिए।

431 : 12 : : 345 : ?
Options:
1) 12
2) 60
3) 45
4) 105
Correct Answer: 60
Candidate Answer: 60

QID : 20 - In the following question, select the related number from the given alternatives.

105 : 11025 : : 109 : ?

निम्नलिखित प्रश्न में दिए गए विकल्पों में से संबंधित संख्या को चुनिए।

105 : 11025 : : 109 : ?
Options:
1) 11881
2) 18118
3) 18181
4) 11818
Correct Answer: 11881
Candidate Answer: 11881

QID : 21 - In the following question, select the related number from the given alternatives.

12 : 1726 : : 8 : ?

निम्नलिखित प्रश्न में दिए गए विकल्पों में से संबंधित संख्या को चुनिए।

12 : 1726 : : 8 : ?
Options:
1) 624
2) 510
3) 576
4) 448
Correct Answer: 510
Candidate Answer: [NOT ANSWERED]

QID : 22 - In the following question, select the related letter from the given alternatives.

A : F : : N : ?

निम्नलिखित प्रश्न में दिए गए विकल्पों में से संबंधित अक्षर को चुनिए।

A : F : : N : ?
Options:
1) T
2) S
3) U
4) R
Correct Answer: S
Candidate Answer: S

QID : 23 - In the following question, select the related letters from the given alternatives.

MD : NZ : : IK : ?

निम्नलिखित प्रश्न में दिए गए विकल्पों में से संबंधित अक्षरों को चुनिए।

MD : NZ : : IK : ?
Options:
1) RG
2) SH
3) RH
4) SG
Correct Answer: RG
Candidate Answer: [NOT ANSWERED]

QID : 24 - In the following question, select the related letters from the given alternatives.

ABC : EXI : : NOS : ?

निम्नलिखित प्रश्न में दिए गए विकल्पों में से संबंधित अक्षरों को चुनिए।

ABC : EXI : : NOS : ?
Options:
1) SJU
2) RKY
3) TKV
4) TJV
Correct Answer: RKY
Candidate Answer: RKY

QID : 25 - In the following question, select the related word from the given alternatives.

Close : Open : : Ascend : ?

निम्नलिखित प्रश्न में दिए गए विकल्पों में से संबंधित शब्द को चुनिए।

बंद : खुला : : ऊपर जाना : ?
Options:
1) Bottom
तल
2) Move
हिलना
3) Descend
नीचे आना
4) Walk
चलना
Correct Answer: Descend
नीचे आना
Candidate Answer: Descend
नीचे आना

QID : 26 - In the following question, select the related word from the given alternatives.

Soil : Earth : : Clouds : ?

निम्नलिखित प्रश्न में दिए गए विकल्पों में से संबंधित शब्द को चुनिए।

मृदा : पृथ्वी : : बादल : ?
Options:
1) Sky
आकाश
2) Rain
वर्षा
3) Black
काला
4) Thunder
गरजना
Correct Answer: Sky
आकाश
Candidate Answer: Sky
आकाश

QID : 27 - In the following question, select the related word pair from the given alternatives.

Rose : Flower : : ? : ?

निम्नलिखित प्रश्न में दिए गए विकल्पों में से संबंधित शब्द युग्म को चुनिए।

गुलाब : फूल : : ? : ?
Options:
1) Road : Land
सड़क : भूमि
2) Mustard : Yellow
सरसों : पीला
3) Garden : Plants
बगीचा : पौधे
4) Banyan : Tree
बरगद : वृक्ष
Correct Answer: Banyan : Tree
बरगद : वृक्ष
Candidate Answer: Banyan : Tree
बरगद : वृक्ष

QID : 28 - If **14 # 13 = 9** and **27 # 36 = 18**, then **46 # 31 = ?**

यदि **14 # 13 = 9** तथा **27 # 36 = 18** हो, तो **46 # 31 = ?**

Options:
1) 11
2) 14
3) 17
4) 18

Correct Answer: 14

Candidate Answer: 14

QID : 29 - By interchanging which two signs the equation will be correct?

19 + 36 x 12 ÷ 4 – 26 = 5

किन दो चिह्नों को आपस में परस्पर बदलने पर समीकरण सही हो जाएगा?

19 + 36 x 12 ÷ 4 – 26 = 5

Options:
1) + and –
+ तथा –
2) ÷ and –
÷ तथा –
3) x and ÷
x तथा ÷
4) + and x
+ तथा x

Correct Answer: x and ÷
x तथा ÷

Candidate Answer: x and ÷
x तथा ÷

QID : 30 - In the following question, select the word which cannot be formed using the letters of the given word.

ENTERTAINMENT

निम्नलिखित विकल्पों में से वह शब्द चुनिए जो दिए गए शब्द के अक्षरों का प्रयोग करके नहीं बनाया जा सकता।

ENTERTAINMENT

Options:
1) TERMINATE
2) TERMINAL
3) RETAIN
4) RETINA

Correct Answer: TERMINAL

Candidate Answer: TERMINAL

QID : 31 - In the following question, select the word which cannot be formed using the letters of the given word.

UNNECESSARILY

निम्नलिखित विकल्पों में से वह शब्द चुनिए जो दिए गए शब्द के अक्षरों का प्रयोग करके नहीं बनाया जा सकता।

UNNECESSARILY

Options:
1) RAINY
2) CRANE
3) LUNAR
4) CREATE

Correct Answer: CREATE

Candidate Answer: CREATE

QID : 32 - In the following question below are given some statements followed by some conclusions. Taking the given statements to be true even if they seem to be at variance from commonly known facts, read all the conclusions and then decide which of the given conclusion logically follows the given statements.

Statements:
I. All red are pen.
II. No pen is white.

Conclusions:
I. No white is pen.
II. No red is white.
III. All pens are red.

नीचे दिए गए प्रश्न में कुछ कथन और उनके बाद उन कथनों पर आधारित कुछ निष्कर्ष दिए गए हैं, हालांकि उनमें सामान्य ज्ञात तथ्यों से भिन्नता हो सकती है। सभी निष्कर्ष पढ़ें और फिर निर्धारित करें कि दिए गए कौन से निष्कर्ष, दिए गए कथनों के आधार पर युक्तिसंगत हैं।

कथन:
I. सभी लाल कलम हैं।
II. कोई कलम सफेद नहीं है।

निष्कर्ष:
I. कोई सफेद कलम नहीं है।
II. कोई लाल सफेद नहीं है।
III. सभी कलम लाल हैं।

Options:
1) Only I and III
केवल I तथा III
2) Only I and II
केवल I तथा II
3) Only II and III
केवल II तथा III
4) All conclusions follow.
सभी निष्कर्ष सही हैं।

Correct Answer: Only I and II
केवल I तथा II

Candidate Answer: Only I and II
केवल I तथा II

QID : 33 - In the following question below are given some statements followed by some conclusions. Taking the given statements to be true even if they seem to be at variance from commonly known facts, read all the conclusions and then decide which of the given conclusion logically follows the given statements.

Statements:
I. Some red are blue.
II. Some blue are plates.

Conclusions:
I. Some red are plates.
II. Some plates are red.
III. Some plates are blue.

नीचे दिए गए प्रश्न में कुछ कथन और उनके बाद उन कथनों पर आधारित कुछ निष्कर्ष दिए गए हैं, हालांकि उनमें सामान्य ज्ञात तथ्यों से भिन्नता हो सकती है। सभी निष्कर्ष पढ़ें और फिर निर्धारित करें कि दिए गए कौन से निष्कर्ष, दिए गए कथनों के आधार पर युक्तिसंगत हैं।

कथन:
I. कुछ लाल नीले हैं।
II. कुछ नीले प्लेट हैं।

निष्कर्ष:
I. कुछ लाल प्लेट हैं।
II. कुछ प्लेट लाल हैं।
III. कुछ प्लेट नीले हैं।

Options:
1) Only I and II
केवल I तथा II
2) Only II and III
केवल II तथा III
3) Only III
केवल III
4) No conclusion follows.
कोई भी निष्कर्ष सही नहीं है।

Correct Answer: Only III
केवल III

Candidate Answer: Only III
केवल III

QID : 34 - In a certain code language, "**STRAIGHT**" is written as "**VQUXLDKQ**" and "**BLAMED**" is written as "**EIDJHA**". How is "**ROSTER**" written in that code language?

एक विशिष्ट कोड भाषा में, "**STRAIGHT**" को "**VQUXLDKQ**" तथा "**BLAMED**" को "**EIDJHA**" लिखा जाता है। इस कोड भाषा में "**ROSTER**" को किस प्रकार लिखा जाएगा?

Options:
1) ULVQHO
2) VLUQHN
3) UMVPHN
4) UMVPHO

Correct Answer: ULVQHO

Candidate Answer: ULVQHO

QID : 35 - In a certain code language, "**QUESTION**" is written as "**JFVHGRLM**" and "**ANSWER**" is written as "**ZMHDVI**". How is "**PROBLEM**" written in that code language?

एक विशिष्ट कोड भाषा में, "**QUESTION**" को "**JFVHGRLM**" तथा "**ANSWER**" को "**ZMHDVI**" लिखा जाता है। इस कोड भाषा में "**PROBLEM**" को किस प्रकार लिखा जाएगा?

Options:
1) JHKYOVN
2) KIKXOVN
3) JHKXOUM
4) KILYOVN

Correct Answer: KILYOVN

Candidate Answer: KILYOVN

QID : 36 -

In the following question, select the letter which can be placed at the sign of question mark (?) from the given alternatives.

निम्नलिखित प्रश्न में दिए गए विकल्पों में से प्रश्न चिह्न (?) के स्थान पर आने वाले अक्षर को चुनिए।

A	D	G
K	N	Q
U	X	?

Options:
1) Z
2) A
3) B
4) Y

Correct Answer: A

Candidate Answer: A

QID : 37 -

In the following question, select the number which can be placed at the sign of question mark (?) from the given alternatives.

निम्नलिखित प्रश्न में दिए गए विकल्पों में से प्रश्न चिह्न (?) के स्थान पर आने वाली संख्या को चुनिए।

4	5	8
3	12	?
5	13	17

Options:
1) 15
2) 12
3) 13
4) 9

Correct Answer: 15

Candidate Answer: [NOT ANSWERED]

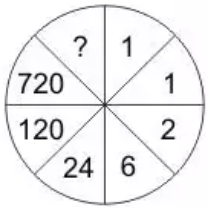

QID : 38 -

In the following question, select the number which can be placed at the sign of question mark (?) from the given alternatives.

निम्नलिखित प्रश्न में दिए गए विकल्पों में से प्रश्न चिह्न (?) के स्थान पर आने वाली संख्या को चुनिए।

Options:
1) 1000
2) 5760
3) 4320
4) 5040

Correct Answer: 5040

Candidate Answer: 5040

QID : 39 -

In the following question, select the number which can be placed at the sign of question mark (?) from the given alternatives.

निम्नलिखित प्रश्न में दिए गए विकल्पों में से प्रश्न चिह्न (?) के स्थान पर आने वाली संख्या को चुनिए।

4	12
120	24

?	24
240	48

6	18
180	36

Options:
1) 6
2) 8
3) 4
4) 12

Correct Answer: 8

Candidate Answer: 8

QID : 40 - Aman's rank is 10th from top and 12th from bottom in a row of people. How many people are there in the row?

व्यक्तियों की एक पंक्ति में, अमन का स्थान ऊपर से 10-वाँ तथा नीचे से 12-वाँ है। पंक्ति में कुल कितने व्यक्ति है?

Options:
1) 21
2) 22
3) 15
4) 18

Correct Answer: 21

Candidate Answer: 21

QID : 41 - Ratio of present ages of A and B is 4 : 5. After 5 years age of B will be 35 years. What is the present age (in years) of A?

A तथा B की वर्तमान आयु का अनुपात 4 : 5 है। 5 वर्ष पश्चात B की आयु 35 वर्ष होगी। A की वर्तमान आयु (वर्षों में) क्या है?

Options:
1) 24
2) 29
3) 26
4) 31

Correct Answer: 24

Candidate Answer: 24

QID : 42 - A is father of B. B is daughter of C. D is brother of B. N is sister of C. How is B related to N?

A, B का पिता है। B, C की पुत्री है। D, B का भाई है। N, C की बहन है। B, N से किस प्रकार संबंधित है?

Options:
1) Daughter
पुत्री
2) Niece
भतीजी
3) Mother
माता
4) Sister
बहन

Correct Answer: Niece
भतीजी

Candidate Answer: Niece
भतीजी

QID : 43 - Rohini walks 10 km north and turns right. She walks 10 km and then turns left. She walks 10 km and then turns right and walks 10 km more. How far (in km) is she from her starting point?

रोहिणी 10 कि.मी. उत्तर की ओर चलती है तथा दायीं ओर मुड़ती है। वह 10 कि.मी. चलती है तथा फिर बायीं ओर मुड़ती है। वह 10 कि.मी. चलती है तथा फिर दायीं ओर मुड़कर 10 कि.मी. और चलती है। वह अपने आरंभिक बिन्दु से कितनी दूर (कि.मी. में) है?

Options:
1) 20
2) 10√2
3) 20√2
4) 40

Correct Answer: 20√2

Candidate Answer: 20√2

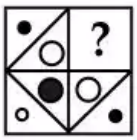

QID : 44 -

Which answer figure will complete the pattern in the question figure?

कौन सी उत्तर आकृति प्रश्न आकृति के प्रतिरूप को पूरा करेगी?

Options:
1)
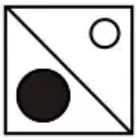
2)
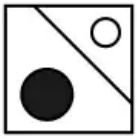
3)
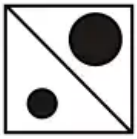
4)
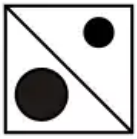

Correct Answer:

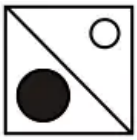

Candidate Answer:

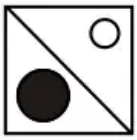

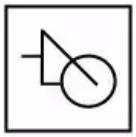

QID : 45 -

From the given answer figures, select the one in which the question figure is hidden/embedded.

दी गई उत्तर आकृतियों में से उस उत्तर आकृति को चुनिए जिस में प्रश्न आकृति निहित है।

Options:

1)

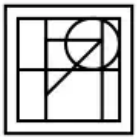

2)

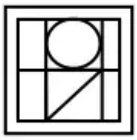

3)

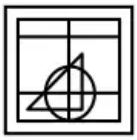

4)

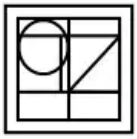

Correct Answer:

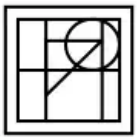

Candidate Answer:

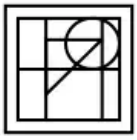

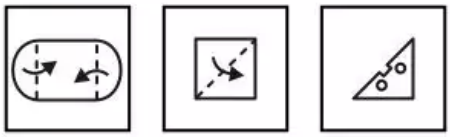

QID : 46 -

A piece of paper is folded and punched as shown below in the question figures. From the given answer figures, indicate how it will appear when opened?

नीचे के प्रश्न आकृतियों में दिखाए अनुसार कागज को मोड़कर छेदने तथा खोलने के बाद वह किस उत्तर आकृति जैसा दिखाई देगा?

Options:

1)

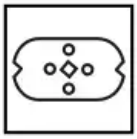

2)

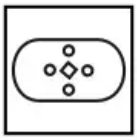

3)

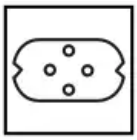

4)

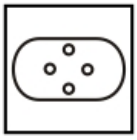

Correct Answer:

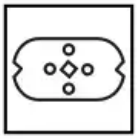

Candidate Answer:

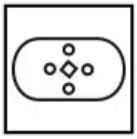

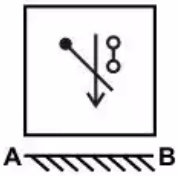

QID : 47 -

If a mirror is placed on the line AB, then which of the answer figures is the right image of the given figure?

यदि एक दर्पण को AB रेखा पर रखा जाए, तो दी गई उत्तर आकृतियों में से कौन सी आकृति प्रश्न आकृति की सही प्रतिबिम्ब होगी?

Options:

1)

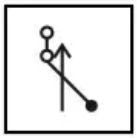

2)

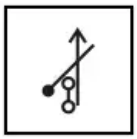

3)

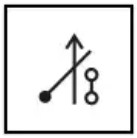

4)

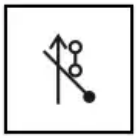

Correct Answer:

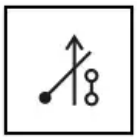

Candidate Answer:

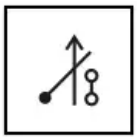

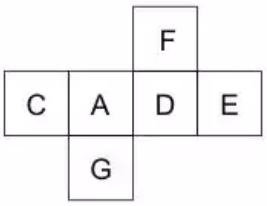

QID : 48 -

In the given figure, what will come opposite to face containing 'A'?

दी गई आकृति में, 'A' युक्त फलक के विपरित क्या आयेगा?

Options:
1) E
2) D
3) C
4) G
Correct Answer: E
Candidate Answer: E

QID : 49 -

A word is represented by only one set of numbers as given in any one of the alternatives. The sets of numbers given in the alternatives are represented by two classes of alphabets as shown in the given two matrices. The columns and rows of **Matrix-I** are numbered from 0 to 4 and that of **Matrix-II** are numbered from 5 to 9. A letter from these matrices can be represented first by its row and next by its column, for example, **'J'** can be represented by 42, 87, etc., and **'N'** can be represented by 04, 89, etc. Similarly, you have to identify the set for the word **"EXACT"**.

एक शब्द केवल एक संख्या-समूह द्वारा दर्शाया गया है, जैसा कि विकल्पों में से किसी एक में दिया गया है। विकल्पों में दिए गए संख्या-समूह अक्षरों के दो वर्गों द्वारा दर्शाए गए हैं, जैसा कि दिए गए दो आव्यूहों में है। **आव्यूह-I** के स्तम्भ और पंक्ति की संख्या 0 से 4 है और **आव्यूह-II** की 5 से 9। इन आव्यूहों से एक अक्षर को पहले उसकी पंक्ति और बाद में स्तम्भ संख्या द्वारा दर्शाया जा सकता है। उदाहरण के लिए **'J'** को 42, 87 आदि द्वारा दर्शाया जा सकता है तथा **'N'** को 04, 89, आदि द्वारा दर्शाया जा सकता है। इसी तरह से आपको प्रश्न में दिए शब्द **"EXACT"** के लिए समूह को पहचानना है।

Matrix-I
आव्यूह-I

	0	1	2	3	4
0	A	E	T	S	N
1	L	M	I	C	I
2	U	E	S	V	X
3	D	G	W	L	R
4	O	K	J	C	Z

Matrix-II
आव्यूह-II

	5	6	7	8	9
5	Z	G	W	I	Q
6	Y	M	B	T	A
7	L	Q	Z	Y	D
8	F	E	J	T	N
9	U	I	Y	V	X

Options:
1) 01, 42, 00, 88, 02
2) 21, 24, 31, 02, 44
3) 86, 99, 69, 13, 68
4) 23, 24, 21, 43, 88
Correct Answer: 86, 99, 69, 13, 68
Candidate Answer: 86, 99, 69, 13, 68

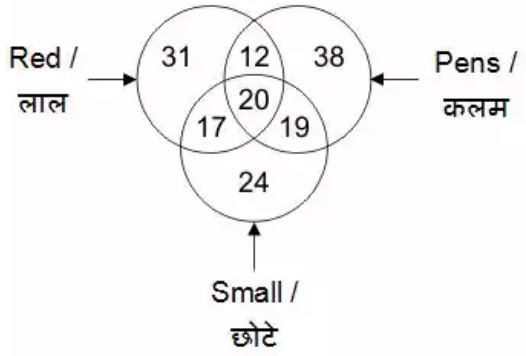

QID : 50 -

In the given figure, how many red are pens?

दी गई आकृति में, कितने लाल कलम हैं?

Options:
1) 12
2) 32
3) 20
4) 29

Correct Answer: 32

Candidate Answer: 12

QID : 51 - What was the main aim of First Five Year Plan?

पहली पंचवर्षीय योजना का मुख्य उद्देश्य क्या था?

Options:
1) Self–dependent
आत्म निर्भर
2) Industrial growth
औद्योगिक विकास
3) Economic growth
आर्थिक विकास
4) Agricultural growth
कृषि विकास

Correct Answer: Agricultural growth
कृषि विकास

Candidate Answer: Economic growth
आर्थिक विकास

QID : 52 - "Detroit" is famous for which of the following Industries?

"डेट्रोइट" निम्नलिखित उद्योगों में से किसके लिए प्रसिद्ध है?

Options:
1) Textiles
वस्त्र
2) Cement
सीमेंट
3) Steel
इस्पात
4) Automobile
ऑटोमोबाइल

Correct Answer: Automobile
ऑटोमोबाइल

Candidate Answer: [NOT ANSWERED]

QID : 53 - When does the problem of unfavourable balance of payments arise?

अवांछनीय भुगतान संतुलन की समस्या कब होती है?

Options:
1) imports > exports
आयात> निर्यात
2) exports = imports
निर्यात = आयात
3) inflation decreases
मुद्रास्फीति घट जाती है
4) No opiton is correct.
कोई भी विकल्प सही नहीं है।

Correct Answer: imports > exports
आयात> निर्यात

Candidate Answer: imports > exports
आयात> निर्यात

QID : 54 - Which one among the following formulates the fiscal policy in India ?

निम्नलिखित में से कौन सा भारत में राजकोषीय नीति तैयार करता है?

Options:
1) Planning Commission
योजना आयोग
2) Finance Commission
वित्त आयोग
3) Reserve Bank of India
भारतीय रिजर्व बैंक
4) Ministry of Finance
वित्त मत्रांलय

Correct Answer: Ministry of Finance
वित्त मत्रांलय

Candidate Answer: Planning Commission
योजना आयोग

QID : 55 - When the first elected Lok Sabha came into existence in India?

भारत में पहली निर्वाचित लोकसभा अस्तित्व में कब आई थी?

Options:
1) January, 1952
जनवरी, 1952
2) April, 1952
अप्रैल, 1952
3) November, 1950
नवंबर, 1 9 50
4) November, 1949
नवंबर, 1 9 4 9

Correct Answer: April, 1952
अप्रैल, 1952

Candidate Answer: [NOT ANSWERED]

QID : 56 - What is the function of political pressure group in democracy?

लोकतंत्र में राजनीतिक दबाव समूह का कार्य क्या है?

Options:
1) Government formation
सरकार बनाना
2) Pressurize the government for its own interest
अपनी हितपूर्ति के लिए सरकार पर दबाव डालना
3) Pressurizing the government for the sake of people
जनहितार्थ सरकार पर दबाव डालना
4) Making midterm elections
मध्यावधि चुनाव करवाना

Correct Answer: Pressurizing the government for the sake of people
जनहितार्थ सरकार पर दबाव डालना

Candidate Answer: [NOT ANSWERED]

QID : 57 - Which of the following is considered to be the most influential on the Constitution of India?

भारत के संविधान के ऊपर सबसे अधिक प्रभाव निम्नलिखित में से किसका माना जाता है?

Options:
1) Constitution of USA
यूएसए का संविधान
2) Constitution of Soviet Russia
सोवियत रूस का संविधान
3) British constitution
ब्रिटिश संविधान
4) Government of India Act, 1935
भारत सरकार अधिनियम, 1935

Correct Answer: Government of India Act, 1935
भारत सरकार अधिनियम, 1935

Candidate Answer: [NOT ANSWERED]

QID : 58 - To whom does the President address his resignation letter?

राष्ट्रपति अपना इस्तीफा किसे संबोधित कर देता है?

Options:
1) Vice-President
उपाध्यक्ष
2) Prime Minister
प्रधानमंत्री
3) Speaker, Lok Sabha
अध्यक्ष, लोक सभा
4) Chief Justice of Supreme Court
सुप्रीम कोर्ट के मुख्य न्यायाधीश

Correct Answer: Vice-President
उपाध्यक्ष

Candidate Answer: Vice-President
उपाध्यक्ष

QID : 59 - Who determines the term and membership of the Central Council of Ministers?

केन्द्रीय मंत्रिपरिषद का पद और सदस्यता कौन निर्धारित करता है?

Options:
1) Home Minister
ग्रह मंत्री
2) President of ruling party
शासक दल के अध्यक्ष
3) President of India
भारत के राष्ट्रपति
4) Vice President
उपराष्ट्रपति

Correct Answer: President of India
भारत के राष्ट्रपति

Candidate Answer: President of ruling party
शासक दल के अध्यक्ष

QID : 60 - By which Constitutional Amendment has the right to property been scrapped as a Fundamental Right?

किस संवैधानिक संशोधन में संपत्ति का अधिकार मौलिक अधिकार के रूप में खत्म कर दिया गया?

Options:
1) 42nd
42 वें
2) 43rd
43 वें
3) 44th
44 वें
4) 45th
45 वें

Correct Answer: 44th
44 वें

Candidate Answer: [NOT ANSWERED]

QID : 61 - During which dynasty, Mahabalipuram temple was constructed?

किस राजवंश के दौरान महाबलीपुरम मंदिर का निर्माण किया गया था?

Options:
1) Gupta Dynasty
गुप्त राजवंश
2) Pallava Dynasty
पल्लव राजवंश
3) Chola Dynasty
चोल राजवंश
4) Chalukya Dynasty
चालुक्य राजवंश

Correct Answer: Pallava Dynasty
पल्लव राजवंश

Candidate Answer: [NOT ANSWERED]

QID : 62 - With which Movement Mahatma Gandhi entered into Indian Politics ?

महात्मा गांधी ने किस आंदोलन से भारतीय राजनीति में प्रवेश किया?

Options:
1) Surat Session
सूरत सत्र
2) Champaran Movement
चंपारण आंदोलन
3) Dandi March
दांडी मार्च
4) Civil Disobidence
सिविल असहयोग

Correct Answer: Champaran Movement
चंपारण आंदोलन

Candidate Answer: Champaran Movement
चंपारण आंदोलन

QID : 63 - Which amongst the following Sultans of Delhi established several cities in North India?

निम्नलिखित दिल्ली के सुल्तानों में से किसने उत्तर भारत में कई शहरों की स्थापना की?

Options:
1) Balban
बलबन
2) Alauddin Khilji
अलाउद्दीन खिलजी
3) Firoz Shah Tughlaq
फिरोज शाह तुगलक
4) Ibrahim Lodhi
इब्राहिम लोढ़ी

Correct Answer: Firoz Shah Tughlaq
फिरोज शाह तुगलक

Candidate Answer: [NOT ANSWERED]

QID : 64 - Who among the following Governor-General introduced the policy of 'Doctrine of Lapse' during the British Administration?

ब्रिटिश प्रशासन के दौरान निम्नलिखित में से किस गवर्नर-जनरल ने 'हड़प नीति' अपनाया था?

Options:
1) Lord Cornawallis
लॉर्ड कार्नवालिस
2) Lord Hastings
लॉर्ड हेस्टिंग्स
3) Lord William Bentick
लॉर्ड विलियम बेंटिक
4) Lord Dalhousie
लॉर्ड डलहौजी

Correct Answer: Lord Dalhousie
लॉर्ड डलहौजी

Candidate Answer: [NOT ANSWERED]

QID : 65 - Ahom tribes is which of the following states of India?

अहोम जनजाति भारत के किस राज्य से सम्बंधित है?

Options:
1) Assam
असम
2) Andhra Pradesh
आंध्र प्रदेश
3) Madhya Pradesh
मध्य प्रदेश
4) Jharkhand
झारखंड

Correct Answer: Assam
असम

Candidate Answer: [NOT ANSWERED]

QID : 66 -

Which among the following is the tallest dam of the India?

निम्नलिखित में से कौन सा भारत का सबसे बड़ा बांध है?

Options:
1) Indira Sagar dam
इंदिरा सागर बांध
2) Tehri dam
टिहरी बांध
3) Mettur dam
मेट्टुर बांध
4) Koyna dam
कोन्या बांध

Correct Answer: Tehri dam
टिहरी बांध

Candidate Answer: Tehri dam
टिहरी बांध

QID : 67 - What is called the line on map joining places having equal pressure zones?

मानचित्र पर समान दबाव क्षेत्रों वाली रेखा को क्या कहा जाता है?

Options:
1) Isobar
आइसोबार
2) Isohaline
आइसोहेलिन
3) Isotherm
आइसोथर्म
4) Isohyte
आइसोहाईल

Correct Answer: Isobar
आइसोबार

Candidate Answer: [NOT ANSWERED]

QID : 68 - As one moves from the polar region towards equator the diversity of plant and animal species _____.

ध्रुवीय क्षेत्र से भूमध्य रेखा की ओर जाने पर पौधे और पशु प्रजातियों की विविधता _____।

Options:
1) increases
बढ़ती हैं
2) decreases
कम हो जाती हैं
3) no changes
कोई बदलाव नहीं होता है
4) No opiton is correct.
कोई भी विकल्प सही नहीं है

Correct Answer: increases
बढ़ती हैं

Candidate Answer: increases
बढ़ती हैं

QID : 69 - What is the main constituent of the human bone?

मानव हड्डी का मुख्य घटक क्या है?

Options:
1) Phosphorus
फास्फोरस
2) Calcium
कैल्शियम
3) Zinc
जस्ता
4) Iron
लोहा

Correct Answer: Calcium
कैल्शियम

Candidate Answer: Calcium
कैल्शियम

QID : 70 - Tracoma disease is related to which of the following organs?

ट्रैकोमा बीमारी निम्नलिखित में से किस अंग से संबंधित है?

Options:
1) Nose
नाक
2) Ear
कान
3) Tooth
दांत
4) Eye
आंख

Correct Answer: Eye
आंख

Candidate Answer: [NOT ANSWERED]

QID : 71 - Which of the four blood groups, A, AB, B and O is called universal donor?

चार रक्त समूह- ए, एबी, बी और ओ में से किसे सार्वभौमिक दाता कहा जाता है?

Options:
1) O
ओ
2) A
ए
3) B
बी
4) AB
एबी

Correct Answer: O
ओ

Candidate Answer: O
ओ

QID : 72 - Night blindness is caused by the deficieney of which of the following?

रतौंधी किस की कमी के कारण होता है?

Options:
1) Vitamin B
विटामिन बी
2) Vitamin A
विटामिन ए
3) Vitamin C
विटामिन सी
4) Vitamin D
विटामिन डी

Correct Answer: Vitamin A
विटामिन ए

Candidate Answer: Vitamin D
विटामिन डी

QID : 73 - Seeds can best be preserved in which condition?

बीजों को किस स्थिति में संरक्षित किया जा सकता है?

Options:
1) Cool and wet conditions
ठण्ड और नम स्थिति
2) Hot and dry conditions
गर्म और शुष्क स्थिति
3) Cool and dry conditions
ठण्ड और शुष्क स्थिति
4) Hot and wet conditions
गर्म और नम परिस्थितियां

Correct Answer: Cool and dry conditions
ठण्ड और शुष्क स्थिति

Candidate Answer: Hot and dry conditions
गर्म और शुष्क स्थिति

QID : 74 - Which part of coconut is eatable?

नारियल का कौन सा भाग खाने योग्य होता है?

Options:
1) Endosperm
भ्रूणपोष
2) Mesocarp
मध्य फलभित्ति
3) Endocarp
अन्तःफलभित्ति
4) Exocarp
बाह्य फलभित्ति

Correct Answer: Endosperm
भ्रूणपोष

Candidate Answer: Endocarp
अन्तःफलभित्ति

QID : 75 - The current flows in a telephone line is _____.

टेलीफोन लाइन में बहने वाली धारा है, _____।

Options:
1) sound energy
ध्वनि ऊर्जा
2) electric energy
विद्युत ऊर्जा
3) radio energy
रेडियो ऊर्जा
4) mechanical energy
यांत्रिक ऊर्जा

Correct Answer: electric energy
विद्युत ऊर्जा

Candidate Answer: radio energy
रेडियो ऊर्जा

QID : 76 - Which type of insulators are used for high voltage application?

उच्च वोल्टेज अनुप्रयोग के लिए किस प्रकार का इन्सुलेटर उपयोग किया जाता है?

Options:
1) Suspension type
निलंबन प्रकार
2) Pin type
पिन प्रकार
3) Strain type
स्ट्रेन प्रकार
4) Post type
पोस्ट प्रकार

Correct Answer: Suspension type
निलंबन प्रकार

Candidate Answer: Suspension type
निलंबन प्रकार

QID : 77 - Rectifiers are used to convert _____.

रेक्टीफायर्स का उपयोग _____ में कनवर्ट करने के लिए किया जाता है।

Options:
1) High voltage to low voltage
कम वोल्टेज के लिए उच्च वोल्टेज
2) Low voltage to high voltage
उच्च वोल्टेज के लिए कम वोल्टेज
3) DC to AC
डीसी से एसी
4) AC to DC
एसी से डीसी

Correct Answer: AC to DC
एसी से डीसी

Candidate Answer: DC to AC
डीसी से एसी

QID : 78 - When an object is transferred from Earth to Moon_____.

जब कोई वस्तु पृथ्वी से चंद्रमा पर स्थानांतरित किया जाता है तो _____|

Options:
1) Its mass increases
इसका द्रव्यमान बढ़ता है
2) Its weight increases
इसका वजन बढ़ता है
3) Its mass decreases
इसका द्रव्यमान घटता है
4) Its mass remains unchanged
इसका द्रव्यमान अपरिवर्तित रहता है

Correct Answer: Its mass remains unchanged
इसका द्रव्यमान अपरिवर्तित रहता है

Candidate Answer: [NOT ANSWERED]

QID : 79 - If a computer has more than one processor then it is known as _____.

यदि एक कंप्यूटर में एक से अधिक प्रोसेसर है तो इसे _____कहते हैं।

Options:
1) Uniprocessor
युनिप्रोसेसर
2) Multiprocessor
मल्टीप्रोसेसर
3) Dual processor
दोहरी प्रोसेसर
4) Quad Core processors
क्वाड कोर प्रोसेसर

Correct Answer: Multiprocessor
मल्टीप्रोसेसर

Candidate Answer: Multiprocessor
मल्टीप्रोसेसर

QID : 80 - What is full form of SMPS ?

एसएमपीएस का पूरा रूप क्या है?

Options:
1) Switch Mode Power Supply
स्विच मोड बिजली की आपूर्ति
2) Simple Mode Power Supply
सिंपल मोड बिजली की आपूर्ति
3) Storage Mode Power Supply
भंडारण मोड बिजली की आपूर्ति
4) Storage Mode Power Shortage
भंडारण मोड बिजली की कमी

Correct Answer: Switch Mode Power Supply
स्विच मोड बिजली की आपूर्ति

Candidate Answer: Switch Mode Power Supply
स्विच मोड बिजली की आपूर्ति

QID : 81 - Which among the following acids is used in Lead storage batteries?

लीड स्टोरेज बैटरी में निम्न में से कौन सा एसिड का उपयोग किया जाता है?

Options:
1) Acetic acid
सिरका अम्ल
2) Hydrochloric acid
हाइड्रोक्लोरिक एसिड
3) Sulphuric acid
सल्फ्यूरिक एसिड
4) Nitric acid
नाइट्रिक एसिड

Correct Answer: Sulphuric acid
सल्फ्यूरिक एसिड

Candidate Answer: Sulphuric acid
सल्फ्यूरिक एसिड

QID : 82 - Which metal remains in liquid form at normal temperature?

कौन सा धातु सामान्य तापमान पर तरल रूप में रहता है?

Options:
1) Bromite
ब्रोमाईट
2) Mercury
पारा
3) Cadmium
कैडमियम
4) Glass
कांच

Correct Answer: Mercury
पारा

Candidate Answer: Mercury
पारा

QID : 83 - Which of the following is not a noble gas?

इनमें से कौन सा एक अक्रिय गैस नहीं है?

Options:
1) Radon
रेडॉन
2) Argon
आर्गन
3) Carbon
कार्बन
4) Neon
नियोन

Correct Answer: Carbon
कार्बन

Candidate Answer: Carbon
कार्बन

QID : 84 - Which element has maximum presence in the Sun?

कौन सा तत्व सूर्य में सर्वाधिक पाया जाता है?

Options:
1) Hydrogen
हाइड्रोजन
2) Oxygen
ऑक्सीजन
3) Argon
आर्गन
4) Krypton
क्रिप्टन

Correct Answer: Hydrogen
हाइड्रोजन

Candidate Answer: [NOT ANSWERED]

QID : 85 - Due to greenhouse effect _____.

ग्रीनहाउस प्रभाव के कारण _____।

Options:
1) temperature of earth is decreasing
पृथ्वी के तापमान में कमी
2) temperature of earth is increasing
पृथ्वी के तापमान में वृद्धि
3) temperature of earth is constant
पृथ्वी का तापमान स्थिर
4) No opiton is correct.
कोई भी विकल्प सही नहीं है।

Correct Answer: temperature of earth is increasing
पृथ्वी के तापमान में वृद्धि

Candidate Answer: [NOT ANSWERED]

QID : 86 - Which of the following is a biodegradable waste?

निम्नलिखित में से कौन सा एक कार्बनिक अवयव है?

Options:
1) Nylon
नायलॉन
2) Plastics
प्लास्टिक
3) Wool
ऊन
4) Polythene bags
पॉलिथीन बैग

Correct Answer: Wool
ऊन

Candidate Answer: Wool
ऊन

QID : 87 - Which of the following programs aims at the promotion of savings among rural women?

निम्न में से किस कार्यक्रम का उद्देश्य ग्रामीण महिलाओं में बचत को बढ़ावा देना है?

Options:
1) Mahila Samriddhi Yojna
महिला समृद्धि योजना
2) Javhar Rozgar Yojna
जवाहर रोज़गार योजना
3) Rashtriya Mahila Kosh
राष्ट्रीय महिला कोष
4) Antyodaya Yojana
अंत्योदय योजना

Correct Answer: Mahila Samriddhi Yojna
महिला समृद्धि योजना

Candidate Answer: Mahila Samriddhi Yojna
महिला समृद्धि योजना

QID : 88 - Bringing Green Revolution to eastern India is a sub scheme of _____.

_____ पूर्वी भारत में हरित क्रांति लाने के लिए एक उप-योजना है।

Options:
1) National Mission on Agriculture Extension and Technology
राष्ट्रीय कृषि विस्तार और प्रौद्योगिकी मिशन
2) National Mission for sustainable agriculture
नेशनल मिशन फॉर सस्टेनेबल एग्रीकल्चर
3) Rashtriya Krishi Vikas Yojana
राष्ट्रीय कृषि विकास योजना
4) No opiton is correct.
कोई भी विकल्प सही नहीं है।

Correct Answer: Rashtriya Krishi Vikas Yojana
राष्ट्रीय कृषि विकास योजना

Candidate Answer: Rashtriya Krishi Vikas Yojana
राष्ट्रीय कृषि विकास योजना

QID : 89 - Who among the following was the inventor of long distance telephone?

निम्नलिखित में से कौन लंबी दूरी की टेलीफोन का आविष्कार थे?

Options:
1) Christopher Dack
क्रिस्टोफर डैक
2) Neils Bohr
नील्स बोर
3) Michael Pupin
माइकल पिपिन
4) Alexander Graham Bell
अलेक्जेंडर ग्राहम बेल

Correct Answer: Alexander Graham Bell
अलेक्जेंडर ग्राहम बेल

Candidate Answer: [NOT ANSWERED]

QID : 90 - Which among the following is given to a player for instant energy?

निम्नलिखित में से कौन सा खिलाड़ी को तत्काल ऊर्जा के लिए दिया जाता है?

Options:
1) Carbohydrates
कार्बोहाइड्रेट
2) Protein
प्रोटीन
3) Vitamin
विटामिन
4) No opiton is correct.
कोई भी विकल्प सही नहीं है।

Correct Answer: Carbohydrates
कार्बोहाइड्रेट

Candidate Answer: Carbohydrates
कार्बोहाइड्रेट

QID : 91 - Who among the following is the first Indian player to win a Grand Slam in Tennis?

टेनिस में ग्रैंड स्लैम जीतने वाले पहले भारतीय खिलाड़ी कौन हैं?

Options:
1) Leander Paes
लियंडर पेस
2) Mahesh Bhupathi
महेश भूपति
3) Ramesh Krishnan
रमेश कृष्णन
4) Anand Amritraj
आनंद अमृतराज

Correct Answer: Mahesh Bhupathi
महेश भूपति

Candidate Answer: Leander Paes
लियंडर पेस

QID : 92 - Apart from India, in which of the following two countries, Tamil is an official language?

भारत के अलावा निम्नलिखित में से किस देश में तमिल एक आधिकारिक भाषा है?

Options:
1) Srilanka
श्री लंका
2) Singapore
सिंगापुर
3) Srilanka and Singapore Both
श्री लंका और सिंगापुर दोनों
4) No opiton is correct.
कोई भी विकल्प सही नहीं है।

Correct Answer: Srilanka and Singapore Both
श्री लंका और सिंगापुर दोनों

Candidate Answer: Srilanka
श्री लंका

QID : 93 - The famous “Ganga Sagar Mela”, an annual fair is held in which state of India?

प्रसिद्ध वार्षिक "गंगा सागर मेला" भारत के किस राज्य में आयोजित किया जाता है?

Options:
1) Bihar
बिहार
2) Jharkhand
झारखंड
3) Uttar Pradesh
उत्तर प्रदेश
4) West Bengal
पश्चिम बंगाल

Correct Answer: West Bengal
पश्चिम बंगाल

Candidate Answer: [NOT ANSWERED]

QID : 94 - Which of the following prizes is given for fiction?

निम्नलिखित में से कौन सा पुरस्कार उपन्यास के लिए दिया जाता है?

Options:
1) Bharat Ratna
भारत रत्न
2) Booker Prize
बुकर पुरस्कार
3) Pulitzer Award
पुलित्जर पुरस्कार
4) No opiton is correct.
कोई भी विकल्प सही नहीं है।

Correct Answer: Booker Prize
बुकर पुरस्कार

Candidate Answer: Booker Prize
बुकर पुरस्कार

QID : 95 - The Nobel Peace Prize 2016 was awarded to Juan Manuel Santos. He is the president of which of the following countries?

जुआन मैनुअल सैंटोस को नोबेल शांति पुरस्कार 2016 से सम्मानित किया गया। वह निम्नलिखित में से किस देश के राष्ट्राध्यक्ष हैं?

Options:
1) Colombia
कोलम्बिया
2) Georgia
जॉर्जिया
3) Canada
कनाडा
4) Brazil
ब्राजील

Correct Answer: Colombia
कोलम्बिया

Candidate Answer: Georgia
जॉर्जिया

QID : 96 - Abhigyanshakuntalam' is a _____.

अभिज्ञानशाकुंतलम एक _____ है।

Options:
1) Play
ड्रामा
2) Novel
उपन्यास
3) Poetry
कविता
4) Story
कहानी

Correct Answer: Play
ड्रामा

Candidate Answer: [NOT ANSWERED]

QID : 97 - Black Sea Economic Cooperation Zone consists of _____ members.

काला सागर आर्थिक सहयोग क्षेत्र में _____ सदस्य होते हैं।

Options:
1) 11
2) 12
3) 13
4) 14

Correct Answer: 12

Candidate Answer: [NOT ANSWERED]

QID : 98 - The ANZUS was signed in 1951 between _____.

1951 में ANZUS पर _____ के बीच हस्ताक्षर किए गए।

Options:
1) Australia & New Zealand
ऑस्ट्रेलिया और न्यूजीलैंड
2) Australia & USA
ऑस्ट्रेलिया और संयुक्त राज्य अमेरिका
3) New Zealand & USA
न्यूजीलैंड और यूएसए
4) Australia, New Zealand & USA
ऑस्ट्रेलिया, न्यूजीलैंड और संयुक्त राज्य अमेरिका

Correct Answer: Australia, New Zealand & USA
ऑस्ट्रेलिया, न्यूजीलैंड और संयुक्त राज्य अमेरिका

Candidate Answer: [NOT ANSWERED]

QID : 99 - Palk Strait is between which of the following countries?

पाक जलसंधि किन दो देशों के बीच है?

Options:
1) India & Pakistan
भारत और पाकिस्तान
2) Pakistan & Srilanka
पाकिस्तान और श्रीलंका
3) India & Srilanka
भारत और श्रीलंका
4) Pakistan & Iran
पाकिस्तान और ईरान

Correct Answer: India & Srilanka
भारत और श्रीलंका

Candidate Answer: India & Srilanka
भारत और श्रीलंका

QID : 100 - Which of the following is not a member of SAARC?

इनमें से कौन सार्क का सदस्य नहीं है?

Options:
1) Afghanistan
अफ़ग़ानिस्तान
2) Bangladesh
बांग्लादेश
3) Bhutan
भूटान
4) Myanmar
म्यांमार

Correct Answer: Myanmar
म्यांमार

Candidate Answer: Afghanistan
अफ़ग़ानिस्तान

QID : 101 - In the following question, some part of the sentence may have errors. Find out which part of the sentence has an error and select the appropriate option. If a sentence is free from error, select 'No Error'.

I have written **(1)/** a letter for the issue **(2)/** of sports equipments. **(3)/** No error **(4)**

Options:
1) 1
2) 2
3) 3
4) 4

Correct Answer: 3

Candidate Answer: [NOT ANSWERED]

QID : 102 - In the following question, some part of the sentence may have errors. Find out which part of the sentence has an error and select the appropriate option. If a sentence is free from error, select 'No Error'.

Many people **(1 /** have lost their lives **(2) /** in sea. **(3) /** No error **(4)**

Options:
1) 1
2) 2
3) 3
4) 4

Correct Answer: 3

Candidate Answer: 2

QID : 103 - In the following question, some part of the sentence may have errors. Find out which part of the sentence has an error and select the appropriate option. If a sentence is free from error, select 'No Error'.

Mr Roy's **(1) /** eyes widened **(2) /** in surprise. **(3) /** no error **(4)**

Options:
1) 1
2) 2
3) 3
4) 4

Correct Answer: 4

Candidate Answer: 2

QID : 104 - In the following question, some part of the sentence may have errors. Find out which part of the sentence has an error and select the appropriate option. If a sentence is free from error, select 'No Error'.

They wondered **(1) /** how many windows **(2) /** were in there room .**(3) /** no error **(4)**

Options:
1) 1
2) 2
3) 3
4) 4

Correct Answer: 3

Candidate Answer: 3

QID : 105 - In the following question, some part of the sentence may have errors. Find out which part of the sentence has an error and select the appropriate option. If a sentence is free from error, select 'No Error'.

There were **(1) /** curtains over **(2) /** the cracked glass. **(3) /** no error **(4)**

Options:
1) 1
2) 2
3) 3
4) 4

Correct Answer: 4

Candidate Answer: 4

QID : 106 - In the following question, some part of the sentence may have errors. Find out which part of the sentence has an error and select the appropriate option. If a sentence is free from error, select 'No Error'.

The decoration **(1) /** on the wall **(2) /** were a horse painting. **(3) /** no error **(4)**

Options:
1) 1
2) 2
3) 3
4) 4

Correct Answer: 3

Candidate Answer: 3

QID : 107 - In the following question, some part of the sentence may have errors. Find out which part of the sentence has an error and select the appropriate option. If a sentence is free from error, select 'No Error'.

I have **(1) /** checked this **(2) /** month calender. **(3) /** no error **(4)**

Options:
1) 1
2) 2
3) 3
4) 4

Correct Answer: 3

Candidate Answer: [NOT ANSWERED]

QID : 108 - In the following question, some part of the sentence may have errors. Find out which part of the sentence has an error and select the appropriate option. If a sentence is free from error, select 'No Error'.

The Roman Church of Catholics **(1)** / is one of the **(2)** / precious institutions. **(3)** / No error **(4)**

Options:
1) 1
2) 2
3) 3
4) 4

Correct Answer: 4

Candidate Answer: 3

QID : 109 - In the following question, some part of the sentence may have errors. Find out which part of the sentence has an error and select the appropriate option. If a sentence is free from error, select 'No Error'.

The plane **(1)/** has **(2)/** sunk the ship **(3)/** No error **(4)/**

Options:
1) 1
2) 2
3) 3
4) 4

Correct Answer: 4

Candidate Answer: [NOT ANSWERED]

QID : 110 - In the following question, some part of the sentence may have errors. Find out which part of the sentence has an error and select the appropriate option. If a sentence is free from error, select 'No Error'.

He leans **(1)/** forward to **(2)/** shut the door **(3) /** no error **(4)/**

Options:
1) 1
2) 2
3) 3
4) 4

Correct Answer: 4

Candidate Answer: 1

QID : 111 - In the following question, out of the given four alternatives, select the one which is opposite in meaning of the given word.

Ancient

Options:
1) former
2) obsolete
3) modern
4) historical

Correct Answer: modern

Candidate Answer: modern

QID : 112 - In the following question, out of the given four alternatives, select the one which is opposite in meaning of the given word.

Ally

Options:
1) friend
2) enemy
3) sibling
4) relative

Correct Answer: enemy

Candidate Answer: enemy

QID : 113 - In the following question, out of the given four alternatives, select the one which is opposite in meaning of the given word.

Intermittent

Options:
1) regular
2) irregular
3) isolated
4) random

Correct Answer: regular
Candidate Answer: regular

QID : 114 - In the following question, out of the given four alternatives, select the one which is opposite in meaning of the given word.

Penalise

Options:
1) Legalise
2) forbid
3) veto
4) outlaw
Correct Answer: Legalise
Candidate Answer: veto

QID : 115 - In the following question, out of the given four alternatives, select the one which is opposite in meaning of the given word.

lethargic

Options:
1) animated
2) dull
3) inert
4) sluggish
Correct Answer: animated
Candidate Answer: [NOT ANSWERED]

QID : 116 - A sentence has been given in Active/Passive Voice. Out of the four given alternatives, select the one which best expresses the same sentence in Passive/Active Voice.

'Sunaina read the novel in four hours.'

Options:
1) The novel had been read by Sunaina in four hours.
2) The novel was read by Sunaina in four hours.
3) The novel has been reading by Sunaina withing four hours.
4) The novel is read by Sunaina in four hours.
Correct Answer: The novel was read by Sunaina in four hours.
Candidate Answer: The novel had been read by Sunaina in four hours.

QID : 117 - A sentence has been given in Active/Passive Voice. Out of the four given alternatives, select the one which best expresses the same sentence in Passive/Active Voice.

'I have made all the reservations.'

Options:
1) All the reservations are made by myself.
2) The reservations are made by myself.
3) All the reservations have been made by me.
4) None of these
Correct Answer: All the reservations have been made by me.
Candidate Answer: All the reservations have been made by me.

QID : 118 - A sentence has been given in Active/Passive Voice. Out of the four given alternatives, select the one which best expresses the same sentence in Passive/Active Voice.

'Sharif's parents took him to the hospital at night.'

Options:
1) Sharif is taken to the hospital by his parents at night.
2) Sharif was taken to the hospital by his parents at night.
3) Sharif was being taken by his parents to the hospital at night.
4) Sharif can be taken to the hospital by his parents at night.
Correct Answer: Sharif was taken to the hospital by his parents at night.
Candidate Answer: Sharif was taken to the hospital by his parents at night.

QID : 119 - A sentence has been given in Active/Passive Voice. Out of the four given alternatives, select the one which best expresses the same sentence in Passive/Active Voice.

Who did this?

Options:
1) This was done by whom?
2) Who has done this?
3) By whom was this done?
4) Who had done this?
Correct Answer: By whom was this done?

Candidate Answer: Who had done this?

QID : 120 - A sentence has been given in Active/Passive Voice. Out of the four given alternatives, select the one which best expresses the same sentence in Passive/Active Voice.

The carpenter is making furniture.

Options:
1) The furniture is being made by the carpenter.
2) The furniture was made by the carpenter.
3) The furniture was being made by the carpenter.
4) The furniture will be be made by the carpenter.

Correct Answer: The furniture is being made by the carpenter.

Candidate Answer: The furniture is being made by the carpenter.

QID : 121 - A sentence has been given in Active/Passive Voice. Out of the four given alternatives, select the one which best expresses the same sentence in Passive/Active Voice.

Prem will teach the child.

Options:
1) The child would be taught by Prem.
2) Prem shall be teaching the child.
3) The child will be taught by Prem
4) The child was taught by Prem

Correct Answer: The child will be taught by Prem

Candidate Answer: The child would be taught by Prem.

QID : 122 - A sentence has been given in Active/Passive Voice. Out of the four given alternatives, select the one which best expresses the same sentence in Passive/Active Voice.

Ramesh buys a book

Options:
1) A book is bought by Ramesh
2) Ramesh shall buy a book
3) A book shall be bought by Ramesh
4) A book was bought by Ramesh

Correct Answer: A book is bought by Ramesh

Candidate Answer: A book was bought by Ramesh

QID : 123 - A sentence has been given in Active/Passive Voice. Out of the four given alternatives, select the one which best expresses the same sentence in Passive/Active Voice.

Somebody had stolen her purse.

Options:
1) The purse that is stolen was hers.
2) Her purse has been stolen by somebody.
3) Her purse had been stolen by somebody.
4) Her purse is being stolen by somebody.

Correct Answer: Her purse had been stolen by somebody.

Candidate Answer: Her purse had been stolen by somebody.

QID : 124 - A sentence has been given in Active/Passive Voice. Out of the four given alternatives, select the one which best expresses the same sentence in Passive/Active Voice.

He wore a blue shirt.

Options:
1) The shirt that he wore was blue.
2) A blue shirt was worn by him.
3) He was wearing a blue shirt
4) The shirt that he was wearing was blue.

Correct Answer: A blue shirt was worn by him.

Candidate Answer: A blue shirt was worn by him.

QID : 125 - A sentence has been given in Active/Passive Voice. Out of the four given alternatives, select the one which best expresses the same sentence in Passive/Active Voice.

The streets were thronged with supporters of the ruling party.

Options:
1) The supporters of the ruling party thronged the streets.
2) The supporters of the ruling party were thronging the streets.
3) The streets had been thronged by the supporters of the ruling party.
4) The supporters of the ruling party thronged to the street.

Correct Answer: The supporters of the ruling party thronged the streets.
Candidate Answer: The supporters of the ruling party thronged the streets.

QID : 126 - In the following question, the sentence given with blank to be filled in with an appropriate word. Select the correct alternative out of the four and indicate it by selecting the appropriate option.

The boats sail _____ the river.

Options:
1) in
2) on
3) above
4) to
Correct Answer: in
Candidate Answer: on

QID : 127 - In the following question, the sentence given with blank to be filled in with an appropriate word. Select the correct alternative out of the four and indicate it by selecting the appropriate option.

Neither Prerna nor Priya _____ working on Independence day.

Options:
1) is
2) are
3) will
4) None of these
Correct Answer: is
Candidate Answer: is

QID : 128 - In the following question, the sentence given with blank to be filled in with an appropriate word. Select the correct alternative out of the four and indicate it by selecting the appropriate option.

I am tired _____ walking.

Options:
1) by
2) of
3) for
4) in
Correct Answer: of
Candidate Answer: of

QID : 129 - In the following question, the sentence given with blank to be filled in with an appropriate word. Select the correct alternative out of the four and indicate it by selecting the appropriate option.

One should not question _____ does not concern him/her.

Options:
1) what
2) that
3) which
4) whatever
Correct Answer: what
Candidate Answer: which

QID : 130 - In the following question, the sentence given with blank to be filled in with an appropriate word. Select the correct alternative out of the four and indicate it by selecting the appropriate option.

Sohail carefully put the painting ____ the wall.

Options:
1) on
2) for
3) above
4) in
Correct Answer: on
Candidate Answer: on

QID : 131 - In the following question, out of the given four alternatives, select the one which best expresses the meaning of the given word.

Palpable

Options:
1) Perceptible
2) Obscure
3) Intangible
4) Clear

Correct Answer: Perceptible
Candidate Answer: [NOT ANSWERED]

QID : 132 - In the following question, out of the given four alternatives, select the one which best expresses the meaning of the given word.

Feeble

Options:
1) strong
2) robust
3) sound
4) weak
Correct Answer: weak
Candidate Answer: weak

QID : 133 - In the following question, out of the given four alternatives, select the one which best expresses the meaning of the given word.

Plausible

Options:
1) Improbable
2) Unlikely
3) Reasonable
4) Preposterous
Correct Answer: Reasonable
Candidate Answer: [NOT ANSWERED]

QID : 134 - In the following question, out of the given four alternatives, select the one which best expresses the meaning of the given word.

Arouse

Options:
1) Disenchant
2) Discourage
3) Cease
4) Incite
Correct Answer: Incite
Candidate Answer: Incite

QID : 135 - In the following question, out of the given four alternatives, select the one which best expresses the meaning of the given word.

Evident

Options:
1) Unclear
2) Dubious
3) Hidden
4) Obvious
Correct Answer: Obvious
Candidate Answer: Obvious

QID : 136 - In the following question, out of the given four alternatives, select the alternative which best expresses the meaning of the Idiom/Phrase.

best thing since sliced bread

Options:
1) happy when someone leaves
2) a good invention
3) a good food
4) none of the above
Correct Answer: a good invention
Candidate Answer: [NOT ANSWERED]

QID : 137 - In the following question, out of the given four alternatives, select the alternative which best expresses the meaning of the Idiom/Phrase.

Hit the nail on the head

Options:
1) Do or say something exactly right
2) attack someone at the right time
3) create problems for others
4) get into conspiracy
Correct Answer: Do or say something exactly right
Candidate Answer: Do or say something exactly right

QID : 138 - In the following question, out of the given four alternatives, select the alternative which best expresses the meaning of the Idiom/Phrase.

When pigs fly

Options:
1) Something that will never happen
2) When miracle happens
3) When there is a sudden change in the weather
4) When something bad is about to happen

Correct Answer: Something that will never happen

Candidate Answer: When miracle happens

QID : 139 - In the following question, out of the given four alternatives, select the alternative which best expresses the meaning of the Idiom/Phrase.

Hear it on the grapevine

Options:
1) to hear screams from somewhere
2) to hear a secret from the third person
3) to hear a some rumours about something
4) to hear the rustling of a tree

Correct Answer: to hear a some rumours about something

Candidate Answer: to hear a some rumours about something

QID : 140 - In the following question, out of the given four alternatives, select the alternative which best expresses the meaning of the Idiom/Phrase.

A chip on your shoulder

Options:
1) your shoulder is injured
2) there is burden on your shoulder
3) you are holding a grudge
4) you are ill

Correct Answer: you are holding a grudge

Candidate Answer: [NOT ANSWERED]

QID : 141 - In the following question, out of the four alternatives, select the alternative which will improve the bracketed part of the sentence. In case no improvement is needed, select "no improvement".

(**Looking my bad mental condition,)** I went forward for help and encouragement.

Options:
1) Watching my bad mental condition
2) Finding myself in bad mental condition
3) Seeing my bad mental condition
4) No improvement

Correct Answer: Finding myself in bad mental condition

Candidate Answer: Seeing my bad mental condition

QID : 142 - In the following question, out of the four alternatives, select the alternative which will improve the bracketed part of the sentence. In case no improvement is needed, select "no improvement".

(Meditation have been) the most effective way of boosting concentration level.

Options:
1) Meditation was
2) Meditation has been
3) Meditation will be
4) No improvement

Correct Answer: Meditation has been

Candidate Answer: No improvement

QID : 143 - In the following question, out of the four alternatives, select the alternative which will improve the bracketed part of the sentence. In case no improvement is needed, select "no improvement".

Balanced diet **(comprises of water),** roughage and other nutritional value.

Options:
1) Comprises water
2) Comprises of the water
3) Comprised of water
4) No improvement

Correct Answer: No improvement

Candidate Answer: [NOT ANSWERED]

QID : 144 - In the following question, out of the four alternatives, select the alternative which will improve the bracketed part of the sentence. In case no improvement is needed, select "no improvement".

(One of the major drawback of cleanliness drives is) less action and more talks.

Options:
1) One of the major drawbacks of cleanliness drives is
2) One of the major drawbacks of cleanliness drives are
3) One of the major weakpoint of cleanliness drives is
4) No improvement

Correct Answer: One of the major drawbacks of cleanliness drives is

Candidate Answer: One of the major drawbacks of cleanliness drives is

QID : 145 - In the following question, out of the four alternatives, select the alternative which will improve the bracketed part of the sentence. In case no improvement is needed, select "no improvement".

He was dressed in **(bright clothes for the funeral).**

Options:
1) plain clothes for the funeral
2) bright cloth for the funeral
3) bright clothes for the funerals
4) No improvement

Correct Answer: plain clothes for the funeral

Candidate Answer: bright cloth for the funeral

QID : 146 - In the following question, out of the four alternatives, select the alternative which will improve the bracketed part of the sentence. In case no improvement is needed, select "no improvement".

He distributed the **(candies between the children).**

Options:
1) candies in the children
2) candies for the children
3) candies among the children
4) No improvement

Correct Answer: candies among the children

Candidate Answer: candies among the children

QID : 147 - In the following question, out of the four alternatives, select the alternative which will improve the bracketed part of the sentence. In case no improvement is needed, select "no improvement".

(Her companion was) her daughter and son-in-law.

Options:
1) Her companions was
2) Her companion is
3) Her companions were
4) No improvement

Correct Answer: Her companions were

Candidate Answer: Her companions were

QID : 148 - In the following question, out of the four alternatives, select the alternative which will improve the bracketed part of the sentence. In case no improvement is needed, select "no improvement".

He respects all religion, **(he is a liberalist).**

Options:
1) he is a teacher
2) he is secular
3) he is a astronomer
4) No improvement

Correct Answer: No improvement

Candidate Answer: he is secular

QID : 149 - In the following question, out of the four alternatives, select the alternative which will improve the bracketed part of the sentence. In case no improvement is needed, select "no improvement".

We have **(buy)** vegetables from the market.

Options:
1) bought
2) buying
3) are buying
4) No improvement

Correct Answer: bought

Candidate Answer: bought

QID : 150 - In the following question, out of the four alternatives, select the alternative which will improve the bracketed part of the sentence. In case no improvement is needed, select "no improvement".

A certain amount of **(mystic)** exudes his own charm.

Options:
1) mysticity
2) mysticism
3) mysticly
4) No improvement

Correct Answer: mysticism

Candidate Answer: mysticism

QID : 151 - A sentence has been given in Direct/Indirect Speech. Out of the four given alternatives, select the one which best expresses the same sentence in Indirect/Direct Speech.

'Where are you going?' said his mother.

Options:
1) Mother said where I was going.
2) Mother told where I was going.
3) Mother enquired where I was going.
4) Mother asked where I am going.

Correct Answer: Mother enquired where I was going.

Candidate Answer: Mother enquired where I was going.

QID : 152 - A sentence has been given in Direct/Indirect Speech. Out of the four given alternatives, select the one which best expresses the same sentence in Indirect/Direct Speech.

'What a sight to behold!' said the painter.

Options:
1) The painter said it is a beauty to behold.
2) The painter exclaimed that it was a sight to behold.
3) The painter said it was a sight to behold.
4) The painter exclaimed that what a sight to behold.

Correct Answer: The painter exclaimed that it was a sight to behold.

Candidate Answer: The painter exclaimed that it was a sight to behold.

QID : 153 - A sentence has been given in Direct/Indirect Speech. Out of the four given alternatives, select the one which best expresses the same sentence in Indirect/Direct Speech.

"What time does the train arrive?" she asked

Options:
1) she enquired at what time the train arrived
2) she asked about the train
3) when will the train arrive she asked
4) she said when does the train arrive

Correct Answer: she enquired at what time the train arrived

Candidate Answer: she enquired at what time the train arrived

QID : 154 - A sentence has been given in Direct/Indirect Speech. Out of the four given alternatives, select the one which best expresses the same sentence in Indirect/Direct Speech.

"Have you got a computer?"

Options:
1) Where is your computer?
2) Do you have a computer?
3) He wanted to know about the computer
4) He wanted to know whether you had a computer.

Correct Answer: He wanted to know whether you had a computer.

Candidate Answer: [NOT ANSWERED]

QID : 155 - A sentence has been given in Direct/Indirect Speech. Out of the four given alternatives, select the one which best expresses the same sentence in Indirect/Direct Speech.

"Did you come by train?"

Options:
1) have you come by train?
2) when did the train come?
3) he enquired whether I had come by train
4) he enquired about my train

Correct Answer: he enquired whether I had come by train

Candidate Answer: he enquired whether I had come by train

QID : 156 - A sentence has been given in Direct/Indirect Speech. Out of the four given alternatives, select the one which best expresses the same sentence in Indirect/Direct Speech.

Tom said"I was playing cricket".

Options:
1) Tom said, who was playing cricket?
2) Tom was playing cricket.
3) Tom said that he had been playing cricket.
4) Tom said he was playing cricket.

Correct Answer: Tom said that he had been playing cricket.

Candidate Answer: [NOT ANSWERED]

QID : 157 - A sentence has been given in Direct/Indirect Speech. Out of the four given alternatives, select the one which best expresses the same sentence in Indirect/Direct Speech.

My mother said"God is everywhere".

Options:
1) my mother said that god is everywhere.
2) my mother has said that God is everywhere.
3) my mother said God is everywhere.
4) my mother said that God was everywhere.

Correct Answer: my mother said that god is everywhere.

Candidate Answer: my mother said that god is everywhere.

QID : 158 - A sentence has been given in Direct/Indirect Speech. Out of the four given alternatives, select the one which best expresses the same sentence in Indirect/Direct Speech.

He said, "Where have you been lately?'

Options:
1) He said where were he lately.
2) He told him where was he lately.
3) He asked him where he was lately.
4) He asked him where he had been lately.

Correct Answer: He asked him where he had been lately.

Candidate Answer: [NOT ANSWERED]

QID : 159 - A sentence has been given in Direct/Indirect Speech. Out of the four given alternatives, select the one which best expresses the same sentence in Indirect/Direct Speech.

"She has a high temperature."Mother said to her brother.

Options:
1) Mother told her brother that she had a high temperature.
2) Mother said to brother she was having a high temperature.
3) Mother said to brother she will have high temperature.
4) Mother said to her brother that she had been having high temperature.

Correct Answer: Mother told her brother that she had a high temperature.

Candidate Answer: Mother told her brother that she had a high temperature.

QID : 160 - A sentence has been given in Direct/Indirect Speech. Out of the four given alternatives, select the one which best expresses the same sentence in Indirect/Direct Speech.

"You should do what your heart wants," she told him.

Options:
1) She told him that he should do what his heart wants.
2) She advised him to do what his heart wanted.
3) She asked him to do what he want.
4) She said that he should do what his heart wants.

Correct Answer: She advised him to do what his heart wanted.

Candidate Answer: She asked him to do what he want.

QID : 161 - The question below consists of a set of labelled sentences. Out of the four options given, select the most logical order of the sentences to form a coherent paragraph.

To be yourself in a world
P- to make you something else
Q-that is constantly trying
R- is the greatest achievement

Options:
1) PQR
2) RQP
3) QPR
4) QRP

Correct Answer: QPR

Candidate Answer: [NOT ANSWERED]

QID : 162 - The question below consists of a set of labelled sentences. Out of the four options given, select the most logical order of the sentences to form a coherent paragraph.

Life appears to me
P- too short to be spent
Q- or registering wrongs
R- in nursing animosity

Options:
1) PQR
2) PRQ
3) RPQ
4) QPR

Correct Answer: PRQ

Candidate Answer: PRQ

QID : 163 - The question below consists of a set of labelled sentences. Out of the four options given, select the most logical order of the sentences to form a coherent paragraph.

No man, for any considerable period,
P- without finally getting bewildered
Q- as to which may be the true
R- can wear one face to himself and another to the multitude

Options:
1) QRP
2) RPQ
3) PQR
4) QPR

Correct Answer: RPQ

Candidate Answer: RPQ

QID : 164 - The question below consists of a set of labelled sentences. Out of the four options given, select the most logical order of the sentences to form a coherent paragraph.

The magnificant horse roamed
P- before stopping
Q- in front of the hut where Dhammasethe resided
R- the length and breadth of the country

Options:
1) PQR
2) RQP
3) RPQ
4) QRP

Correct Answer: RPQ

Candidate Answer: RPQ

QID : 165 - The question below consists of a set of labelled sentences. Out of the four options given, select the most logical order of the sentences to form a coherent paragraph.

Don't leave something good
P-because once you realize
Q-to find better
R-you had the best,the best has found better

Options:
1) RPQ
2) QPR
3) PQR
4) QRP

Correct Answer: QPR

Candidate Answer: QPR

QID : 166 - Read the given passage carefully and select the best answer to each question out of the four given alternatives.

History plays a key role in helping the current generation to know where they came from. It also helps us understand the transformation that the society has gone through. We all know that change is a constant thing that takes place every now and then. History plays a very crucial role when it comes to making comparisons. For example, historians help us understand why small things may lead to big disasters. The best example being the causes of the first and second world wars. The current generation tends to gain more information about their past culture. By knowing your culture, you are placed at a better position to preserving it. History is such an important subject and plays a very vital role when it comes to shaping our society. History is the study of past events. We refer to the past when comparing it with the present times and deduce the changes that have taken place. This is the easiest way to make comparisons on timely basis.

Why is history such an important subject to study?

Options:
1) History plays a crucial role when it comes to making comparisons

2) History helps us preserve humans

3) History helps to understand our current generation

4) History can prevent diseases
Correct Answer: History plays a crucial role when it comes to making comparisons
Candidate Answer: History plays a crucial role when it comes to making comparisons

QID : 167 - Read the given passage carefully and select the best answer to each question out of the four given alternatives.

History plays a key role in helping the current generation to know where they came from. It also helps us understand the transformation that the society has gone through. We all know that change is a constant thing that takes place every now and then. History plays a very crucial role when it comes to making comparisons. For example, historians help us understand why small things may lead to big disasters. The best example being the causes of the first and second world wars. The current generation tends to gain more information about their past culture. By knowing your culture, you are placed at a better position to preserving it. History is such an important subject and plays a very vital role when it comes to shaping our society. History is the study of past events. We refer to the past when comparing it with the present times and deduce the changes that have taken place. This is the easiest way to make comparisons on timely basis.

How is history beneficial to the current generation?

Options:
1) It helps them to know about world wars

2) It helps them to know where they came from

3) It helps them to know the mistakes of their ancestors

4) It helps them to create opportunities
Correct Answer: It helps them to know where they came from
Candidate Answer: It helps them to know where they came from

QID : 168 - Read the given passage carefully and select the best answer to each question out of the four given alternatives.

History plays a key role in helping the current generation to know where they came from. It also helps us understand the transformation that the society has gone through. We all know that change is a constant thing that takes place every now and then. History plays a very crucial role when it comes to making comparisons. For example, historians help us understand why small things may lead to big disasters. The best example being the causes of the first and second world wars. The current generation tends to gain more information about their past culture. By knowing your culture, you are placed at a better position to preserving it. History is such an important subject and plays a very vital role when it comes to shaping our society. History is the study of past events. We refer to the past when comparing it with the present times and deduce the changes that have taken place. This is the easiest way to make comparisons on timely basis.

History is the study of _____events.

Options:
1) future

2) present

3) new

4) past
Correct Answer: past
Candidate Answer: past

QID : 169 - Read the given passage carefully and select the best answer to each question out of the four given alternatives.

History plays a key role in helping the current generation to know where they came from. It also helps us understand the transformation that the society has gone through. We all know that change is a constant thing that takes place every now and then. History plays a very crucial role when it comes to making comparisons. For example, historians help us understand why small things may lead to big disasters. The best example being the causes of the first and second world wars. The current generation tends to gain more information about their past culture. By knowing your culture, you are placed at a better position to preserving it. History is such an important subject and plays a very vital role when it comes to shaping our society. History is the study of past events. We refer to the past when comparing it with the present times and deduce the changes that have taken place. This is the easiest way to make comparisons on timely basis.

What is the role of historians?

Options:
1) to help us understand why small things lead to big disaster

2) to study future disasters

3) to acknowledge the mistakes of the past

4) to study wars of different periods
Correct Answer: to help us understand why small things lead to big disaster
Candidate Answer: to help us understand why small things lead to big disaster

QID : 170 - Read the given passage carefully and select the best answer to each question out of the four given alternatives.

History plays a key role in helping the current generation to know where they came from. It also helps us understand the transformation that the society has gone through. We all know that change is a constant thing that takes place every now and then. History plays a very crucial role when it comes to making comparisons. For example, historians help us understand why small things may lead to big disasters. The best example being the causes of the first and second world wars. The current generation tends to gain more information about their past culture. By knowing your culture, you are placed at a better position to preserving it. History is such an important subject and plays a very vital role when it comes to shaping our society. History is the study of past events. We refer to the past when comparing it with the present times and deduce the changes that have taken place. This is the easiest way to make comparisons on timely basis.

Which of the statement is true?

Options:
1) by knowing our culture, we can understand other cultures also

2) by knowing our culture, we can add more to it

3) by knowing our culture, we can better preserve it

4) by knowing our culture, we can understand our country
Correct Answer: by knowing our culture, we can better preserve it
Candidate Answer: by knowing our culture, we can better preserve it

QID : 171 - Read the given passage carefully and select the best answer to each question out of the four given alternatives.

Is my yellow the same as your yellow? Does your pain feel like my pain? The question of whether the human consciousness is subjective or objective is largely philosophical. But the line between consciousness and unconsciousness is a bit easier to measure. A research suggests that our experience of reality is the product of a delicate balance of connectivity between neurons - too much or too little and the consciousness slips away. "It's a very nice study," says neuroscientist Melanie Boly at the University of Wisconsin, Madison, who was not involved in the work. "The conclusions that they draw are justified." Previous studies of the brain have revealed the importance of "cortical integration" in maintaining consciousness, meaning that the brain must process and combine multiple inputs from different senses at once. Our experience of an orange, for example, is made up of sight, smell, taste, touch, and the recollection of our previous experiences with the fruit. The brain merges all of these inputs - photons, aromatic molecules, etc. - into our subjective experience of the object in that moment.

Our experience of reality is the product of_____.

Options:
1) a delicate balance of connectivity between both hands

2) a delicate balance of connectivity between right hemisphere and left hemisphere

3) a delicate balance of connectivity between neurons

4) a delicate balance of connectivity between consciousness and subconsciousness
Correct Answer: a delicate balance of connectivity between neurons
Candidate Answer: a delicate balance of connectivity between neurons

QID : 172 - Read the given passage carefully and select the best answer to each question out of the four given alternatives.

Is my yellow the same as your yellow? Does your pain feel like my pain? The question of whether the human consciousness is subjective or objective is largely philosophical. But the line between consciousness and unconsciousness is a bit easier to measure. A research suggests that our experience of reality is the product of a delicate balance of connectivity between neurons - too much or too little and the consciousness slips away. "It's a very nice study," says neuroscientist Melanie Boly at the University of Wisconsin, Madison, who was not involved in the work. "The conclusions that they draw are justified." Previous studies of the brain have revealed the importance of "cortical integration" in maintaining consciousness, meaning that the brain must process and combine multiple inputs from different senses at once. Our experience of an orange, for example, is made up of sight, smell, taste, touch, and the recollection of our previous experiences with the fruit. The brain merges all of these inputs - photons, aromatic molecules, etc. - into our subjective experience of the object in that moment.

How our subjective experience of an object forms?

Options:
1) with the help of sensation

2) the recollection of previous experiences with the help of sensory inputs

3) with the help of our eyesight only

4) the recollection of experience as dictated by other person
Correct Answer: the recollection of previous experiences with the help of sensory inputs
Candidate Answer: the recollection of previous experiences with the help of sensory inputs

QID : 173 - Read the given passage carefully and select the best answer to each question out of the four given alternatives.

Is my yellow the same as your yellow? Does your pain feel like my pain? The question of whether the human consciousness is subjective or objective is largely philosophical. But the line between consciousness and unconsciousness is a bit easier to measure. A research suggests that our experience of reality is the product of a delicate balance of connectivity between neurons - too much or too little and the consciousness slips away. "It's a very nice study," says neuroscientist Melanie Boly at the University of Wisconsin, Madison, who was not involved in the work. "The conclusions that they draw are justified." Previous studies of the brain have revealed the importance of "cortical integration" in maintaining consciousness, meaning that the brain must process and combine multiple inputs from different senses at once. Our experience of an orange, for example, is made up of sight, smell, taste, touch, and the recollection of our previous experiences with the fruit. The brain merges all of these inputs - photons, aromatic molecules, etc. - into our subjective experience of the object in that moment.

What is "cortical integration"?

Options:
1) the process of mixing subconscious and conscious

2) the process of combining multiples inputs of senses at different time

3) the process of combining one input from different senses at once

4) the process of combining multiple inputs from different senses at once
Correct Answer: the process of combining multiple inputs from different senses at once
Candidate Answer: the process of combining multiple inputs from different senses at once

QID : 174 - Read the given passage carefully and select the best answer to each question out of the four given alternatives.

Is my yellow the same as your yellow? Does your pain feel like my pain? The question of whether the human consciousness is subjective or objective is largely philosophical. But the line between consciousness and unconsciousness is a bit easier to measure. A research suggests that our experience of reality is the product of a delicate balance of connectivity between neurons - too much or too little and the consciousness slips away. "It's a very nice study," says neuroscientist Melanie Boly at the University of Wisconsin, Madison, who was not involved in the work. "The conclusions that they draw are justified." Previous studies of the brain have revealed the importance of "cortical integration" in maintaining consciousness, meaning that the brain must process and combine multiple inputs from different senses at once. Our experience of an orange, for example, is made up of sight, smell, taste, touch, and the recollection of our previous experiences with the fruit. The brain merges all of these inputs - photons, aromatic molecules, etc. - into our subjective experience of the object in that moment.

Which one is true, according to the passage?

Options:
1) whether the human consciousness is subjective or objective is largely philosophical

2) whether the human consciousness is subjective or objective is largely biological

3) whether the human consciousness is subjective or objective is largely psychological

4) whether the human consciousness is subjective or objective is largely scientific
Correct Answer: whether the human consciousness is subjective or objective is largely philosophical
Candidate Answer: whether the human consciousness is subjective or objective is largely philosophical

QID : 175 - Read the given passage carefully and select the best answer to each question out of the four given alternatives.

Is my yellow the same as your yellow? Does your pain feel like my pain? The question of whether the human consciousness is subjective or objective is largely philosophical. But the line between consciousness and unconsciousness is a bit easier to measure. A research suggests that our experience of reality is the product of a delicate balance of connectivity between neurons - too much or too little and the consciousness slips away. "It's a very nice study," says neuroscientist Melanie Boly at the University of Wisconsin, Madison, who was not involved in the work. "The conclusions that they draw are justified." Previous studies of the brain have revealed the importance of "cortical integration" in maintaining consciousness, meaning that the brain must process and combine multiple inputs from different senses at once. Our experience of an orange, for example, is made up of sight, smell, taste, touch, and the recollection of our previous experiences with the fruit. The brain merges all of these inputs - photons, aromatic molecules, etc. - into our subjective experience of the object in that moment.

How can consciousness be slipped away?

Options:
1) too much or too little connectivity between neurons

2) no connectivity between neurons

3) too much connectivity between neurons

4) too little connectivity between neurons
Correct Answer: too much or too little connectivity between neurons
Candidate Answer: too much or too little connectivity between neurons

QID : 176 - Read the given passage carefully and select the best answer to each question out of the four given alternatives.

During the Victorian period men and women's roles became more sharply defined than at any time in history. In earlier centuries it had been usual for women to work alongside husbands and brothers in the family business. Living 'over the shops' made it easier for women to help out by serving customers or keeping accounts while also attending to their domestic duties. As the 19th century progressed men increasingly commuted to their place of work- the factory, shop or office, wives, daughters and sisters were left at home all day to oversee the domestic duties that were increasingly carried out by servants. From the 1830s, women started to adopt the crinoline, a huge bell-shaped skirt that made it virtually impossible to clean a grate or sweep the stairs without tumbling over.The two sexes now inhabited what Victorians thought of as 'separate spheres', only coming together at breakfast and again at dinner.

During which period men and women's roles became more sharply defined?

Options:
1) Victorean period

2) Elizabethen period

3) Edwardian period

4) Georgean period
Correct Answer: Victorean period
Candidate Answer: Victorean period

QID : 177 - Read the given passage carefully and select the best answer to each question out of the four given alternatives.

During the Victorian period men and women's roles became more sharply defined than at any time in history. In earlier centuries it had been usual for women to work alongside husbands and brothers in the family business. Living 'over the shops' made it easier for women to help out by serving customers or keeping accounts while also attending to their domestic duties. As the 19th century progressed men increasingly commuted to their place of work- the factory, shop or office, wives, daughters and sisters were left at home all day to oversee the domestic duties that were increasingly carried out by servants. From the 1830s, women started to adopt the crinoline, a huge bell-shaped skirt that made it virtually impossible to clean a grate or sweep the stairs without tumbling over.The two sexes now inhabited what Victorians thought of as 'separate spheres', only coming together at breakfast and again at dinner.

In which century men started commuting to their place of work?

Options:
1) 17th century

2) 18th century

3) 19th century

4) 20th century
Correct Answer: 19th century
Candidate Answer: 19th century

QID : 178 - Read the given passage carefully and select the best answer to each question out of the four given alternatives.

During the Victorian period men and women's roles became more sharply defined than at any time in history. In earlier centuries it had been usual for women to work alongside husbands and brothers in the family business. Living 'over the shops' made it easier for women to help out by serving customers or keeping accounts while also attending to their domestic duties. As the 19th century progressed men increasingly commuted to their place of work- the factory, shop or office, wives, daughters and sisters were left at home all day to oversee the domestic duties that were increasingly carried out by servants. From the 1830s, women started to adopt the crinoline, a huge bell-shaped skirt that made it virtually impossible to clean a grate or sweep the stairs without tumbling over.The two sexes now inhabited what Victorians thought of as 'separate spheres', only coming together at breakfast and again at dinner.

What constitutes the "seperate sheres"?

Options:
1) the two periods
2) their workplaces
3) the two centuries
4) the two sexes
Correct Answer: the two sexes
Candidate Answer: the two sexes

QID : 179 - Read the given passage carefully and select the best answer to each question out of the four given alternatives.

During the Victorian period men and women's roles became more sharply defined than at any time in history. In earlier centuries it had been usual for women to work alongside husbands and brothers in the family business. Living 'over the shops' made it easier for women to help out by serving customers or keeping accounts while also attending to their domestic duties. As the 19th century progressed men increasingly commuted to their place of work- the factory, shop or office, wives, daughters and sisters were left at home all day to oversee the domestic duties that were increasingly carried out by servants. From the 1830s, women started to adopt the crinoline, a huge bell-shaped skirt that made it virtually impossible to clean a grate or sweep the stairs without tumbling over.The two sexes now inhabited what Victorians thought of as 'separate spheres', only coming together at breakfast and again at dinner.

Complete the sentence.

Living _____made it easy for women to help out by serving customers or keeping accounts while also attending to their domestic duties.

Options:
1) in the shops
2) over the shops
3) behind the shops
4) ahead the shops
Correct Answer: over the shops
Candidate Answer: over the shops

QID : 180 - Read the given passage carefully and select the best answer to each question out of the four given alternatives.

During the Victorian period men and women's roles became more sharply defined than at any time in history. In earlier centuries it had been usual for women to work alongside husbands and brothers in the family business. Living 'over the shops' made it easier for women to help out by serving customers or keeping accounts while also attending to their domestic duties. As the 19th century progressed men increasingly commuted to their place of work- the factory, shop or office, wives, daughters and sisters were left at home all day to oversee the domestic duties that were increasingly carried out by servants. From the 1830s, women started to adopt the crinoline, a huge bell-shaped skirt that made it virtually impossible to clean a grate or sweep the stairs without tumbling over.The two sexes now inhabited what Victorians thought of as 'separate spheres', only coming together at breakfast and again at dinner.

What is Crinoline?

Options:
1) a huge bell shaped shirt
2) a huge bell shaped skirt
3) a huge bell shaped hat
4) a huge bell shaped earrings

Correct Answer: a huge bell shaped skirt

Candidate Answer: a huge bell shaped skirt

QID : 181 - In the following passage some of the words have been left out. Read the passage carefully and select the correct answer for the given blank out of the four alternatives.

The businessman was _____. The _____of bread he had eaten only served to ____ his _____. He took out a _____ of coins and kept on buying _____of bread. Each time he was hungry, he would _____ into his sack full of _____. He would ____ at the farmer with hungry _____ .

The businessman was _____

Options:
1) hungry
2) angry
3) fool
4) up

Correct Answer: hungry

Candidate Answer: hungry

QID : 182 - In the following passage some of the words have been left out. Read the passage carefully and select the correct answer for the given blank out of the four alternatives.

The businessman was _____. The _____of bread he had eaten only served to ____ his _____. He took out a _____ of coins and kept on buying _____of bread. Each time he was hungry, he would _____ into his sack full of _____. He would ____ at the farmer with hungry _____ .

The _____of bread

Options:
1) `morsel
2) taste
3) savoury
4) sip

Correct Answer: `morsel

Candidate Answer: [NOT ANSWERED]

QID : 183 - In the following passage some of the words have been left out. Read the passage carefully and select the correct answer for the given blank out of the four alternatives.

The businessman was _____. The _____of bread he had eaten only served to ____ his _____. He took out a _____ of coins and kept on buying _____of bread. Each time he was hungry, he would _____ into his sack full of _____. He would ____ at the farmer with hungry _____ .

only served to ___

Options:
1) dampen
2) turn
3) whet
4) polish

Correct Answer: whet

Candidate Answer: [NOT ANSWERED]

QID : 184 - In the following passage some of the words have been left out. Read the passage carefully and select the correct answer for the given blank out of the four alternatives.

The businessman was _____. The _____of bread he had eaten only served to ____ his _____. He took out a _____ of coins and kept on buying _____of bread. Each time he was hungry, he would _____ into his sack full of _____. He would ____ at the farmer with hungry _____ .

his _____.

Options:
1) greed
2) appetite
3) anger
4) disappointment

Correct Answer: appetite

Candidate Answer: appetite

QID : 185 - In the following passage some of the words have been left out. Read the passage carefully and select the correct answer for the given blank out of the four alternatives.

The businessman was _____. The _____of bread he had eaten only served to _____ his _____. He took out a _____ of coins and kept on buying _____of bread. Each time he was hungry, he would _____ into his sack full of _____. He would _____ at the farmer with hungry _____ .

He took out a _____ of coins

Options:
1) pack
2) sack
3) bundle
4) handful

Correct Answer: handful

Candidate Answer: handful

QID : 186 - In the following passage some of the words have been left out. Read the passage carefully and select the correct answer for the given blank out of the four alternatives.

The businessman was _____. The _____of bread he had eaten only served to _____ his _____. He took out a _____ of coins and kept on buying _____of bread. Each time he was hungry, he would _____ into his sack full of _____. He would _____ at the farmer with hungry _____ .

kept on buying _____of bread.

Options:
1) bouqeut
2) sweet
3) piece
4) bite

Correct Answer: piece

Candidate Answer: piece

QID : 187 - In the following passage some of the words have been left out. Read the passage carefully and select the correct answer for the given blank out of the four alternatives.

The businessman was _____. The _____of bread he had eaten only served to _____ his _____. He took out a _____ of coins and kept on buying _____of bread. Each time he was hungry, he would _____ into his sack full of _____. He would _____ at the farmer with hungry _____ .

he would _____ into his sack

Options:
1) dug
2) find
3) go
4) search

Correct Answer: dug

Candidate Answer: [NOT ANSWERED]

QID : 188 - In the following passage some of the words have been left out. Read the passage carefully and select the correct answer for the given blank out of the four alternatives.

The businessman was _____. The _____of bread he had eaten only served to _____ his _____. He took out a _____ of coins and kept on buying _____of bread. Each time he was hungry, he would _____ into his sack full of _____. He would _____ at the farmer with hungry _____ .

full of _____.

Options:
1) monies
2) contacts
3) fruits
4) coins

Correct Answer: coins

Candidate Answer: [NOT ANSWERED]