ITBP Constable Tradesmen

Previous Year Paper
(Re-Exam) 19 Mar 2021

60 Questions

Que. 1 Where is the tomb of Sufi Saint Khwaja Moinuddin Chishti situated?

1. Agra
2. Delhi
3. Ajmer
4. Mumbai

Correct Option **- 3**

Que. 2 The famous 'Bibi Ka Maqbara' located in Aurangabad was built by _____ in the memory of his wife.

1. Aurangzeb
2. Jahangir
3. Akbar
4. shah jahan

Correct Option **- 1**

Que. 3 Kisan Rail, as proposed in the Union Budget 2020- 21, is a scheme to be launched by the Indian Railways to:

1. To help in providing faster transportation facilities to the perishable products of the farmers.
2. Farmers may get an opportunity to go to New Delhi.
3. There should be ease in the unionization of the farmers of India.
4. Farmers can be helped to go on pilgrimage at a subsidized rate.

Correct Option **- 1**

Que. 4 Eight-time Olympic gold medalist 'Usain Bolt' is associated with which of the following sports?

1. Shooting
2. Basketball
3. Track and field
4. Golf

Correct Option **- 3**

Que. 5 What is the tenure of the Vice President of India?

1. three year
2. Five year
3. four year
4. two year

Correct Option **- 2**

Que. 6 'The Race of My Life' is the autobiography of which player?

1. Narayan Karthikeyan

2. P T Usha
3. Milkha Singh
4. Dhyanchand

Correct Option **- 3**

Que. 7 What is the type of Indian political system?

1. monarchy
2. dictatorship
3. communism
4. Democracy

Correct Option **- 4**

Que. 8 On 13 April 1919, people gathered at Jallianwala Bagh to protest against?

1. Rowlatt Act
2. Prohibition of Sati and Female Infanticide Act (Prohibition of Sati and Female Infanticide Act)
3. Regulating Act
4. Communal Award Act (Communal Award Act)

Correct Option **- 1**

Que. 9 Who regulates and controls the securities market in India?

1. Reserve Bank of India
2. world Bank
3. international monetary fund
4. Securities and Exchange Board of India

Correct Option **- 4**

Que. 10 Which of the following national movement is also known as 'August Revolution'?

1. Khilafat movement
2. Swaraj Movement
3. Quit India Movement
4. Civil disobedience movement

Correct Option **- 3**

Que. 11 Aravalli mountain range, also known as 'Aravalli Range', is mainly located in which of the following states?

1. Andra Pradesh
2. Odisha
3. Rajasthan
4. Chhattisgarh

Correct Option **- 3**

What is the normal average temperature of the human body?

Que. 12 39 °C

2. 37 °C
3. 28 °C
4. 33 °C

Correct Option **- 2**

Que. 13 Which of the following is the lightest gas?

1. helium
2. oxygen
3. nitrogen
4. hydrogen

Correct Option **- 4**

Que. 14 When was the National Emblem adopted by the Government of India?

1. August 15, 1950
2. January 26, 1950
3. March 23, 1950
4. October 2, 1950

Correct Option **- 2**

Que. 15 Cholera disease is caused by _____.

1. bacteria
2. fungus
3. protozoa
4. Virus

Correct Option **- 1**

Que. 16 If 200% of 108 = x, then find the value of $\sqrt[3]{x}$.

1. 18
2. 216
3. 16
4. 6

Correct Option **- 4**

Que. 17 Ram and Shyam together can finish a piece of work in 12 days. Ram alone can finish the same work in 18 days. In how many days can Shyam alone finish the same work?

1. 40 days
2. 25 days
3. 30 days
4. 36 days

Correct Option **- 4**

Que. 18 The speed of 180 km/hr is equal to which of the following speeds?

1. 10 m/s
2. 50 m/s
3. 5 m/s
4. 180000 m/s

Correct Option **- 2**

Que. 19 Which is the smallest four digit number which is exactly divisible by 8, 24 and 34?

1. 1026
2. 1224
3. 1148
4. 1382

Correct Option **- 2**

Que. 20 A boy goes to school at a speed of 10 km/hr. He comes back with a speed of 15 km/hr. His average speed for the whole journey is:

1. 12.5 km/hr
2. 14 km/hr
3. 12 km/hr
4. 13 km/hr

Correct Option **- 3**

Que. 21 The ratio of boys to girls among 1080 students of a school is 5 : 4. Ten boys dropped out of school as their families shifted to other states. How many girls should be admitted to the school so that the ratio becomes 1 : 1?

1. 110
2. 10
3. 130
4. 120

Correct Option **- 1**

Que. 22 What is the average of first 5 positive even numbers?

1. 4
2. 3
3. 6
4. 5

Correct Option **- 3**

Que. 23 In a village, the $\frac{2}{9}$ majority of the total population was illiterate. If the number of illiterate persons was 1980, then what was the total population?

1. 8910

2. 6930
3. 9800
4. 4950

Correct Option - **1**

Que. 24 If the selling price of an article exceeds its cost price by Rs. 20, and its cost price is Rs. 250, then what will be the profit percentage?

1. 8%
2. 12.5%
3. 10%
4. 5%

Correct Option - **1**

Que. 25 What is 50% of 50% equal to (in decimal)?

1. 0.025
2. 0.25
3. 1.025
4. 1

Correct Option - **2**

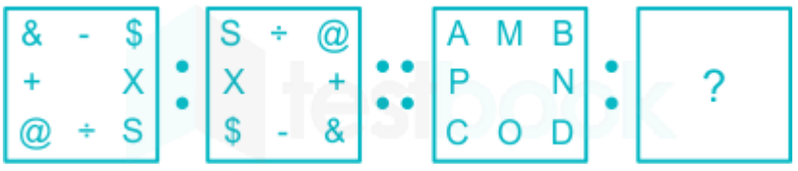

Que. 26 Select the option which is related to the third figure in the same way as the second figure is related to the first figure.

1. 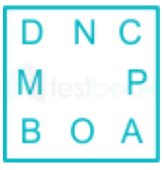

2. 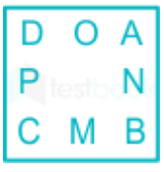

3. 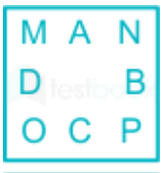

4. 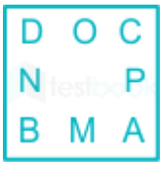

Correct Option - **4**

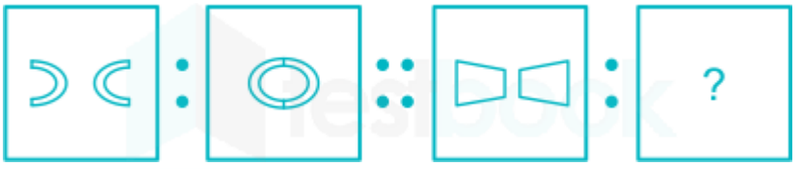

Que. 27 Select the option that is related to the third figure in the same way as the second figure is related to the first figure.

1. 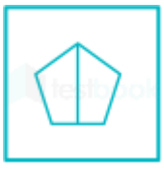
2. 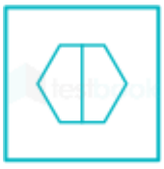
3. 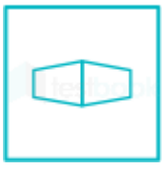
4. 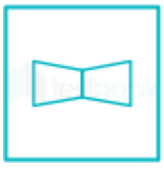

Correct Option **- 3**

Que. 28 In a certain code language, RINA is coded as '19 - 10 - 15 - 2' and JAYA is coded as '11 - 2 - 26 - 2'. How will GITA be coded in that code language?

1. 9 - 11 - 20 - 2
2. 10 - 12 - 22 - 3
3. 7 - 9 - 20 - 1
4. 8 - 10 - 21 - 2

Correct Option **- 4**

Que. 29 Which letter will replace the question mark (?) in the given matrix?

E	I	N
H	M	S
K	Q	?

1. X
2. W
3. Y
4. Z

Correct Option **- 1**

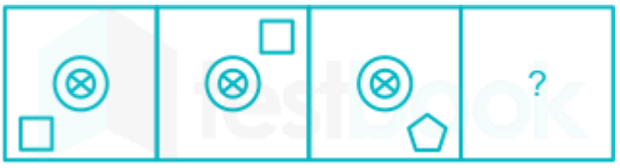

Que. 30 Select the option that should replace the question mark (?) and complete the figure series given below.

1. 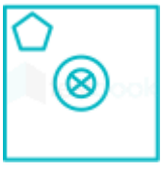
2. 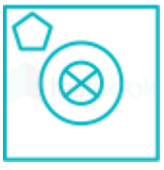
3. 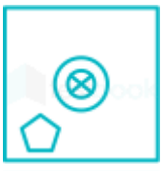
4. 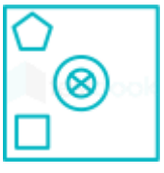

Correct Option - **1**

Que. 31 There are four friends named Shikha, Deepali, Anjali and Sonika. Deepali is neither as tall as Anjali nor as short as Shikha. Sonika is shorter than Deepali but taller than Shikha. Which of these girls is the tallest?

1. Shikha
2. Anjali
3. Deepali
4. Sonika

Correct Option - **2**

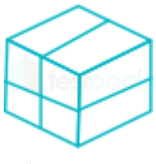

Que. 32 Assuming that the opposite face has the same design, which option figure can be formed by opening the given box?

1. 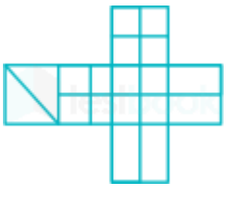

2. 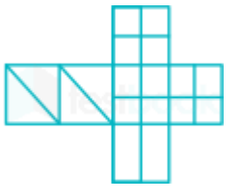

3. 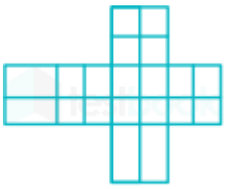

4. 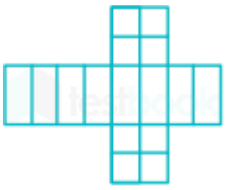

Correct Option **- 4**

Que. 33 Mohit, Ananya, Raju, Priya, Navya and Kapil are six persons in a family. One of them is an Inspector, one is a Clerk and one is a Professor. Ananya and Priya are unmarried and unemployed women. No female is clerk or inspector. In the family, Raju is the only child. Navya is the wife of Mohit and Kapil is the father of Mohit.

Who is the professor in the family?

1. Navya
2. Mohit
3. Kapil
4. Priya

Correct Option **- 1**

Que. 34 Arrange the following words in a meaningful order and choose the most appropriate sequence.

1. World

2. Village

3. State

4. District

5. Continent

6. Country

1. 2, 3, 4, 6, 5, 1
2. 2, 4, 3, 6, 5, 1
3. 2, 4, 3, 5, 6, 1
4. 2, 4, 6, 3, 5, 1

Correct Option **- 2**

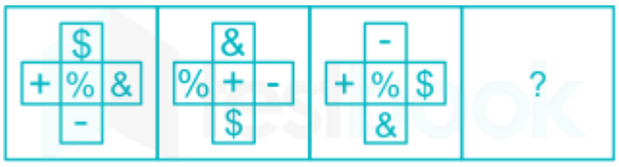

Que. 35 Select the figure which can come in place of the question mark (?) in the given series.

1. 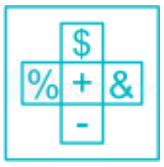

2. 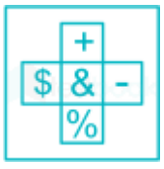

3. 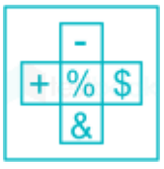

4. 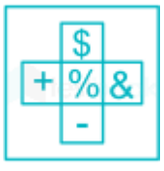

Correct Option **- 1**

Que. 36 A man said, "P is the brother of the son of Q's son". How is P related to Q?

1. Brother
2. Son
3. Grandson
4. Nephew

Correct Option **- 3**

Que. 37 Which letter will come in place of the question mark (?) in the given letter series?

B, E, J, Q, ?

1. T
2. V
3. X
4. Z

Correct Option **- 4**

Que. 38 Seven persons F, P, Q, T, J, S and L are sitting around a circular table facing the centre. T sits second to the right of P, but F does not sit next to P. L sits immediate right of S. Q sits between P and L.

Who sits immediate left of T?

1. L
2. F
3. J

4. S

Correct Option **- 3**

Que. 39 In a certain code language, 'CHAPTER' is written as 'RAHPETC'. How will 'EXPLAIN' be written in that code language?

1. NPLXAIE
2. NPLXIAE
3. NPXILAE
4. NPXLIAE

Correct Option **- 4**

Que. 40 Select the term that will come in place of the question mark (?) in the following series.
ZA, YB, WD, TG, ?

1. PK
2. OL
3. PJ
4. QJ

Correct Option **- 1**

Que. 41 **Choose the INCORRECTLY spelt word from the given options.**

1. Attendance
2. Schedule
3. Transperant
4. Definition

Correct Option **- 3**

Que. 42 **Choose the most appropriate option to fill in the blank.**
My brother was _____ to join the army after seeing a movie on the life of soldiers.

1. improved
2. inspired
3. involved
4. impressed

Correct Option **- 2**

Que. 43 **Identify the segment in the sentence which contains a grammatical error.**
After I had eaten / my lunch, / I listened / to music for while.

1. After I had eaten
2. my lunch,
3. I listened
4. to music for while.

Correct Option **- 4**

Que. 44 **Select the most appropriate SYNONYM of the given word.**
SELFLESS

1. helpful
2. self-centred
3. unkind
4. proud

Correct Option **- 1**

Que. 45 **Select the most appropriate SYNONYM of the given word.**
ROTTEN

1. fresh
2. pure
3. nice
4. stale

Correct Option **- 4**

Que. 46 **The sentences A, B, C, and D are given below when properly sequenced, form a coherent paragraph. Choose the most logical order of sentences from among the given options to construct a coherent paragraph.**

A. Within a few minutes, we had booked a cab and were soon on our way to the zoo.
B. After reaching the place, we bought the tickets and waited for the guard at the gate to let us in.
C. As they wanted to be taken out, we decided to take them to the zoo.
D. It was Saturday and my sister's two young children were at our house.

1. B, A, D, C
2. D, C, A, B
3. A, D, B, C
4. C, D, A, B

Correct Option **- 2**

Que. 47 **Choose the INCORRECTLY spelt word from the given options.**

1. Excel
2. Marvel
3. Parallel
4. Quarell

Correct Option **- 4**

Que. 48 **Identify the segment in the sentence which contains a grammatical error.**
Shreya has been waiting / in the queue / to pay the electricity bill / since two hours.

1. since two hours.
2. to pay the electricity bill
3. in the queue
4. Shreya has been waiting

Correct Option **- 1**

Que. 49 **The sentences A, B, C, and D are given below, when properly sequenced, form a coherent paragraph. Choose the most logical order of sentences from among the given options to construct a coherent paragraph.**

A. One day, a crocodile came out of the river and crawled up to the tree.
B. Once there lived a monkey on a rose apple tree that grew on the banks of a river.
C. The kind monkey offered him some of the delicious rose apples.
D. He told the monkey that he had travelled a long distance in search of food.

1. A, C, B, D
2. B, A, D, C
3. C, D, A, B
4. B, A, C, D

Correct Option **- 2**

Que. 50 **Choose the most appropriate option to fill in the blank.**
We all know that it is _____ to live without air and water.

1. immature
2. indifferent
3. inadequate
4. impossible

Correct Option **- 4**

Que. 51 'जो मोह नहीं करता है वाक्यांश के लिए एक शब्द बताइए।

1. निर्मम
2. निर्मोही
3. निर्दय
4. निर्मोल

Correct Option **- 2**

Que. 52 'आंख' से संबंधित कौन-सा मुहावरा सही नहीं है?

1. आंखों में खटकना
2. आंखों में पड़ना
3. आंखों का पानी ढल जाना
4. आंखें लड़ना

Correct Option **- 2**

Que. 53 "छोटे बच्चे की मुस्कराहट अत्यन्त प्यारी है।" वाक्य में भाववाचक संज्ञा है:

1. अत्यन्त
2. प्यारी
3. मुस्कराहट
4. बच्चे

Correct Option - **3**

Que. 54 पंक्तियाँ का एकवचन रूप लिखिए।

1. पंक्ति
2. पंक्तियाओं
3. पंक्तियों
4. पंक्त

Correct Option - **1**

Que. 55 'रीझना' शब्द के विलोम की सही पहचान कीजिए।

1. खीझना
2. रिझवार
3. बूझना
4. लुभना

Correct Option - **1**

Que. 56 कौन सा शब्द पुल्लिंग है?

1. सभा
2. मंडल
3. संसद
4. मंडली

Correct Option - **2**

Que. 57 'एक + एक' की सन्धि क्या होगी?

1. एकेक
2. एकैक
3. ऐकक
4. अनेक

Correct Option - **2**

Que. 58 प्रश्न चिह्न का उचित प्रयोग किस वाक्य में नहीं हुआ है?

1. क्या वह बैल तुम्हारा ही है?
2. यह किताब किस की है?
3. कलकत्ते की राजधानी बताओ?
4. वह कहाँ गया है?

Correct Option - **3**

Que. 59 "मालिक नौकर से काम करवाता है।" वाक्य से क्रिया के किस भेद का पता चलता है?

1. नामधातु क्रिया
2. प्रेरणार्थक क्रिया
3. संयुक्त क्रिया
4. पूर्वकालिक क्रिया

Correct Option **- 2**

Que. 60 "वह एक अच्छा छात्र है।" वाक्य में पुरुष का भेद बताइए।

1. अन्य पुरुष
2. द्वितीय पुरुष
3. मध्यम पुरुष
4. उत्तम पुरुष

Correct Option **- 1**