Exam Date	12/10/2023
Exam Time	4:30 PM - 6:30 PM
Subject	Stenographer Grade C and D Examination 2023

Section : **General Intelligence and Reasoning**

Q.1 Select the correct combination of mathematical signs that can sequentially replace '%' and balance the following equation.
35 % 4 % 12 % 3 % 6 % 5 % 5

Ans
✗ 1. +,–, ÷, ×, =, +
✗ 2.–, +, ×, =, ÷, +
✗ 3.–, +, ÷, ×, =, +
✓ 4.–, +, ÷, =, ×, +

Question ID : **264330129587**
Option 1 ID : **264330507716**
Option 2 ID : **264330507714**
Option 3 ID : **264330507717**
Option 4 ID : **264330507715**
Status : **Answered**
Chosen Option : **4**

Q.2 Seven people, A, B, C, D, E, F and G, are sitting in a straight row, facing north. Only 2 people sit to the left of E. G is an immediate neighbour of E. B sits to the immediate right of F. Only 3 people sit between G and F. A sits to the immediate left of D.

Who sits to the immediate right of E?

Ans
✗ 1. G
✗ 2. D
✗ 3. F
✓ 4. A

Question ID : **264330144960**
Option 1 ID : **264330568095**
Option 2 ID : **264330568097**
Option 3 ID : **264330568098**
Option 4 ID : **264330568096**
Status : **Answered**
Chosen Option : **4**

Q.3 **Select the option that is related to the third word in the same way as the second word is related to the first word.**
(The words must be considered as meaningful English words and must not be related to each other based on the number of letters/number of consonants/vowels in the word.)
Cricket : Bat :: Tennis : ?

Ans

✗ 1. Javelin

✗ 2. Pole

✓ 3. Racquet

✗ 4. Net

Question ID : **26433087286**
Option 1 ID : **264330342783**
Option 2 ID : **264330342784**
Option 3 ID : **264330342782**
Option 4 ID : **264330342781**
Status : **Answered**
Chosen Option : **3**

Q.4

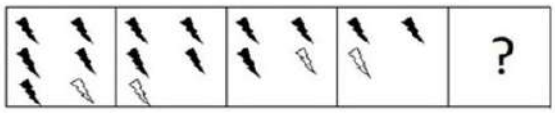

Select the figure from among the given options that can replace the question mark (?) in the following series.

Ans

✗ 1. 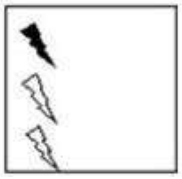

✓ 2. 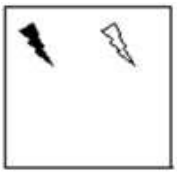

✗ 3. 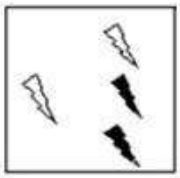

✗ 4. 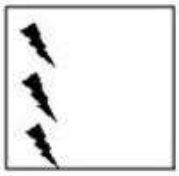

Question ID : **26433087164**
Option 1 ID : **264330342293**
Option 2 ID : **264330342295**
Option 3 ID : **264330342294**
Option 4 ID : **264330342296**
Status : **Answered**
Chosen Option : **2**

Q.5 **Select the option that is related to the sixth number in the same way as the first number is related to the second number and the third number is related to the fourth number.**
1444 : 38 :: 1225 : 35 :: ? : 47

Ans
✗ 1. 2162
✗ 2. 1369
✗ 3. 1024
✓ 4. 2209

Question ID : **26433087210**
Option 1 ID : **264330342480**
Option 2 ID : **264330342477**
Option 3 ID : **264330342478**
Option 4 ID : **264330342479**
Status : **Answered**
Chosen Option : **4**

Q.6 **Select the number from among the given options that can replace the question mark (?) in the following series.**
23, 34, 45, 56, 67, ?

Ans
✗ 1. 79
✗ 2. 76
✗ 3. 77
✓ 4. 78

Question ID : **264330112657**
Option 1 ID : **264330442716**
Option 2 ID : **264330442713**
Option 3 ID : **264330442714**
Option 4 ID : **264330442715**
Status : **Answered**
Chosen Option : **4**

Q.7 **Select the option that is related to the sixth number in the same way as the first number is related to the second number and the third number is related to the fourth number.**
133 : 7 :: 247 : 13 :: ? : 19

Ans
✗ 1. 242
✗ 2. 399
✗ 3. 266
✓ 4. 361

Question ID : **26433087209**
Option 1 ID : **264330342474**
Option 2 ID : **264330342476**
Option 3 ID : **264330342473**
Option 4 ID : **264330342475**
Status : **Answered**
Chosen Option : **4**

Q.8

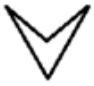

Select the option figure in which the given figure is embedded (rotation is NOT allowed).

Ans

✗ 1.

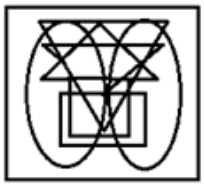

✓ 2.

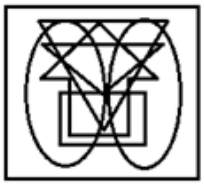

✗ 3.

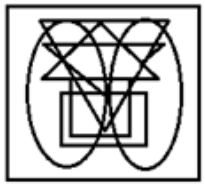

✗ 4.

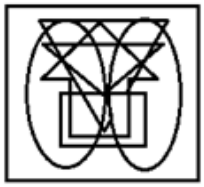

Question ID : **264330129590**
Option 1 ID : **264330507727**
Option 2 ID : **264330507726**
Option 3 ID : **264330507728**
Option 4 ID : **264330507729**
Status : **Answered**
Chosen Option : **2**

Q.9 **Which letter-cluster will replace the question mark (?) to complete the given series?**
TWGC, PUFZ, ?, HQDT, DOCQ

Ans

✓ 1. LSEW

✗ 2. LSEV

✗ 3. LSDW

✗ 4. LSDV

Question ID : **26433067961**
Option 1 ID : **264330266356**
Option 2 ID : **264330266358**
Option 3 ID : **264330266357**
Option 4 ID : **264330266359**
Status : **Answered**
Chosen Option : **1**

Q.10 **If 'A' stands for '÷', 'B' stands for '×', 'C' stands for '+' and 'D' stands for '−', what will come in place of the question mark (?) in the following equation?**
62 B 2 D 45 A 5 C 7 = ?

Ans
✗ 1. 123
✗ 2. 121
✗ 3. 120
✓ 4. 122

Question ID : **264330141903**
Option 1 ID : **264330555934**
Option 2 ID : **264330555932**
Option 3 ID : **264330555931**
Option 4 ID : **264330555933**
Status : **Answered**
Chosen Option : **4**

Q.11 **If 'A' stands for '÷', 'B' stands for '×', 'C' stands for '+' and 'D' stands for '−', what will come in place of the question mark (?) in the following equation?**
16 B 5 D 16 A 8 C 10 = ?

Ans
✗ 1. 78
✓ 2. 88
✗ 3. 68
✗ 4. 58

Question ID : **264330141902**
Option 1 ID : **264330555929**
Option 2 ID : **264330555930**
Option 3 ID : **264330555928**
Option 4 ID : **264330555927**
Status : **Answered**
Chosen Option : **2**

Q.12 **Which of the following numbers will replace the question mark (?) in the given series?**
48, 200, 540, ?, 2240

Ans
✗ 1. 1348
✗ 2. 1248
✗ 3. 1156
✓ 4. 1176

Question ID : **26433082430**
Option 1 ID : **264330323554**
Option 2 ID : **264330323556**
Option 3 ID : **264330323555**
Option 4 ID : **264330323553**
Status : **Not Attempted and Marked For Review**
Chosen Option : **--**

Q.13 **Two statements are given, followed by two conclusions numbered I and II. Assuming the statements to be true, even if they seem to be at variance with commonly known facts, decide which of the conclusions logically follow(s) from the statements.**
Statements:
Some pianos are guitars.
All guitars are flutes.
Conclusion:
I)Some pianos are flute.
II)No guitar is a piano.

Ans
✗ 1. Both Conclusions I and II follow.
✓ 2. Only Conclusion I follows
✗ 3. Neither Conclusion I nor II follows.
✗ 4. Only Conclusion II follows.

Question ID : **26433067709**
Option 1 ID : **264330265350**
Option 2 ID : **264330265348**
Option 3 ID : **264330265351**
Option 4 ID : **264330265349**
Status : **Answered**
Chosen Option : **2**

Q.14 **Which of the following interchange of numbers (not digits) would make the given equation correct?**

30 × 6 ÷ 15 + 7 + 40 = 50

Ans
✗ 1. 15, 40
✓ 2. 15, 30
✗ 3. 6, 30
✗ 4. 40, 50

Question ID : **264330144864**
Option 1 ID : **264330567713**
Option 2 ID : **264330567712**
Option 3 ID : **264330567711**
Option 4 ID : **264330567714**
Status : **Answered**
Chosen Option : **2**

Q.15 **Three statements are given followed by three conclusions numbered I, II and III. Assuming the statements to be true, even if they seem to be at variance with commonly known facts, decide which of the conclusions logically follow(s) from the statements.**
Statements:
All Barbies are Snow-whites.
Some Barbies are Ariels.
Some Ariels are Doraemons.
Conclusions:
I. Some Doraemons are Snow-whites.
II. Some Barbies are Doraemons.
III. Some Ariels are Snow-whites.

Ans
✗ 1. Only conclusions II and III follow
✓ 2. Only conclusion III follows
✗ 3. Only conclusions I and III follow
✗ 4. All the conclusions follow

Question ID : **26433085341**
Option 1 ID : **264330335067**
Option 2 ID : **264330335065**
Option 3 ID : **264330335066**
Option 4 ID : **264330335068**
Status : **Answered**
Chosen Option : **2**

Q.16 **M is the daughter of R. Z is the husband of M. X is the son of R. Z is the son-in-law of Y. How is X related to Y?**

Ans

✗ 1. Daughter's husband

✗ 2. Father's Brother

✓ 3. Son

✗ 4. Brother

Question ID : **26433099144**
Option 1 ID : **264330389189**
Option 2 ID : **264330389192**
Option 3 ID : **264330389191**
Option 4 ID : **264330389190**
Status : **Answered**
Chosen Option : **3**

Q.17 **Mehar drives 19 km East from his home. He then takes a left turn and drives 11 km. He again takes a left turn and drives 19 km. How far is he from starting point in a straight line?**

Ans

✗ 1. 21 km

✗ 2. 30 km

✗ 3. 19 km

✓ 4. 11 km

Question ID : **264330132110**
Option 1 ID : **264330517535**
Option 2 ID : **264330517536**
Option 3 ID : **264330517537**
Option 4 ID : **264330517538**
Status : **Answered**
Chosen Option : **4**

Q.18

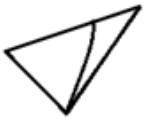

Select the option figure in which the given figure is embedded (rotation is NOT allowed).

Ans

✗ 1.

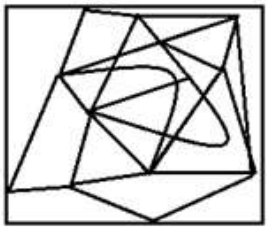

✓ 2.

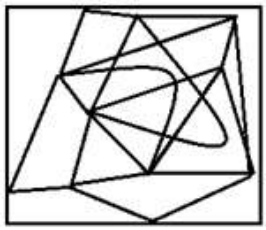

✗ 3.

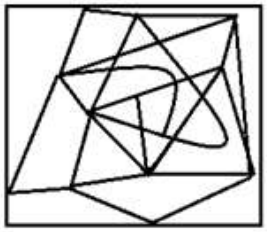

✗ 4.

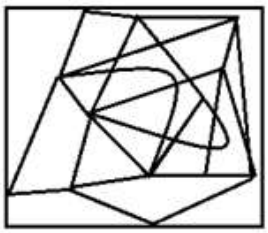

Question ID : **264330129591**
Option 1 ID : **264330507730**
Option 2 ID : **264330507732**
Option 3 ID : **264330507733**
Option 4 ID : **264330507731**
Status : **Answered**
Chosen Option : **2**

Q.19

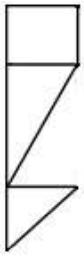

Select the option in which the given figure is embedded (rotation is NOT allowed).

Ans

✗ 1.

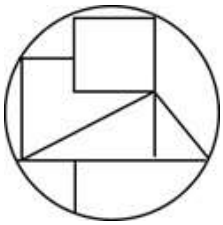

✗ 2.

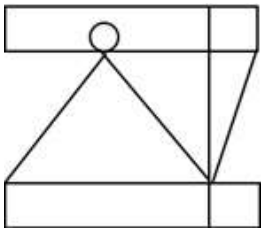

✓ 3.

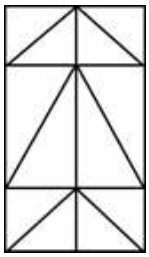

✗ 4.

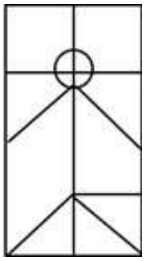

Question ID : **264330111654**
Option 1 ID : **264330438703**
Option 2 ID : **264330438704**
Option 3 ID : **264330438701**
Option 4 ID : **264330438702**
Status : **Answered**
Chosen Option : **3**

Q.20

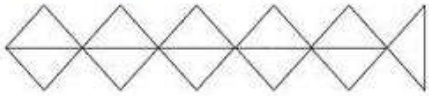

How many triangles are there in the given figure?

Ans
✗ 1. 12
✗ 2. 10
✗ 3. 9
✓ 4. 11

Question ID : **26433068629**
Option 1 ID : **264330269029**
Option 2 ID : **264330269031**
Option 3 ID : **264330269030**
Option 4 ID : **264330269028**
Status : **Answered**
Chosen Option : **4**

Q.21 If '+' means '÷', '–' means '+', '×' means '–', '÷' means '×', then what will come in place of the question mark (?) in the following equation?

$320 + 64 - 18 \div 2 \times 28 = ?$

Ans
✗ 1. 29
✓ 2. 13
✗ 3. 18
✗ 4. 22

Question ID : **264330101103**
Option 1 ID : **264330396960**
Option 2 ID : **264330396957**
Option 3 ID : **264330396958**
Option 4 ID : **264330396959**
Status : **Answered**
Chosen Option : **2**

Q.22 A, B, C, D, E, F and G are of different heights. A is shorter than only three people. D is taller than only F. B is taller than A but shorter than both C and E. E is not the tallest person. How many people are shorter than G?

Ans
✗ 1. Three
✓ 2. Two
✗ 3. Four
✗ 4. Five

Question ID : **264330131657**
Option 1 ID : **264330515728**
Option 2 ID : **264330515730**
Option 3 ID : **264330515727**
Option 4 ID : **264330515729**
Status : **Answered**
Chosen Option : **2**

Q.23 **Two statements are given followed by two conclusions numbered I and II. Assuming the statements to be true, even if they seem to be at variance with commonly known facts, decide which of the conclusions logically follow(s) from the statements.**

Statements:

Some curtains are fans.

Some fans are bulbs.

Conclusions:

I. Some curtains are bulbs.

II. All bulbs are fans.

Ans

✗ 1. Only conclusion II follows

✓ 2. Neither conclusion I nor II follows

✗ 3. Both conclusions I and II follow

✗ 4. Only conclusion I follows

Question ID : **264330144959**
Option 1 ID : **264330568092**
Option 2 ID : **264330568094**
Option 3 ID : **264330568093**
Option 4 ID : **264330568091**
Status : **Answered**
Chosen Option : **2**

Q.24 **Which of the following numbers will replace the question mark (?) in the given series?**
414, 410, 402, 390, 374, ?

Ans

✗ 1. 367

✗ 2. 366

✓ 3. 354

✗ 4. 309

Question ID : **264330102158**
Option 1 ID : **264330401097**
Option 2 ID : **264330401100**
Option 3 ID : **264330401099**
Option 4 ID : **264330401098**
Status : **Answered**
Chosen Option : **3**

Q.25 **If 12th January 2015 was Monday, then what day of the week was it on 26th January 2016?**

Ans

✗ 1. Thursday

✗ 2. Friday

✓ 3. Tuesday

✗ 4. Wednesday

Question ID : **264330144943**
Option 1 ID : **264330568029**
Option 2 ID : **264330568030**
Option 3 ID : **264330568027**
Option 4 ID : **264330568028**
Status : **Not Answered**
Chosen Option : **--**

Q.26 **Select the set in which the numbers are related in the same way as are the numbers of the given sets.**
(NOTE : Operations should be performed on the whole numbers, without breaking down the numbers into its constituent digits. E.g. 13 – Operations on 13 such as adding /deleting /multiplying etc. to 13 can be performed. Breaking down 13 into 1 and 3 and then performing mathematical operations on 1 and 3 is NOT allowed)
(100, 30, 10)
(250, 60, 70)

Ans
✔ 1. (700, 220, 40)
✘ 2. (240, 187, 104)
✘ 3. (209, 122, 109)
✘ 4. (310, 198, 30)

Question ID : **26433083126**
Option 1 ID : **264330326339**
Option 2 ID : **264330326338**
Option 3 ID : **264330326337**
Option 4 ID : **264330326340**
Status : **Answered**
Chosen Option : **1**

Q.27 **Which of the following terms will replace the question mark (?) in the given series?**
BDH, CEI, DFJ, EGK, FHL,?

Ans
✘ 1. GHJ
✘ 2. GKM
✘ 3. GHM
✔ 4. GIM

Question ID : **26433090155**
Option 1 ID : **264330354097**
Option 2 ID : **264330354100**
Option 3 ID : **264330354098**
Option 4 ID : **264330354099**
Status : **Answered**
Chosen Option : **4**

Q.28 **Six students are sitting around a circular table facing the centre. Amit is sitting second to the left of Jia. Jia is an immediate neighbour of both Varun and Pramod. Sia is sitting second to the left of Amit. Amit is an immediate neighbour of both Mahesh and Varun. Who is the immediate neighbour of Sia and Jia?**

Ans
✘ 1. Amit
✘ 2. Varun
✔ 3. Pramod
✘ 4. Mahesh

Question ID : **26433055680**
Option 1 ID : **264330217706**
Option 2 ID : **264330217705**
Option 3 ID : **264330217704**
Option 4 ID : **264330217707**
Status : **Answered**
Chosen Option : **3**

Q.29 **Select the number from among the given options that can replace the question mark (?) in the following series.**
11, 12, 14, 17, ?

Ans
✗ 1. 23
✗ 2. 22
✗ 3. 20
✓ 4. 21

Question ID : **264330112661**
Option 1 ID : **264330442732**
Option 2 ID : **264330442731**
Option 3 ID : **264330442729**
Option 4 ID : **264330442730**
Status : **Answered**
Chosen Option : **4**

Q.30 **Given below is a statement followed by two conclusions I and II. Study the statement carefully and decide which Conclusion/s is/are definitely true.**
Statement: M ≥ N = O ≥ P ≤ W; X ≤ O > Y
Conclusion I: M > Y
Conclusion II: X ≤ W

Ans
✓ 1. Only Conclusion I is true.
✗ 2. Both Conclusions I and II are true.
✗ 3. Neither Conclusion I nor II is true.
✗ 4. Only Conclusion II is true.

Question ID : **264330131076**
Option 1 ID : **264330513415**
Option 2 ID : **264330513417**
Option 3 ID : **264330513418**
Option 4 ID : **264330513416**
Status : **Answered**
Chosen Option : **1**

Q.31 **Select the option that represents the correct order of the given words as they would appear in an English dictionary.**

1. Melodrama
2. Melodious
3. Melancholy
4. Melting
5. Melanin
6. Mellowed

Ans
✗ 1. 3, 5, 1, 2, 6, 4
✓ 2. 3, 5, 6, 2, 1, 4
✗ 3. 3, 5, 6, 1, 2, 4
✗ 4. 4, 3, 5, 6, 2, 1

Question ID : **264330144928**
Option 1 ID : **264330567967**
Option 2 ID : **264330567970**
Option 3 ID : **264330567969**
Option 4 ID : **264330567968**
Status : **Answered**
Chosen Option : **2**

Q.32 Select the correct option that indicates the arrangement of the following words in a logical and meaningful order.

1. Furniture
2. Cupboard
3. Handle
4. Drawer
5. Wood

Ans

✗ 1. 4, 3, 1, 2, 5

✗ 2. 3, 4, 2, 5, 1

✓ 3. 3, 4, 2, 1, 5

✗ 4. 1, 3, 4, 2, 5

Question ID : **264330132912**
Option 1 ID : **264330520707**
Option 2 ID : **264330520708**
Option 3 ID : **264330520709**
Option 4 ID : **264330520710**
Status : **Answered**
Chosen Option : **3**

Q.33

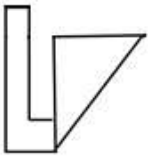

Select the option in which the given figure is embedded (rotation is NOT allowed).

Ans

✓ 1.

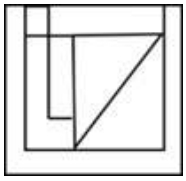

✗ 2.

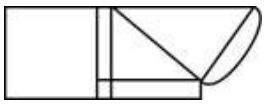

✗ 3.

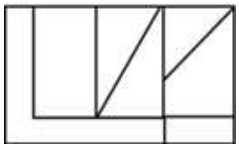

✗ 4.

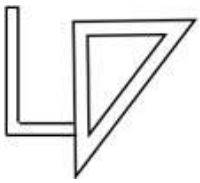

Question ID : **264330111659**
Option 1 ID : **264330438722**
Option 2 ID : **264330438721**
Option 3 ID : **264330438724**
Option 4 ID : **264330438723**
Status : **Answered**
Chosen Option : **1**

Q.34 Which two numbers (not digits) should be interchanged to make the given equation correct?

$$(\sqrt{144} \div 4)^3 + (6)^2 - (28 \times 2) + 72 + (32 \div 8) \times 3 = 52$$

Ans

✗ 1. 2 and 8

✗ 2. 3 and 6

✓ 3. 4 and 6

✗ 4. 2 and 4

Question ID : **264330144856**
Option 1 ID : **264330567679**
Option 2 ID : **264330567680**
Option 3 ID : **264330567681**
Option 4 ID : **264330567682**
Status : **Answered**
Chosen Option : **3**

Q.35 Three of the following four letter-clusters are alike in a certain way and one is different. Pick the odd one out.

Ans

✗ 1. ADW

✓ 2. GTQ

✗ 3. KNM

✗ 4. RUF

Question ID : **26433058004**
Option 1 ID : **264330227001**
Option 2 ID : **264330227000**
Option 3 ID : **264330227002**
Option 4 ID : **264330227003**
Status : **Answered**
Chosen Option : **2**

Q.36 Select the set in which the numbers are related in the same way as are the numbers of the given set. (NOTE: Operations should be performed on the whole numbers, without breaking down the numbers into its constituent digits. E.g. 13 – Operations on 13 such as adding /deleting /multiplying etc. to 13 can be performed. Breaking down 13 into 1 and 3 and then performing mathematical operations on 1 and 3 is not allowed.)
(7, 17, 35)
(5, 11, 23)

Ans

✗ 1. (11, 29, 58)

✓ 2. (9, 23, 47)

✗ 3. (8, 20, 39)

✗ 4. (10, 26, 54)

Question ID : **26433078962**
Option 1 ID : **264330309860**
Option 2 ID : **264330309861**
Option 3 ID : **264330309863**
Option 4 ID : **264330309862**
Status : **Answered**
Chosen Option : **2**

Q.37 उस विकल्प का चयन करें जो तीसरे शब्द से उसी प्रकार संबंधित है जिस प्रकार दूसरा शब्द पहले शब्द से संबंधित है। (शब्दों को हिंदी के अर्थपूर्ण शब्दों के रूप में माना जाना चाहिए और उन्हें अक्षरों की संख्या/व्यंजनों/स्वरों की संख्या के आधार पर एक-दूसरे से संबंधित नहीं किया जाना चाहिए।)
साँप : फुफकार ::पत्ते :?

Ans
1. कुड़कुड़ाना
2. सरसराहट
3. कलरव
4. गुंजन

Question ID : **26433069173**
Option 1 ID : **264330271205**
Option 2 ID : **264330271206**
Option 3 ID : **264330271204**
Option 4 ID : **264330271207**
Status : **Answered**
Chosen Option : **2**

Q.38 In a code language, 'CREATE' is written as 'DTHEYK', 'CRITICAL' is written as 'DTLXNIHT', how will 'SKILL' be written in that language?

Ans
1. TNOPQ
2. TMLPQ
3. SMLQQ
4. RMLPR

Question ID : **26433079394**
Option 1 ID : **264330311566**
Option 2 ID : **264330311564**
Option 3 ID : **264330311567**
Option 4 ID : **264330311565**
Status : **Answered**
Chosen Option : **2**

Q.39 In a certain code language, 'COFFEE' is written as 'FTKKJH' and 'EXPERT' is written as 'HCUJWW'. How will 'FRENCH' be written in that language?

Ans
1. TWWSHK
2. JXWTHL
3. TWJMGL
4. IWJSHK

Question ID : **26433082560**
Option 1 ID : **264330324073**
Option 2 ID : **264330324076**
Option 3 ID : **264330324074**
Option 4 ID : **264330324075**
Status : **Answered**
Chosen Option : **4**

Q.40 Which figure should replace the question mark (?) in the following series to continue the pattern?

L	T	U	3	6	L	6	L	T	=	U	6	?
	=			T			□			L		
3	6	□	□	=	U	=	U	4	4	□	T	

Ans

✔ 1.

U	6	L
	4	
□	T	F

✘ 2.

T	□	4
	=	
L	U	=

✘ 3.

F	=	U
	6	
L	4	□

✘ 4.

T	6	U
	=	
□	4	L

Question ID : **264330129606**
Option 1 ID : **264330507790**
Option 2 ID : **264330507793**
Option 3 ID : **264330507791**
Option 4 ID : **264330507792**
Status : **Answered**
Chosen Option : **1**

Q.41

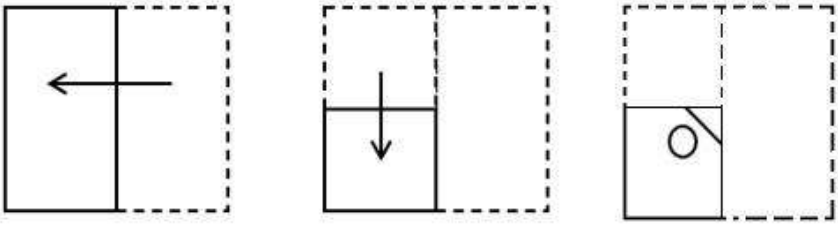

A paper is folded and cut as shown below. How will it appear when unfolded?

Ans

✔ 1. 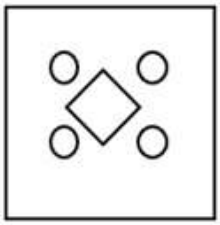

✘ 2. 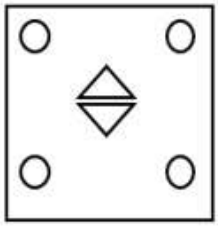

✘ 3. 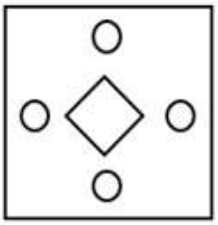

✘ 4. 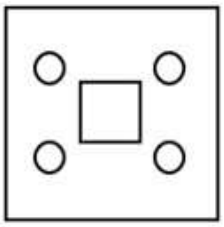

Question ID : **264330106342**
Option 1 ID : **264330417671**
Option 2 ID : **264330417669**
Option 3 ID : **264330417672**
Option 4 ID : **264330417670**
Status : **Answered**
Chosen Option : **1**

Q.42 Which letter-cluster will replace the question mark (?) to complete the given series?

DTXO, FSVN, JRRM, ?, XPDK

Ans

✔ 1. PQLL

✘ 2. POLK

✘ 3. QPKL

✘ 4. QLPK

Question ID : **264330144906**
Option 1 ID : **264330567882**
Option 2 ID : **264330567880**
Option 3 ID : **264330567881**
Option 4 ID : **264330567879**
Status : **Answered**
Chosen Option : **1**

Q.43 **Three Statements are given followed by Three conclusions numbered I, II and III. Assuming the statements to be true, even if they seem to be at variance with commonly known facts, decide which of the conclusions logically follow(s) from the statements.**

Statements:

All watches are cameras.

No camera is a pen.

Some watches are balls.

Conclusions:

I. Some balls are cameras.

II. No ball is a pen.

III. No pen is a watch.

Ans
✔ 1. Both conclusions I and III follow.
✘ 2. Only conclusion I follows.
✘ 3. Only conclusion II follows.
✘ 4. Both conclusions I and II follow.

Question ID : **264330144912**
Option 1 ID : **264330567904**
Option 2 ID : **264330567906**
Option 3 ID : **264330567905**
Option 4 ID : **264330567903**
Status : **Answered**
Chosen Option : **1**

Q.44 **Three of the following four letter-clusters are alike in a certain way and one is different. Pick the odd one out.**

Ans
✘ 1. FUW
✔ 2. NMP
✘ 3. KPR
✘ 4. BYA

Question ID : **26433057222**
Option 1 ID : **264330223873**
Option 2 ID : **264330223874**
Option 3 ID : **264330223875**
Option 4 ID : **264330223872**
Status : **Answered**
Chosen Option : **2**

Q.45 **Select the number from among the given options that can replace the question mark (?) in the following series.**
43, 47, 55, 67, ?

Ans
✘ 1. 81
✘ 2. 85
✘ 3. 87
✔ 4. 83

Question ID : **264330112672**
Option 1 ID : **264330442773**
Option 2 ID : **264330442775**
Option 3 ID : **264330442776**
Option 4 ID : **264330442774**
Status : **Answered**
Chosen Option : **4**

Q.46 **'P + Q' means 'P is the wife of Q'**
'P – Q' means 'P is the daughter of Q'
'P × Q' means 'P is the father of Q'
'P ÷ Q' means 'P is the brother of Q'
If 'V + M ÷ R – K', how is R related to V?

Ans

✗ 1. Sister

✗ 2. Husband's mother

✗ 3. Brother

✓ 4. Husband's sister

Question ID : **264330102471**
Option 1 ID : **264330402315**
Option 2 ID : **264330402316**
Option 3 ID : **264330402313**
Option 4 ID : **264330402314**
Status : **Answered**
Chosen Option : **4**

Q.47

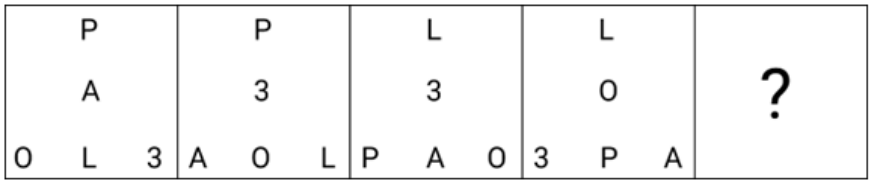

Which figure should replace the question mark (?) in the following series to continue the pattern?

Ans

✗ 1.

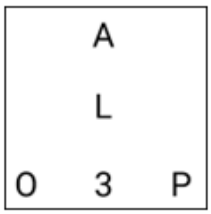

✗ 2.

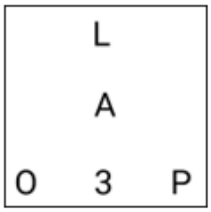

✗ 3.

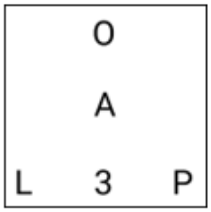

✓ 4.

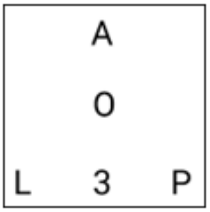

Question ID : **264330129593**
Option 1 ID : **264330507739**
Option 2 ID : **264330507738**
Option 3 ID : **264330507741**
Option 4 ID : **264330507740**
Status : **Answered**
Chosen Option : **4**

Q.48 **Select the option that is related to the fifth number in the same way as the second number is related to the first number and the fourth number is related to the third number.**
15 : 145 :: 10 : 95 :: 20 : ?

Ans
✗ 1. 190
✓ 2. 195
✗ 3. 200
✗ 4. 205

Question ID : **26433089553**
Option 1 ID : **264330351713**
Option 2 ID : **264330351714**
Option 3 ID : **264330351715**
Option 4 ID : **264330351716**
Status : **Answered**
Chosen Option : **2**

Q.49 **Shruti departs from her home and walks 47 m towards the west. She then turns right and walks 18 m. She turns left and walks 53 m. She takes a final left turn and walks 30 m. How far is she from a pole which is exactly 12 m to the south of her home? (Assume that all the turns are 90° turns only.)**

Ans
✓ 1. 100 m
✗ 2. 90 m
✗ 3. 110 m
✗ 4. 105 m

Question ID : **264330131619**
Option 1 ID : **264330515576**
Option 2 ID : **264330515575**
Option 3 ID : **264330515577**
Option 4 ID : **264330515578**
Status : **Answered**
Chosen Option : **1**

Q.50 **Select the set in which the numbers are related in the same way as are the numbers of the following sets.**
(NOTE : Operations should be performed on the whole numbers, without breaking down the numbers into its constituent digits. E.g. 13 – Operations on 13 such as adding/subtracting/multiplying etc. to 13 can be performed. Breaking down 13 into 1 and 3 and then performing mathematical operations on 1 and 3 is not allowed)
(2, 35, 5)
(6, 50, 4)

Ans
✓ 1. (4, 45, 5)
✗ 2. (3, 35, 5)
✗ 3. (9, 60, 4)
✗ 4. (3, 100, 7)

Question ID : **26433087038**
Option 1 ID : **264330341794**
Option 2 ID : **264330341795**
Option 3 ID : **264330341796**
Option 4 ID : **264330341793**
Status : **Answered**
Chosen Option : **1**

Section : **General Awareness**

Q.1 Which process of phase transition is the reverse of deposition?

Ans
✔ 1. Sublimation
✘ 2. Fusion
✘ 3. Solidification
✘ 4. Vaporisation

Question ID : **264330169304**
Option 1 ID : **264330663998**
Option 2 ID : **264330663995**
Option 3 ID : **264330663997**
Option 4 ID : **264330663996**
Status : **Answered**
Chosen Option : **1**

Q.2 Identify the odd term with respect to allotropes of carbon.

Ans
✘ 1. Buckminsterfullerene
✘ 2. Graphite
✔ 3. Tungsten
✘ 4. Diamond

Question ID : **264330134858**
Option 1 ID : **264330528368**
Option 2 ID : **264330528369**
Option 3 ID : **264330528367**
Option 4 ID : **264330528370**
Status : **Answered**
Chosen Option : **4**

Q.3 To which of the following dynasties were the Vatapi Chalukyas tributary princes?

Ans
✘ 1. Kalyani Chalukyas
✘ 2. Cholas
✘ 3. Pallavas
✔ 4. Kadambas

Question ID : **264330106603**
Option 1 ID : **264330418716**
Option 2 ID : **264330418714**
Option 3 ID : **264330418715**
Option 4 ID : **264330418713**
Status : **Answered**
Chosen Option : **3**

Q.4 Who succeeded in securing trading concessions for the East India Company from Mughal Emperor Jahangir?

Ans
✘ 1. John Mildenhall
✘ 2. Captain Hawkins
✘ 3. Captain Best
✔ 4. Thomas Roe

Question ID : **264330112187**
Option 1 ID : **264330440835**
Option 2 ID : **264330440833**
Option 3 ID : **264330440834**
Option 4 ID : **264330440836**
Status : **Answered**
Chosen Option : **2**

Q.5 Which of the following is correct match between column-A and column-B?

Colum-A (Type of rock)	Column-B (Method of formation)
i. Sedimentary-rock	a. Transformed its chemical qualities from other type of rocks
ii. Metamorphic rock	b. Derived from magma that was poured out or ejected at the Earth's surface
iii. Igneous rock	c. Formed from fragments of other rocks or the remains of plants or animals

Ans
- ✗ 1. i-a, ii-b, iii-c
- ✗ 2. i-b, ii-a, iii-c
- ✓ 3. i-c, ii-a, iii-b
- ✗ 4. i-a, ii-c, iii-b

Question ID : **264330111919**
Option 1 ID : **264330439761**
Option 2 ID : **264330439762**
Option 3 ID : **264330439763**
Option 4 ID : **264330439764**
Status : **Not Answered**
Chosen Option : **--**

Q.6 The first Asian Games was held in _____at _____.

Ans
- ✗ 1. 1984, Nepal
- ✓ 2. 1951, New Delhi
- ✗ 3. 1983, Bangladesh
- ✗ 4. 1981, New Delhi

Question ID : **264330110363**
Option 1 ID : **264330433729**
Option 2 ID : **264330433731**
Option 3 ID : **264330433732**
Option 4 ID : **264330433730**
Status : **Answered**
Chosen Option : **4**

Q.7 Which of the following is related to a purificatory ceremony called shuddhi for those Hindus who had been converted to other religions like Islam and Christianity?

Ans
- ✗ 1. Veda Samaj
- ✗ 2. Ramakrishna Mission
- ✗ 3. Brahmo Samaj
- ✓ 4. Arya Samaj

Question ID : **264330165403**
Option 1 ID : **264330648693**
Option 2 ID : **264330648694**
Option 3 ID : **264330648691**
Option 4 ID : **264330648692**
Status : **Answered**
Chosen Option : **3**

Q.8 **Which is a reversible, fluorescent red, acidic dye used to stain cytoplasm, red blood cells, collagen and muscle fibres for histological examination?**

Ans
- ✔ 1. Eosin
- ✘ 2. Safranin
- ✘ 3. Crystal violet
- ✘ 4. Alizarin

Question ID : **264330113470**
Option 1 ID : **264330445966**
Option 2 ID : **264330445967**
Option 3 ID : **264330445965**
Option 4 ID : **264330445968**
Status : **Not Answered**
Chosen Option : **--**

Q.9 **The Family Courts (Amendment) Bill, 2022, is with regards to which of the following states?**

Ans
- ✘ 1. Nagaland and Tripura
- ✔ 2. Nagaland and Himachal Pradesh
- ✘ 3. Tripura and Assam
- ✘ 4. Himachal Pradesh and Uttarakhand

Question ID : **264330158486**
Option 1 ID : **264330621303**
Option 2 ID : **264330621305**
Option 3 ID : **264330621304**
Option 4 ID : **264330621306**
Status : **Not Answered**
Chosen Option : **--**

Q.10 **Which of the following pairs of locations are famous for Buddhist railings and gateways?**

Ans
- ✔ 1. Bharhut and Amravati
- ✘ 2. Patna and Rajgir
- ✘ 3. Parasnath and Ajanta
- ✘ 4. Sarnath and Kushinagar

Question ID : **264330141801**
Option 1 ID : **264330555524**
Option 2 ID : **264330555526**
Option 3 ID : **264330555523**
Option 4 ID : **264330555525**
Status : **Answered**
Chosen Option : **4**

Q.11 **'The Last Song of Dusk' is the debut novel of:**

Ans
- ✘ 1. Ravinder Singh
- ✘ 2. Ira Trivedi
- ✔ 3. Siddharth Dhanvant Shanghvi
- ✘ 4. Nikita Singh

Question ID : **26433071714**
Option 1 ID : **264330281283**
Option 2 ID : **264330281282**
Option 3 ID : **264330281281**
Option 4 ID : **264330281280**
Status : **Not Answered**
Chosen Option : **--**

Q.12 **Who was one of the 20th century's foremost exponents of the Bharatanatyam style of classical dance?**

Ans
- ✗ 1. Nirmala Mehta
- ✓ 2. T Balasaraswati
- ✗ 3. Bijayini Satpathy
- ✗ 4. Kumudini Lakhia

Question ID : **264330157015**
Option 1 ID : **264330615438**
Option 2 ID : **264330615436**
Option 3 ID : **264330615437**
Option 4 ID : **264330615435**
Status : **Answered**
Chosen Option : **2**

Q.13 **Certain provisions of the Benami Transactions (Prohibition) Act were struck off by the Supreme Court. In which year was this law originally enacted?**

Ans
- ✗ 1. 1998
- ✗ 2. 1980
- ✗ 3. 1999
- ✓ 4. 1988

Question ID : **264330156982**
Option 1 ID : **264330615303**
Option 2 ID : **264330615306**
Option 3 ID : **264330615305**
Option 4 ID : **264330615304**
Status : **Not Answered**
Chosen Option : **--**

Q.14 **The Kailash temple is located inside _____.**

Ans
- ✗ 1. Khandgiri Caves
- ✓ 2. Ellora Caves
- ✗ 3. Ajanta Caves
- ✗ 4. Elephanta Caves

Question ID : **26433066564**
Option 1 ID : **264330260781**
Option 2 ID : **264330260783**
Option 3 ID : **264330260782**
Option 4 ID : **264330260780**
Status : **Answered**
Chosen Option : **2**

Q.15 **Who among the following is the writer of 'Man's Search for Meaning'?**

Ans
- ✗ 1. Alfred Lansing
- ✗ 2. Elie Wiesel
- ✓ 3. Viktor E Frankl
- ✗ 4. Edith Eger

Question ID : **264330144840**
Option 1 ID : **264330567617**
Option 2 ID : **264330567616**
Option 3 ID : **264330567615**
Option 4 ID : **264330567618**
Status : **Not Answered**
Chosen Option : **--**

Q.16 Which of the following countries is related with high yielding variety seeds that are used as part of Green Revolution policies in India?

Ans
✗ 1. Russia
✓ 2. Mexico
✗ 3. China
✗ 4. The US

Question ID : **264330111754**
Option 1 ID : **264330439104**
Option 2 ID : **264330439102**
Option 3 ID : **264330439103**
Option 4 ID : **264330439101**
Status : **Answered**
Chosen Option : **2**

Q.17 Sohrai, Karam and Jawa festivals are celebrated in which state of India?

Ans
✗ 1. Rajasthan
✗ 2. Andhra Pradesh
✗ 3. Haryana
✓ 4. Jharkhand

Question ID : **264330111160**
Option 1 ID : **264330436728**
Option 2 ID : **264330436725**
Option 3 ID : **264330436726**
Option 4 ID : **264330436727**
Status : **Answered**
Chosen Option : **4**

Q.18 Which concept was proposed by Hutchinson in 1957 to express the relationship of an individual or population to all aspects of its environment?

Ans
✗ 1. Ecological stratification
✗ 2. Ecological pyramid
✗ 3. Ecological succession
✓ 4. Ecological niche

Question ID : **264330131003**
Option 1 ID : **264330513125**
Option 2 ID : **264330513126**
Option 3 ID : **264330513124**
Option 4 ID : **264330513123**
Status : **Not Answered**
Chosen Option : **--**

Q.19 'Paro Tsechu' is one of the most popular festivals in _____.

Ans
✗ 1. Maldives
✓ 2. Bhutan
✗ 3. Myanmar
✗ 4. China

Question ID : **264330119833**
Option 1 ID : **264330469607**
Option 2 ID : **264330469609**
Option 3 ID : **264330469610**
Option 4 ID : **264330469608**
Status : **Not Answered**
Chosen Option : **--**

Q.20 From which state of India does Indira PP Bora, internationally acclaimed exponent of Bharatanatyam, Kuchipudi and Sattriya dances conferred with Padma Shri belong?

Ans
- ✗ 1. Kerala
- ✗ 2. West Bengal
- ✗ 3. Tamil Nadu
- ✓ 4. Assam

Question ID : **264330144843**
Option 1 ID : **264330567629**
Option 2 ID : **264330567630**
Option 3 ID : **264330567628**
Option 4 ID : **264330567627**
Status : **Answered**
Chosen Option : **2**

Q.21 Which of the following has NOT been a positive impact of the Green Revolution in India?

Ans
- ✗ 1. Benefits to farmers
- ✗ 2. Industrial growth
- ✗ 3. Reduced import of food grains
- ✓ 4. Non-food grains excluded

Question ID : **26433064538**
Option 1 ID : **264330252745**
Option 2 ID : **264330252746**
Option 3 ID : **264330252744**
Option 4 ID : **264330252747**
Status : **Answered**
Chosen Option : **2**

Q.22 Which essential micronutrient plays a clear role in the synthesis, storage and secretion of insulin in the hexameric form as well as in the conformational integrity of insulin?

Ans
- ✓ 1. Zinc
- ✗ 2. Fluoride
- ✗ 3. Selenium
- ✗ 4. Phosphorus

Question ID : **264330113464**
Option 1 ID : **264330445941**
Option 2 ID : **264330445944**
Option 3 ID : **264330445942**
Option 4 ID : **264330445943**
Status : **Not Answered**
Chosen Option : **--**

Q.23 Guru Gangadhar Pradhan Award is given in which field of art?

Ans
- ✗ 1. Theatre
- ✗ 2. Textile Art
- ✓ 3. Dance
- ✗ 4. Painting

Question ID : **264330130532**
Option 1 ID : **264330511241**
Option 2 ID : **264330511242**
Option 3 ID : **264330511239**
Option 4 ID : **264330511240**
Status : **Answered**
Chosen Option : **1**

Q.24 Who was announced as the best male athlete in 36th National Games 2022?

Ans
- ✗ 1. Amlan Borgohain
- ✓ 2. Sajan Prakash
- ✗ 3. Ankur Goyal
- ✗ 4. Praveen Chitravel

Question ID : **264330120051**
Option 1 ID : **264330470460**
Option 2 ID : **264330470462**
Option 3 ID : **264330470461**
Option 4 ID : **264330470459**
Status : **Answered**
Chosen Option : **3**

Q.25 For how many days is the Tirupati Tirumala Brahmotsavam organised?

Ans
- ✗ 1. 12
- ✓ 2. 9
- ✗ 3. 15
- ✗ 4. 5

Question ID : **26433074094**
Option 1 ID : **264330290498**
Option 2 ID : **264330290497**
Option 3 ID : **264330290499**
Option 4 ID : **264330290496**
Status : **Not Answered**
Chosen Option : **--**

Q.26 In November 2022, who became the 50th Chief Justice of India?

Ans
- ✗ 1. Justice S Abdul Nazeer
- ✗ 2. Justice Hemant Gupta
- ✓ 3. Justice DY Chandrachud
- ✗ 4. Justice Indira Banerjee

Question ID : **264330158509**
Option 1 ID : **264330621395**
Option 2 ID : **264330621398**
Option 3 ID : **264330621397**
Option 4 ID : **264330621396**
Status : **Answered**
Chosen Option : **3**

Q.27 What is the frequency of the Kalidas Samman?

Ans
- ✗ 1. Once in three years
- ✗ 2. Once in two years
- ✓ 3. Once in a year
- ✗ 4. Once in five years

Question ID : **264330157020**
Option 1 ID : **264330615457**
Option 2 ID : **264330615456**
Option 3 ID : **264330615455**
Option 4 ID : **264330615458**
Status : **Answered**
Chosen Option : **2**

Q.28 All the changes in climate and weather takes place in _____.

Ans
- ✗ 1. mesosphere
- ✓ 2. Troposphere
- ✗ 3. Thermosphere
- ✗ 4. stratosphere

Question ID : **264330117620**
Option 1 ID : **264330462505**
Option 2 ID : **264330462507**
Option 3 ID : **264330462508**
Option 4 ID : **264330462506**
Status : **Answered**
Chosen Option : **4**

Q.29 _____ is an instrument under the Liquidity Adjustment Facility (LAF) at which RBI lends to commercial banks.

Ans
- ✓ 1. Repo rate
- ✗ 2. Reverse repo rate
- ✗ 3. Bank rate
- ✗ 4. Cash reserve ratio

Question ID : **264330109976**
Option 1 ID : **264330432182**
Option 2 ID : **264330432183**
Option 3 ID : **264330432181**
Option 4 ID : **264330432184**
Status : **Answered**
Chosen Option : **3**

Q.30 What is the national female workforce participation rate as per the Census of India 2011?

Ans
- ✗ 1. 30.02%
- ✗ 2. 53.26%
- ✗ 3. 53.03%
- ✓ 4. 25.51%

Question ID : **264330166820**
Option 1 ID : **264330654316**
Option 2 ID : **264330654315**
Option 3 ID : **264330654317**
Option 4 ID : **264330654318**
Status : **Not Answered**
Chosen Option : **--**

Q.31 Which of the following is a FALSE statement in the context of government budget?

Ans
- ✗ 1. There is no future obligation to return the amount in case of revenue receipts.
- ✗ 2. Profit earned through Indian Railways is a part of non-tax revenue.
- ✓ 3. Fees and fines collected is an example of capital receipt.
- ✗ 4. Recovery of a loan is a capital receipt.

Question ID : **264330109079**
Option 1 ID : **264330428593**
Option 2 ID : **264330428595**
Option 3 ID : **264330428596**
Option 4 ID : **264330428594**
Status : **Answered**
Chosen Option : **1**

Q.32 Which of the following statements is NOT true about the moist deciduous forests of India?

Ans
- ✗ 1. They grow in regions with rainfall of 100-200 cm.
- ✗ 2. They are found in the foothills of Himalayas.
- ✓ 3. They are found in the plains of Bihar and Uttar Pradesh.
- ✗ 4. Sal, amla, shisham and mahua are some of the main species of these forests.

Question ID : **264330166805**
Option 1 ID : **264330654255**
Option 2 ID : **264330654258**
Option 3 ID : **264330654256**
Option 4 ID : **264330654257**
Status : **Not Answered**
Chosen Option : **--**

Q.33 In Himalayas, the _____ temperature with increasing altitude causes the change in vegetation.

Ans
- ✗ 1. increasing
- ✓ 2. decreasing
- ✗ 3. fluctuating
- ✗ 4. stable

Question ID : **264330170002**
Option 1 ID : **264330666684**
Option 2 ID : **264330666683**
Option 3 ID : **264330666686**
Option 4 ID : **264330666685**
Status : **Answered**
Chosen Option : **1**

Q.34 Cristiano Ronaldo belongs to which country?

Ans
- ✗ 1. Brazil
- ✓ 2. Portugal
- ✗ 3. Germany
- ✗ 4. Argentina

Question ID : **264330110357**
Option 1 ID : **264330433705**
Option 2 ID : **264330433707**
Option 3 ID : **264330433708**
Option 4 ID : **264330433706**
Status : **Answered**
Chosen Option : **2**

Q.35 The rule that 'it can move only one square in any direction' applies to whom in a game of chess?

Ans
- ✗ 1. The Rook
- ✓ 2. The King
- ✗ 3. The Bishop
- ✗ 4. The Queen

Question ID : **264330109856**
Option 1 ID : **264330431703**
Option 2 ID : **264330431701**
Option 3 ID : **264330431704**
Option 4 ID : **264330431702**
Status : **Answered**
Chosen Option : **2**

Q.36 Samudragupta's achievements are recorded in a long inscription called Prashasti by his court poet, _____.

Ans
- ✓ 1. Harisena
- ✗ 2. Rudrasena
- ✗ 3. Kalhan
- ✗ 4. Kalidasa

Question ID : **264330114811**
Option 1 ID : **264330451331**
Option 2 ID : **264330451329**
Option 3 ID : **264330451330**
Option 4 ID : **264330451332**
Status : **Answered**
Chosen Option : **1**

Q.37 The 'Urban Self Employment Programme' and the 'Urban Wage Employment Programme' are the two special components of which poverty alleviation programme of India?

Ans
- ✓ 1. Swarna Jayanti Shahari Rozgar Yojana
- ✗ 2. Pradhan Mantri Gramodaya Yojana
- ✗ 3. Antyodaya Anna Yojana
- ✗ 4. Rural Employment Generation Programme

Question ID : **264330130599**
Option 1 ID : **264330511510**
Option 2 ID : **264330511508**
Option 3 ID : **264330511507**
Option 4 ID : **264330511509**
Status : **Answered**
Chosen Option : **3**

Q.38 Which article allows the state to make provisions for the upliftment of certain categories of people like socially and culturally backward classes and Scheduled caste and Scheduled Tribes?

Ans
✔ 1. Article 15
✘ 2. Article 14
✘ 3. Article 16
✘ 4. Article 17

Question ID : **264330112775**
Option 1 ID : **264330443186**
Option 2 ID : **264330443185**
Option 3 ID : **264330443187**
Option 4 ID : **264330443188**
Status : **Answered**
Chosen Option : **4**

Q.39 When do the drugs used as medicines become potential poisons?

Ans
✘ 1. When doses are taken as recommended
✘ 2. When doses are taken at the recommended time and in the recommended quantity
✔ 3. When doses are taken higher than recommended
✘ 4. When doses are taken lower than recommended

Question ID : **264330111560**
Option 1 ID : **264330438327**
Option 2 ID : **264330438328**
Option 3 ID : **264330438326**
Option 4 ID : **264330438325**
Status : **Answered**
Chosen Option : **3**

Q.40 What was the symbol Henry Moseley used for denoting atomic number?

Ans
✘ 1. M
✘ 2. U
✘ 3. A
✔ 4. Z

Question ID : **264330137303**
Option 1 ID : **264330537842**
Option 2 ID : **264330537841**
Option 3 ID : **264330537840**
Option 4 ID : **264330537839**
Status : **Answered**
Chosen Option : **3**

Q.41 Who was the first defence minister of India?

Ans
✘ 1. Kailash Nath Katju
✔ 2. Baldev Singh
✘ 3. YB Chavan
✘ 4. Swaran Singh

Question ID : **264330133076**
Option 1 ID : **264330521358**
Option 2 ID : **264330521356**
Option 3 ID : **264330521355**
Option 4 ID : **264330521357**
Status : **Answered**
Chosen Option : **2**

Q.42 Which of the following civilian awards was conferred upon Mulayam Singh Yadav (Posthumous) for the year 2023?

Ans
✗ 1. Padma Shri
✗ 2. Padma Bhushan
✓ 3. Padma Vibhushan
✗ 4. Bharat Ratna

Question ID : **264330133007**
Option 1 ID : **264330521086**
Option 2 ID : **264330521085**
Option 3 ID : **264330521084**
Option 4 ID : **264330521083**
Status : **Answered**
Chosen Option : **3**

Q.43 International Yoga Day is celebrated on _____.

Ans
✗ 1. 20 June
✗ 2. 23 June
✗ 3. 22 June
✓ 4. 21 June

Question ID : **264330110353**
Option 1 ID : **264330433689**
Option 2 ID : **264330433692**
Option 3 ID : **264330433691**
Option 4 ID : **264330433690**
Status : **Answered**
Chosen Option : **3**

Q.44 Madhuri Barthwal, the Padma Shri Awardee in 2022, is famous for her contribution to the field of:

Ans
✓ 1. Garhwali folk music
✗ 2. Kashmiri folk music
✗ 3. Punjabi folk music
✗ 4. Bundelkhandi folk music

Question ID : **26433064635**
Option 1 ID : **264330253133**
Option 2 ID : **264330253135**
Option 3 ID : **264330253132**
Option 4 ID : **264330253134**
Status : **Answered**
Chosen Option : **1**

Q.45 Which of the following Vedas depicts the life of the early Vedic people of India and has a collection of 1028 hymns divided into 10 mandalas?

Ans
✗ 1. Samaveda
✗ 2. Atharvaveda
✗ 3. Yajurveda
✓ 4. Rigveda

Question ID : **264330165335**
Option 1 ID : **264330648421**
Option 2 ID : **264330648419**
Option 3 ID : **264330648422**
Option 4 ID : **264330648420**
Status : **Answered**
Chosen Option : **4**

Q.46 From which of the following cities does the National Remote Sensing Centre provide acquisition of data and its processing under satellite communication?

Ans
✗ 1. New Delhi
✓ 2. Hyderabad
✗ 3. Chennai
✗ 4. Bengaluru

Question ID : **264330163222**
Option 1 ID : **264330640200**
Option 2 ID : **264330640202**
Option 3 ID : **264330640199**
Option 4 ID : **264330640201**
Status : **Answered**
Chosen Option : **4**

Q.47 Pandit Ravi Shankar is an exponent of which musical instrument?

Ans
✓ 1. Sitar
✗ 2. Sarangi
✗ 3. Sarod
✗ 4. Veena

Question ID : **26433064242**
Option 1 ID : **264330251563**
Option 2 ID : **264330251562**
Option 3 ID : **264330251561**
Option 4 ID : **264330251560**
Status : **Answered**
Chosen Option : **1**

Q.48 At which of the following places was the ship building industry started in 1941?

Ans
✗ 1. Damodar
✓ 2. Vishakhapatnam
✗ 3. Eluru
✗ 4. Kurnool

Question ID : **264330163214**
Option 1 ID : **264330640168**
Option 2 ID : **264330640169**
Option 3 ID : **264330640170**
Option 4 ID : **264330640167**
Status : **Answered**
Chosen Option : **2**

Q.49 The Provincial elections were held for the first time in _____ under the Government of India Act, 1935.

Ans
✗ 1. 1935
✓ 2. 1937
✗ 3. 1936
✗ 4. 1938

Question ID : **264330111395**
Option 1 ID : **264330437666**
Option 2 ID : **264330437668**
Option 3 ID : **264330437665**
Option 4 ID : **264330437667**
Status : **Answered**
Chosen Option : **2**

Q.50 **Which synthetic aromatic organic compound inhibits the chemical breakdown of food that occurs in the presence of oxygen, commonly used in foods such as crackers, microwave popcorn, butter and chicken nuggets?**

Ans
✔ 1. Tertiary butyl hydroquinone
✘ 2. Diethyltoluamide
✘ 3. Sodium hypochlorite
✘ 4. 1,4-dichlorobenzene

Question ID : **264330131009**
Option 1 ID : **264330513149**
Option 2 ID : **264330513148**
Option 3 ID : **264330513150**
Option 4 ID : **264330513147**
Status : **Answered**
Chosen Option : **1**

Section : **English Language and Comprehension**

Q.1 **Parts of the following sentence have been given as options. One of them may contain an error. Select the part that contains the error from the given options. If you don't find any error, mark 'No error' as your answer.**

I have never played a hero before, so I jump at the chance.

Ans
✔ 1. So I jump at the chance
✘ 2. a hero before
✘ 3. I have never played
✘ 4. No error

Question ID : **26433090488**
Option 1 ID : **264330355403**
Option 2 ID : **264330355402**
Option 3 ID : **264330355401**
Option 4 ID : **264330355404**
Status : **Answered**
Chosen Option : **1**

Q.2 **Select the most appropriate option that can substitute the underlined segment in the given sentence.**

To take my parents on a pilgrimage by plane is <u>one of the goal of my life</u> after getting my first salary.

Ans
✘ 1. one of goal of my life
✘ 2. one of out of the goals of my life
✘ 3. one in the goal of my life
✔ 4. one of the goals of my life

Question ID : **26433096160**
Option 1 ID : **264330377409**
Option 2 ID : **264330377410**
Option 3 ID : **264330377412**
Option 4 ID : **264330377411**
Status : **Answered**
Chosen Option : **4**

Q.3 Select the option that expresses the given sentence in direct speech.

The teacher told the students that she had waited for them for about 15 minutes before leaving the class.

Ans

✗ 1. The teacher said to the students, "I could waited for you for about 15 minutes before leaving the class."

✗ 2. The teacher says, "I had waited for you for about 15 minutes before leaving the class."

✓ 3. The teacher said to the students, "I waited for you for about 15 minutes before leaving the class."

✗ 4. The teacher had said, "I had waited for you for about 15 minutes before leaving the class."

Question ID : **26433099081**
Option 1 ID : **264330388957**
Option 2 ID : **264330388958**
Option 3 ID : **264330388960**
Option 4 ID : **264330388959**
Status : **Answered**
Chosen Option : **3**

Q.4 Select the option that expresses the given sentence in active voice.

Human life will be prolonged by a new drug called new-med.

Ans

✗ 1. A new drug called new-med was prolonging human life.

✓ 2. A new drug called new-med will prolong human life.

✗ 3. A new drug called new-med is prolonging human life.

✗ 4. A new drug called new-med had prolonged human life.

Question ID : **26433089121**
Option 1 ID : **264330350002**
Option 2 ID : **264330350003**
Option 3 ID : **264330350001**
Option 4 ID : **264330350004**
Status : **Answered**
Chosen Option : **2**

Q.5 Select the most appropriate meaning of the underlined idiom in the following sentence.
After having worked on the study non-stop for twenty-three years, Harvey finally <u>called it a day</u> last week.

Ans

✓ 1. Stopped working on something

✗ 2. Started a new job

✗ 3. Honed a new skill

✗ 4. Decided to revise

Question ID : **264330168045**
Option 1 ID : **264330659069**
Option 2 ID : **264330659068**
Option 3 ID : **264330659070**
Option 4 ID : **264330659067**
Status : **Answered**
Chosen Option : **1**

Q.6 **The following sentence has been split into four segments. Identify the segment that contains a grammatical error.**
The judge decided that / the defendant was guilty of all charges, / and that a punishment of five years / in prison were appropriate.

Ans
✗ 1. the defendant was guilty of all charges,
✓ 2. in prison were appropriate
✗ 3. and that a punishment of five years
✗ 4. The judge decided that

Question ID : **264330137470**
Option 1 ID : **264330538500**
Option 2 ID : **264330538502**
Option 3 ID : **264330538501**
Option 4 ID : **264330538499**
Status : **Answered**
Chosen Option : **2**

Q.7 **Select the option that expresses the given sentence in passive voice.**
Those kids always watch cartoon movies.

Ans
✓ 1. Cartoon movies are watched by those kids always.
✗ 2. Cartoon movies are watching by those kids always.
✗ 3. Cartoon movies were watched by those kids always.
✗ 4. Cartoon movies watched by those kids always.

Question ID : **264330164357**
Option 1 ID : **264330644639**
Option 2 ID : **264330644642**
Option 3 ID : **264330644640**
Option 4 ID : **264330644641**
Status : **Answered**
Chosen Option : **1**

Q.8 **Select the most appropriate idiom for the underlined word segment.**
Low count of sales, despite the sincere efforts of the sales executive, has put her team <u>in a very difficult situation to escape from.</u>

Ans
✗ 1. Cut to the chase
✗ 2. Bury the hatchet
✗ 3. Right off the bat
✓ 4. In a tight corner

Question ID : **264330167998**
Option 1 ID : **264330658885**
Option 2 ID : **264330658886**
Option 3 ID : **264330658884**
Option 4 ID : **264330658883**
Status : **Answered**
Chosen Option : **4**

Q.9 **Select the option that expresses the given sentence in active voice.**
Your homework must be completed before the deadline.

Ans
✔ 1. You must complete your homework before the deadline.
✘ 2. Your homework should be completed before the deadline.
✘ 3. Your homework must have been completed before the deadline.
✘ 4. You must have completed your homework before the deadline.

Question ID : **264330164245**
Option 1 ID : **264330644212**
Option 2 ID : **264330644213**
Option 3 ID : **264330644211**
Option 4 ID : **264330644214**
Status : **Answered**
Chosen Option : **1**

Q.10 **Select the option that expresses the given sentence in direct speech.**
Manas said that Sooraj had arrived on Friday.

Ans
✘ 1. Manas say, “Sooraj arriving on Friday.”
✘ 2. Manas says, “Sooraj is arrived on Friday.”
✔ 3. Manas said, “Sooraj arrived on Friday.”
✘ 4. Manas says, “Sooraj has be arrives on Friday.”

Question ID : **264330135986**
Option 1 ID : **264330532787**
Option 2 ID : **264330532789**
Option 3 ID : **264330532788**
Option 4 ID : **264330532790**
Status : **Answered**
Chosen Option : **3**

Q.11 **Select the most appropriate ANTONYM of the given word.**
Mitigate

Ans
✘ 1. Reform
✘ 2. Sharpen
✘ 3. Mend
✔ 4. Aggravate

Question ID : **264330165264**
Option 1 ID : **264330648148**
Option 2 ID : **264330648150**
Option 3 ID : **264330648147**
Option 4 ID : **264330648149**
Status : **Answered**
Chosen Option : **4**

Q.12 **Sentences of a paragraph are given below in jumbled order. Arrange the sentences in the correct logical order to form a meaningful and coherent paragraph.**
A.A variety of diseases can be linked to unsanitary conditions and careless garbage disposal.
B.People understand the value of cleanliness but they often forget that they are also responsible for the cleanliness of the environment, that they are accountable for whatever waste they make and that simply getting rid of it from their homes will not help.
C.A clean and green environment is a fundamental tenet of sustainable development.
D.It could be due to a lack of information, pure laziness, or recklessness. Sometimes all it takes is a gentle nudge.

Ans
✗ 1. CBDA
✗ 2. ACDB
✓ 3. CABD
✗ 4. BDCA

Question ID : **264330117484**
Option 1 ID : **264330461961**
Option 2 ID : **264330461963**
Option 3 ID : **264330461964**
Option 4 ID : **264330461962**
Status : **Answered**
Chosen Option : **3**

Q.13 **Sentences of a paragraph are given below in jumbled order. Arrange the sentences in the correct order to form a meaningful and coherent paragraph.**

A. It marked the 5th World Council for the Welfare of the Blind in Sao Paulo.
B. The first Braille stamp was published by Canada Post in 2008.
C. Brazil, however, purchased the first raised-dot Braille stamp in the world in 1974.
D. It featured a yellow Labrador retriever guide dog, a species that is frequently used to assist the blind.

Ans
✗ 1. CBAD
✗ 2. ABCD
✓ 3. BDCA
✗ 4. DCAB

Question ID : **26433098151**
Option 1 ID : **264330385260**
Option 2 ID : **264330385257**
Option 3 ID : **264330385258**
Option 4 ID : **264330385259**
Status : **Answered**
Chosen Option : **3**

Q.14 **Sentences of a paragraph are given below in jumbled order. Arrange the sentences in the correct order to form a meaningful and coherent paragraph.**
A.Targeted advertising is playing an increasingly important role in social media marketing.
B.It wasn't until a few years ago that people began to perceive social media as a marketing tool.
C.Social media has long been regarded as a means of communicating with people via instant messaging and blogging.
D.In marketing, social media is a quick and easy means to share a company's information, such as advertising and products or services available to customers.

Ans
✔ 1. CBDA
✘ 2. DBCA
✘ 3. DCBA
✘ 4. ACDB

Question ID : **26433097528**
Option 1 ID : **264330382787**
Option 2 ID : **264330382788**
Option 3 ID : **264330382785**
Option 4 ID : **264330382786**
Status : **Answered**
Chosen Option : **1**

Q.15 **Select the most appropriate option that can substitute the underlined segment in the given sentence.**

River rafting is an adventure sport in which a group of five people <u>levitate through a river</u> in an inflatable raft.

Ans
✘ 1. deviate through a river
✘ 2. assemble through a river
✘ 3. alleviate through a river
✔ 4. navigate through a river

Question ID : **26433096164**
Option 1 ID : **264330377425**
Option 2 ID : **264330377428**
Option 3 ID : **264330377426**
Option 4 ID : **264330377427**
Status : **Answered**
Chosen Option : **3**

Q.16 **Select the most appropriate option to substitute the underlined segment in the given sentence.**
Vishnu was happy <u>to push the boat out for</u> his fiancée's birthday.

Ans
✘ 1. but seemed like pretending on
✘ 2. and felt so, that his heart started beating faster on
✔ 3. to spend a lot of money because he was celebrating
✘ 4. to take risks that could cause problems or danger on

Question ID : **264330164687**
Option 1 ID : **264330645918**
Option 2 ID : **264330645917**
Option 3 ID : **264330645916**
Option 4 ID : **264330645915**
Status : **Answered**
Chosen Option : **3**

Q.17 The following sentence has been split into four segments. Identify the segment that contains a grammatical error.
I love the dogs /; but I don't like / the dog my friend Tinzie / owns since it bites people.

Ans
- ✗ 1. owns since it bites people
- ✗ 2. ; but I don't like
- ✓ 3. I love the dogs
- ✗ 4. the dog my friend Tinzie

Question ID : **264330137224**
Option 1 ID : **264330537530**
Option 2 ID : **264330537528**
Option 3 ID : **264330537527**
Option 4 ID : **264330537529**
Status : **Answered**
Chosen Option : **1**

Q.18 Select the option that expresses the following sentence in direct speech.

The judge commanded them to call the first witness.

Ans
- ✓ 1. "Call the first witness," said the judge.
- ✗ 2. The first witness was commanded to come in.
- ✗ 3. "Please call the first witness," the judge pleaded.
- ✗ 4. The judge commanded the first witness to come in.

Question ID : **264330164201**
Option 1 ID : **264330644052**
Option 2 ID : **264330644054**
Option 3 ID : **264330644051**
Option 4 ID : **264330644053**
Status : **Answered**
Chosen Option : **1**

Q.19 Select the option that expresses the given sentence in active voice.

I was given this book by my English teacher.

Ans
- ✗ 1. This book was given to me by my English teacher.
- ✓ 2. My English teacher gave me this book.
- ✗ 3. This book gave me my English teacher.
- ✗ 4. My English teacher was given this book by me.

Question ID : **264330164592**
Option 1 ID : **264330645551**
Option 2 ID : **264330645552**
Option 3 ID : **264330645554**
Option 4 ID : **264330645553**
Status : **Answered**
Chosen Option : **2**

Q.20 **Select the most appropriate option that can substitute the underlined segment in the given sentence.**

She is <u>too good and real.</u>

Ans
- ✗ 1. more good and real
- ✗ 2. very good but real
- ✗ 3. too good but real
- ✓ 4. too good to be real

Question ID : **264330117269**
Option 1 ID : **264330461133**
Option 2 ID : **264330461136**
Option 3 ID : **264330461135**
Option 4 ID : **264330461134**
Status : **Answered**
Chosen Option : **4**

Q.21 **Select the most appropriate ANTONYM of the given word.**
Grandeur

Ans
- ✗ 1. Greatness
- ✗ 2. Assignment
- ✓ 3. Insignificance
- ✗ 4. Permission

Question ID : **264330139384**
Option 1 ID : **264330545990**
Option 2 ID : **264330545989**
Option 3 ID : **264330545987**
Option 4 ID : **264330545988**
Status : **Answered**
Chosen Option : **3**

Q.22 **Select the option that expresses the given sentence in passive voice.**
You should eat fresh fruits.

Ans
- ✗ 1. Fresh fruits should eat by you.
- ✗ 2. Fresh fruits should be eat by you.
- ✓ 3. Fresh fruits should be eaten by you.
- ✗ 4. Fresh fruits should be ate by you.

Question ID : **264330132777**
Option 1 ID : **264330520204**
Option 2 ID : **264330520206**
Option 3 ID : **264330520203**
Option 4 ID : **264330520205**
Status : **Answered**
Chosen Option : **3**

Q.23 **The following sentence has been split into four segments. Identify the segment that contains a grammatical error.**

The school authorities are / decided to close the high school / wing for the next three days / due to power failure.

Ans
✗ 1. due to power failure
✓ 2. The school authorities are
✗ 3. decided to close the high school
✗ 4. wing for the next three days

Question ID : **26433091955**
Option 1 ID : **264330361160**
Option 2 ID : **264330361157**
Option 3 ID : **264330361158**
Option 4 ID : **264330361159**
Status : **Answered**
Chosen Option : **2**

Q.24 **The following sentence has been split into four segments. Identify the segment that contains a grammatical error.**
Please tell me the truth, / is he here to have been investigating / the murder that / happened across the street?

Ans
✗ 1. happened across the street
✓ 2. is he here to have been investigating
✗ 3. Please tell me the truth,
✗ 4. the murder that

Question ID : **264330133410**
Option 1 ID : **264330522674**
Option 2 ID : **264330522672**
Option 3 ID : **264330522671**
Option 4 ID : **264330522673**
Status : **Answered**
Chosen Option : **2**

Q.25 **Select the most appropriate option to fill in the blank.**

The chemical spray is a very useful and distant weapon that may be used to attack from a long distance, _____ additional safety.

Ans
✓ 1. ensuring
✗ 2. minimising
✗ 3. following
✗ 4. developing

Question ID : **26433098917**
Option 1 ID : **264330388321**
Option 2 ID : **264330388324**
Option 3 ID : **264330388323**
Option 4 ID : **264330388322**
Status : **Answered**
Chosen Option : **1**

Q.26 Select the most appropriate ANTONYM of the given word.
Advent

Ans
✔ 1. Departure
✘ 2. Arrival
✘ 3. Experience
✘ 4. Attraction

Question ID : **264330168280**
Option 1 ID : **264330659989**
Option 2 ID : **264330659987**
Option 3 ID : **264330659990**
Option 4 ID : **264330659988**
Status : **Answered**
Chosen Option : **1**

Q.27 Select the most appropriate option to fill in the blank.

Dust has _____ in the crevices of the house.

Ans
✘ 1. flown
✔ 2. gathered
✘ 3. assembled
✘ 4. lived

Question ID : **26433098897**
Option 1 ID : **264330388241**
Option 2 ID : **264330388242**
Option 3 ID : **264330388243**
Option 4 ID : **264330388244**
Status : **Answered**
Chosen Option : **2**

Q.28 Select the most appropriate ANTONYM of the given word.
Mercurial

Ans
✘ 1. Flippant
✔ 2. Tranquil
✘ 3. Salacious
✘ 4. Bereaved

Question ID : **264330168041**
Option 1 ID : **264330659054**
Option 2 ID : **264330659052**
Option 3 ID : **264330659051**
Option 4 ID : **264330659053**
Status : **Answered**
Chosen Option : **2**

Q.29 Select the option that changes the form of narration in the following sentence.

The priest said to the convict, "Are you not ashamed of your misdeed?"

Ans
✗ 1. The priest enquired the convict of whether she is not ashamed of her misdeed.
✓ 2. The priest enquired of the convict if she was not ashamed of her misdeed.
✗ 3. The priest enquired of the convict that she was not ashamed of her misdeed.
✗ 4. The priest enquired of the convict if was she not ashamed of her misdeed.

Question ID : **264330163268**
Option 1 ID : **264330640385**
Option 2 ID : **264330640383**
Option 3 ID : **264330640384**
Option 4 ID : **264330640386**
Status : **Answered**
Chosen Option : **2**

Q.30 Select the most appropriate preposition to fill in the blank.
Are you afraid _____ the dark?

Ans
✓ 1. of
✗ 2. to
✗ 3. at
✗ 4. on

Question ID : **264330164312**
Option 1 ID : **264330644466**
Option 2 ID : **264330644464**
Option 3 ID : **264330644463**
Option 4 ID : **264330644465**
Status : **Answered**
Chosen Option : **1**

Q.31 Select the most appropriate option that can substitute the underlined segment in the given sentence.

The boy tried to complete the task on time because he <u>didn't want to miss farther tasks</u>.

Ans
✗ 1. doesn't want to miss farther tasks
✗ 2. didn't want of miss farther tasks
✗ 3. doesn't want to miss further tasks
✓ 4. didn't want to miss further tasks

Question ID : **264330100993**
Option 1 ID : **264330396517**
Option 2 ID : **264330396519**
Option 3 ID : **264330396518**
Option 4 ID : **264330396520**
Status : **Answered**
Chosen Option : **4**

Q.32 Select the option that expresses the given sentence in passive voice.
The company produces high-quality products.

Ans
✔ 1. High-quality products are produced by the company.
✘ 2. High-quality products are being produced by the company.
✘ 3. High-quality products were produced by the company.
✘ 4. High-quality products produced by the company.

Question ID : **264330168229**
Option 1 ID : **264330659792**
Option 2 ID : **264330659793**
Option 3 ID : **264330659791**
Option 4 ID : **264330659794**
Status : **Answered**
Chosen Option : **1**

Q.33 The following sentence has been split into four segments. Identify the segment that contains a grammatical error.

I do not like / your paying / for the food / every time.

Ans
✘ 1. every time
✔ 2. your paying
✘ 3. for the food
✘ 4. I do not like

Question ID : **264330102135**
Option 1 ID : **264330401008**
Option 2 ID : **264330401006**
Option 3 ID : **264330401007**
Option 4 ID : **264330401005**
Status : **Answered**
Chosen Option : **2**

Q.34 Select the option that expresses the given sentence in indirect speech.
She said, "I will dance tomorrow."

Ans
✔ 1. She said that she would dance the next day.
✘ 2. She said that she would dance tomorrow.
✘ 3. She said she would dance the next day.
✘ 4. She said that she will dance tomorrow.

Question ID : **264330168351**
Option 1 ID : **264330660270**
Option 2 ID : **264330660268**
Option 3 ID : **264330660269**
Option 4 ID : **264330660267**
Status : **Answered**
Chosen Option : **1**

Q.35 Select the most appropriate option to fill in the blank.

The most evident reason for cases pending in the Indian judiciary is an _____ representation of judges.

Ans
- ✗ 1. adequate
- ✗ 2. optimised
- ✗ 3. unlawful
- ✓ 4. insufficient

Question ID : **26433098915**
Option 1 ID : **264330388315**
Option 2 ID : **264330388316**
Option 3 ID : **264330388313**
Option 4 ID : **264330388314**
Status : **Answered**
Chosen Option : **4**

Q.36 Identify the ANTONYM of the following word in the given sentence.
Lethargy
The usually circumspect personnel's vigour for his duty was visible in his dealing with customers.

Ans
- ✗ 1. visible
- ✓ 2. vigour
- ✗ 3. circumspect
- ✗ 4. usually

Question ID : **264330135896**
Option 1 ID : **264330532442**
Option 2 ID : **264330532441**
Option 3 ID : **264330532440**
Option 4 ID : **264330532439**
Status : **Answered**
Chosen Option : **2**

Q.37 Select the most appropriate ANTONYM of the given word.
Abundance

Ans
- ✗ 1. Miser
- ✗ 2. Unpleasantness
- ✗ 3. Non-serious
- ✓ 4. Meagreness

Question ID : **264330137460**
Option 1 ID : **264330538465**
Option 2 ID : **264330538463**
Option 3 ID : **264330538466**
Option 4 ID : **264330538464**
Status : **Answered**
Chosen Option : **4**

Q.38 Select the option that expresses the given sentence in active voice.
A story has been written by Sarath.

Ans
✗ 1. Sarath was written by a story.
✗ 2. Sarath wrote a story.
✗ 3. Sarath have written a story.
✓ 4. Sarath has written a story.

Question ID : **264330164354**
Option 1 ID : **264330644627**
Option 2 ID : **264330644630**
Option 3 ID : **264330644628**
Option 4 ID : **264330644629**
Status : **Answered**
Chosen Option : **4**

Q.39 Select the most appropriate synonym of the underlined word to fill in the blank.

He has a <u>melancholic</u> temperament; he is often _____.

Ans
✗ 1. curious
✗ 2. glad
✗ 3. enthusiastic
✓ 4. gloomy

Question ID : **264330164195**
Option 1 ID : **264330644027**
Option 2 ID : **264330644028**
Option 3 ID : **264330644029**
Option 4 ID : **264330644030**
Status : **Answered**
Chosen Option : **4**

Q.40 Select the option that expresses the given sentence in direct speech.
The teacher reminded the students to submit their assignments by Friday.

Ans
✓ 1. "Submit your assignments by Friday," the teacher reminded the students.
✗ 2. "Submit your assignments by Friday," reminded the teacher to the students.
✗ 3. "Submit your assignments by Friday," the students were reminded by the teacher.
✗ 4. "Submit your assignments by Friday," the students were instructed by the teacher.

Question ID : **264330137489**
Option 1 ID : **264330538576**
Option 2 ID : **264330538575**
Option 3 ID : **264330538577**
Option 4 ID : **264330538578**
Status : **Answered**
Chosen Option : **1**

Q.41 **Select the most appropriate ANTONYM of the given word.**
Duty

Ans
✗ 1. Selection
✓ 2. Exemption
✗ 3. Option
✗ 4. Loophole

Question ID : **264330170181**
Option 1 ID : **264330667400**
Option 2 ID : **264330667402**
Option 3 ID : **264330667399**
Option 4 ID : **264330667401**
Status : **Answered**
Chosen Option : **3**

Q.42 **The following sentence has been divided into segments. One of them may contain an error. Select the segment that contains the error from the given options. If you don't find any error, mark 'No error' as your answer.**

Ignoring the red flag / warning in the beach / is no joke.

Ans
✗ 1. is no joke.
✗ 2. No Error
✓ 3. warning in the beach
✗ 4. Ignoring the red flag

Question ID : **26433096147**
Option 1 ID : **264330377359**
Option 2 ID : **264330377360**
Option 3 ID : **264330377358**
Option 4 ID : **264330377357**
Status : **Answered**
Chosen Option : **1**

Q.43 **Select the most appropriate option that can substitute the underlined segment in the given sentence.**
The heart that is <u>full of grieve</u> is heavy.

Ans
✗ 1. filled with grieve
✓ 2. full of grief
✗ 3. filling with grief
✗ 4. full of grieving

Question ID : **264330117048**
Option 1 ID : **264330460273**
Option 2 ID : **264330460275**
Option 3 ID : **264330460276**
Option 4 ID : **264330460274**
Status : **Answered**
Chosen Option : **1**

Q.44 **Select the most appropriate option to fill in the blank.**
Except the editing, all the other relevant parts of the movie _____.

Ans
✗ 1. is excellent
✗ 2. are being excellent
✓ 3. are excellent
✗ 4. was excellent

Question ID : **264330117214**
Option 1 ID : **264330460917**
Option 2 ID : **264330460918**
Option 3 ID : **264330460919**
Option 4 ID : **264330460920**
Status : **Answered**
Chosen Option : **3**

Q.45 **Select the most appropriate option that can substitute the underlined segment in the given sentence.**
Some teachers often praise their pupils' efforts while some use ridicule and irony.

Ans
✗ 1. vigilant
✗ 2. appreciation
✗ 3. abuse
✓ 4. sarcasm

Question ID : **264330117323**
Option 1 ID : **264330461349**
Option 2 ID : **264330461352**
Option 3 ID : **264330461351**
Option 4 ID : **264330461350**
Status : **Answered**
Chosen Option : **3**

Q.46 **In the following questions a statement has been given with highlighted text. Select the options that can replace the text with correct idiom or phrase.**
The trainee performed the task with extreme ease.

Ans
✓ 1. A piece of cake
✗ 2. Call it a day
✗ 3. At the eleventh hour
✗ 4. Swan song

Question ID : **264330120756**
Option 1 ID : **264330473239**
Option 2 ID : **264330473242**
Option 3 ID : **264330473240**
Option 4 ID : **264330473241**
Status : **Answered**
Chosen Option : **1**

Q.47 **Select the most appropriate synonym of the underlined word in the following sentence.**
The coach's instructions were <u>concise</u>, providing clear guidance to the team.

Ans
✗ 1. Verbose
✓ 2. Brief
✗ 3. Many
✗ 4. Lengthy

Question ID : **264330164642**
Option 1 ID : **264330645748**
Option 2 ID : **264330645749**
Option 3 ID : **264330645750**
Option 4 ID : **264330645747**
Status : **Answered**
Chosen Option : **2**

Q.48 **Select the most appropriate ANTONYM of the given word.**
Carry

Ans
✓ 1. Leave
✗ 2. Haul
✗ 3. Transfer
✗ 4. Take

Question ID : **264330168296**
Option 1 ID : **264330660050**
Option 2 ID : **264330660047**
Option 3 ID : **264330660048**
Option 4 ID : **264330660049**
Status : **Answered**
Chosen Option : **1**

Q.49 **Select the option that expresses the given sentence in direct speech.**
The travel agent asked whether I wanted to go by air or by sea.

Ans
✗ 1. The travel agent asked, "Did he want to go by air or sea?"
✗ 2. The travel agent asked, "Did you want to go by air or sea?"
✓ 3. The travel agent asked, "Do you want to go by air or sea?"
✗ 4. The travel agent asked, "How did you want to go by air or sea?"

Question ID : **264330137437**
Option 1 ID : **264330538375**
Option 2 ID : **264330538376**
Option 3 ID : **264330538378**
Option 4 ID : **264330538377**
Status : **Answered**
Chosen Option : **4**

Q.50 Select the option that expresses the given sentence in passive voice.
Look at the clock.

Ans
✗ 1. Let looked at the clock.
✗ 2. Let the clock be look at.
✗ 3. Let the clock look at.
✓ 4. Let the clock be looked at.

Question ID : **264330132775**
Option 1 ID : **264330520196**
Option 2 ID : **264330520195**
Option 3 ID : **264330520197**
Option 4 ID : **264330520198**
Status : **Answered**
Chosen Option : **4**

Q.51 Select the most appropriate option that can substitute the underlined segment in the given sentence. If there is no need to substitute it, select 'No substitution required'.

Though I was not happy, <u>I went to the reception because of the sake of my friend</u>.

Ans
✓ 1. I went to the reception for the sake of my friend
✗ 2. I will go to the reception for the sake of my friend
✗ 3. I went for the reception for the sake of my friend
✗ 4. I have gone to the reception because of the sake of my friend

Question ID : **26433091874**
Option 1 ID : **264330360833**
Option 2 ID : **264330360834**
Option 3 ID : **264330360835**
Option 4 ID : **264330360836**
Status : **Answered**
Chosen Option : **1**

Q.52 Select the most appropriate meaning for the given idiom.
Fall into line

Ans
✗ 1. Searching something
✓ 2. Adhere to rules
✗ 3. Fuming and shouting
✗ 4. Straight road to walk

Question ID : **264330168304**
Option 1 ID : **264330660079**
Option 2 ID : **264330660080**
Option 3 ID : **264330660081**
Option 4 ID : **264330660082**
Status : **Answered**
Chosen Option : **2**

Q.53 **Select the most appropriate option that can substitute the underlined segment in the given sentence.**

When Shruti called Naufal, he <u>was given the team a briefing of</u> the project.

Ans
- ✗ 1. has been giving the team a briefing of
- ✓ 2. was giving the team a briefing of
- ✗ 3. was gave the team a briefing of
- ✗ 4. had been given the team a briefing of

Question ID : **264330100999**
Option 1 ID : **264330396542**
Option 2 ID : **264330396544**
Option 3 ID : **264330396541**
Option 4 ID : **264330396543**
Status : **Answered**
Chosen Option : **2**

Q.54 **Identify the ANTONYM of the following word in the given sentence.**
Furious
The frantic leader was outraged at the failure of his subordinate who unexpectedly was unperturbed.

Ans
- ✗ 1. frantic
- ✓ 2. unperturbed
- ✗ 3. failure
- ✗ 4. outraged

Question ID : **264330135897**
Option 1 ID : **264330532443**
Option 2 ID : **264330532446**
Option 3 ID : **264330532445**
Option 4 ID : **264330532444**
Status : **Answered**
Chosen Option : **1**

Q.55 **The following sentence has been divided into parts. One of them may contain an error. Select the part that contains the error from the given options. If you don't find any error, mark 'No error' as your answer.**
If you permit me, / I will bring and show / all my drawings to you.

Ans
- ✓ 1. No error
- ✗ 2. I will bring and show
- ✗ 3. If you permit me,
- ✗ 4. all my drawings to you

Question ID : **264330139154**
Option 1 ID : **264330545194**
Option 2 ID : **264330545192**
Option 3 ID : **264330545191**
Option 4 ID : **264330545193**
Status : **Answered**
Chosen Option : **1**

Q.56 Select the option that changes the form of narration in the following sentence.

Rohan said, "I didn't tell any lie to anyone."

Ans
✔ 1. Rohan said that he had not told any lie to anyone.
✘ 2. Rohan said that I had not told any lie to anyone.
✘ 3. Rohan said that I did not tell any lie to anyone.
✘ 4. Rohan said that he did not tell any lie to anyone.

Question ID : **264330163267**
Option 1 ID : **264330640381**
Option 2 ID : **264330640380**
Option 3 ID : **264330640382**
Option 4 ID : **264330640379**
Status : **Answered**
Chosen Option : **1**

Q.57 Select the most appropriate option to fill in the blank.

No parents _____ to see their children ruin their future.

Ans
✘ 1. visualise
✔ 2. wish
✘ 3. think
✘ 4. predict

Question ID : **26433098895**
Option 1 ID : **264330388233**
Option 2 ID : **264330388235**
Option 3 ID : **264330388234**
Option 4 ID : **264330388236**
Status : **Answered**
Chosen Option : **2**

Q.58 Select the option that can substitute the bracketed word segment correctly and complete the following sentence meaningfully.
They didn't see you coming here, (is it)?

Ans
✔ 1. did they
✘ 2. didn't they
✘ 3. didn't you
✘ 4. did you

Question ID : **264330134147**
Option 1 ID : **264330525611**
Option 2 ID : **264330525612**
Option 3 ID : **264330525614**
Option 4 ID : **264330525613**
Status : **Answered**
Chosen Option : **1**

Q.59 **Select the most appropriate option that can substitute the underlined segment in the given sentence.**

I am very tired and need a chair to sit.

Ans
- ✗ 1. need a chair to sit for
- ✗ 2. need a chair to sit by
- ✓ 3. need a chair to sit on
- ✗ 4. need a chair to sit with

Question ID : **264330117268**
Option 1 ID : **264330461131**
Option 2 ID : **264330461130**
Option 3 ID : **264330461129**
Option 4 ID : **264330461132**
Status : **Answered**
Chosen Option : **3**

Q.60 **Select the most appropriate option that can substitute the underlined segment in the given sentence.**

Drop me a message when the food will be ready.

Ans
- ✗ 1. the food will be prepared
- ✗ 2. the food will ready
- ✗ 3. the food shall be ready
- ✓ 4. the food is ready

Question ID : **264330117264**
Option 1 ID : **264330461116**
Option 2 ID : **264330461113**
Option 3 ID : **264330461114**
Option 4 ID : **264330461115**
Status : **Answered**
Chosen Option : **4**

Q.61 **Select the most appropriate meaning of the given idiom.**
Up in arms

Ans
- ✗ 1. Standing tall
- ✗ 2. Doing exercise
- ✓ 3. Ready to fight
- ✗ 4. Unable to do something

Question ID : **264330135899**
Option 1 ID : **264330532453**
Option 2 ID : **264330532451**
Option 3 ID : **264330532452**
Option 4 ID : **264330532454**
Status : **Answered**
Chosen Option : **3**

Q.62 **Sentences of a paragraph are given below in jumbled order. Arrange the sentences in the correct order to form a meaningful and coherent paragraph.**
A. Changes in the nature of light are brought on by the Raman Effect.
B. It examines how light behaves when it passes through a solid, liquid, or gaseous transparent media.
C. Similar to how a striker scatters coins on a carom board, the phenomenon occurs when light energy particles called photons are scattered by the medium's molecules.
D. Understanding the molecular structure of chemical molecules requires knowledge of the Raman Effect.

Ans
✗ 1. CBDA
✗ 2. BCDA
✓ 3. ABCD
✗ 4. CABD

Question ID : **264330117158**
Option 1 ID : **264330460699**
Option 2 ID : **264330460697**
Option 3 ID : **264330460698**
Option 4 ID : **264330460700**
Status : **Answered**
Chosen Option : **3**

Q.63 **Select the option that expresses the following sentence in direct speech.**

He requested him to wait there till he returned.

Ans
✗ 1. “Till he returns, please wait here,” he requested.
✓ 2. He said to him, “Please wait here till I return.”
✗ 3. He asked him to wait here till here returns.
✗ 4. “Wait here till I return please!” he ordered.

Question ID : **264330164202**
Option 1 ID : **264330644057**
Option 2 ID : **264330644058**
Option 3 ID : **264330644056**
Option 4 ID : **264330644055**
Status : **Answered**
Chosen Option : **2**

Q.64 **Select the most appropriate option that can substitute the underlined segment in the given sentence.**

He asked me <u>what is my name</u>?

Ans
✗ 1. what is my name.
✗ 2. what my name has been.
✓ 3. what my name was.
✗ 4. what was my name?

Question ID : **264330117259**
Option 1 ID : **264330461094**
Option 2 ID : **264330461096**
Option 3 ID : **264330461093**
Option 4 ID : **264330461095**
Status : **Answered**
Chosen Option : **3**

Q.65 Select the option that expresses the following sentence in passive voice.
Agnes composed a song for her father's birthday.

Ans
✔ 1. A song was composed by Agnes for her father's birthday.
✘ 2. A song would have been composed by Agnes for her father's birthday.
✘ 3. A song was being composed by Agnes for her father's birthday.
✘ 4. A song had been composed by Agnes for her father's birthday.

Question ID : **264330164386**
Option 1 ID : **264330644756**
Option 2 ID : **264330644758**
Option 3 ID : **264330644757**
Option 4 ID : **264330644755**
Status : **Answered**
Chosen Option : **1**

Comprehension:

In the following passage, some words have been deleted. Read the passage carefully and select the most appropriate option to fill in each blank.

Cambridge University Press (1)_____ no responsibility for the persistence or accuracy of URLs for external or third-party internet websites referred to in (2)_____ publication, and (3)_____ guarantee that any content on such websites is, or will remain, accurate or appropriate. Information (4)_____ prices, travel timetables and other factual (5)_____ given in this work is correct at the time of first printing.

SubQuestion No : 66

Q.66 Select the most appropriate option to fill in blank no.1.

Ans
✔ 1. has
✘ 2. had
✘ 3. and
✘ 4. have

Question ID : **264330167897**
Option 1 ID : **264330658511**
Option 2 ID : **264330658513**
Option 3 ID : **264330658514**
Option 4 ID : **264330658512**
Status : **Answered**
Chosen Option : **1**

Comprehension:

In the following passage, some words have been deleted. Read the passage carefully and select the most appropriate option to fill in each blank.

Cambridge University Press (1)_____ no responsibility for the persistence or accuracy of URLs for external or third-party internet websites referred to in (2)_____ publication, and (3)_____ guarantee that any content on such websites is, or will remain, accurate or appropriate. Information (4)_____ prices, travel timetables and other factual (5)_____ given in this work is correct at the time of first printing.

SubQuestion No : 67

Q.67 Select the most appropriate option to fill in blank no.2.

Ans

✗ 1. that

✗ 2. here

✗ 3. there

✓ 4. this

Question ID : **264330167898**
Option 1 ID : **264330658515**
Option 2 ID : **264330658518**
Option 3 ID : **264330658517**
Option 4 ID : **264330658516**
Status : **Answered**
Chosen Option : **4**

Comprehension:

In the following passage, some words have been deleted. Read the passage carefully and select the most appropriate option to fill in each blank.

Cambridge University Press (1)_____ no responsibility for the persistence or accuracy of URLs for external or third-party internet websites referred to in (2)_____ publication, and (3)_____ guarantee that any content on such websites is, or will remain, accurate or appropriate. Information (4)_____ prices, travel timetables and other factual (5)_____ given in this work is correct at the time of first printing.

SubQuestion No : 68

Q.68 Select the most appropriate option to fill in blank no.3.

Ans

✗ 1. do not

✗ 2. have not

✓ 3. does not

✗ 4. did not

Question ID : **264330167899**
Option 1 ID : **264330658519**
Option 2 ID : **264330658522**
Option 3 ID : **264330658520**
Option 4 ID : **264330658521**
Status : **Answered**
Chosen Option : **3**

Comprehension:

In the following passage, some words have been deleted. Read the passage carefully and select the most appropriate option to fill in each blank.

Cambridge University Press (1)_____ no responsibility for the persistence or accuracy of URLs for external or third-party internet websites referred to in (2)_____ publication, and (3)_____ guarantee that any content on such websites is, or will remain, accurate or appropriate. Information (4)_____ prices, travel timetables and other factual (5)_____ given in this work is correct at the time of first printing.

SubQuestion No : 69

Q.69 Select the most appropriate option to fill in blank no.4.

Ans

✗ 1. obstructing

✓ 2. regarding

✗ 3. concerned

✗ 4. related

Question ID : **264330167900**
Option 1 ID : **264330658525**
Option 2 ID : **264330658526**
Option 3 ID : **264330658524**
Option 4 ID : **264330658523**
Status : **Answered**
Chosen Option : **4**

Comprehension:

In the following passage, some words have been deleted. Read the passage carefully and select the most appropriate option to fill in each blank.

Cambridge University Press (1)_____ no responsibility for the persistence or accuracy of URLs for external or third-party internet websites referred to in (2)_____ publication, and (3)_____ guarantee that any content on such websites is, or will remain, accurate or appropriate. Information (4)_____ prices, travel timetables and other factual (5)_____ given in this work is correct at the time of first printing.

SubQuestion No : 70

Q.70 Select the most appropriate option to fill in blank no.5.

Ans

✓ 1. information

✗ 2. material

✗ 3. opinions

✗ 4. illustration

Question ID : **264330167901**
Option 1 ID : **264330658529**
Option 2 ID : **264330658527**
Option 3 ID : **264330658528**
Option 4 ID : **264330658530**
Status : **Answered**
Chosen Option : **1**

Comprehension:

In the following passage, some words have been deleted. Read the passage carefully and select the most appropriate option to fill in each blank.
(1)_____, there are numerous products available for customers to select from, whether they are using a physical store or (2)_____ online shopping platform. Almost every product or brand has (3)_____ own USP, packaging, colour combinations and more as marketing tactics, which it uses to market itself to the customers in a (4)_____ manner. Brands find it (5)_____ challenging to engage consumers as their attention spans are dwindling at an accelerated rate.

SubQuestion No : 71

Q.71 Select the most appropriate option to fill in blank number 1.

Ans
✗ 1. Long ago
✗ 2. In future
✓ 3. Today
✗ 4. Yesterday

Question ID : **264330167944**
Option 1 ID : **264330658673**
Option 2 ID : **264330658674**
Option 3 ID : **264330658671**
Option 4 ID : **264330658672**
Status : **Answered**
Chosen Option : **3**

Comprehension:

In the following passage, some words have been deleted. Read the passage carefully and select the most appropriate option to fill in each blank.
(1)_____, there are numerous products available for customers to select from, whether they are using a physical store or (2)_____ online shopping platform. Almost every product or brand has (3)_____ own USP, packaging, colour combinations and more as marketing tactics, which it uses to market itself to the customers in a (4)_____ manner. Brands find it (5)_____ challenging to engage consumers as their attention spans are dwindling at an accelerated rate.

SubQuestion No : 72

Q.72 Select the most appropriate option to fill in blank number 2.

Ans
✓ 1. an
✗ 2. in
✗ 3. a
✗ 4. the

Question ID : **264330167945**
Option 1 ID : **264330658675**
Option 2 ID : **264330658678**
Option 3 ID : **264330658676**
Option 4 ID : **264330658677**
Status : **Answered**
Chosen Option : **1**

Comprehension:

In the following passage, some words have been deleted. Read the passage carefully and select the most appropriate option to fill in each blank.
(1)_____, there are numerous products available for customers to select from, whether they are using a physical store or (2)_____ online shopping platform. Almost every product or brand has (3)_____ own USP, packaging, colour combinations and more as marketing tactics, which it uses to market itself to the customers in a (4)_____ manner. Brands find it (5)_____ challenging to engage consumers as their attention spans are dwindling at an accelerated rate.

SubQuestion No : 73

Q.73 Select the most appropriate option to fill in blank number 3.

Ans
✔ 1. its
✘ 2. their
✘ 3. there
✘ 4. it's

Question ID : **264330167946**
Option 1 ID : **264330658681**
Option 2 ID : **264330658679**
Option 3 ID : **264330658680**
Option 4 ID : **264330658682**
Status : **Answered**
Chosen Option : **4**

Comprehension:

In the following passage, some words have been deleted. Read the passage carefully and select the most appropriate option to fill in each blank.
(1)_____, there are numerous products available for customers to select from, whether they are using a physical store or (2)_____ online shopping platform. Almost every product or brand has (3)_____ own USP, packaging, colour combinations and more as marketing tactics, which it uses to market itself to the customers in a (4)_____ manner. Brands find it (5)_____ challenging to engage consumers as their attention spans are dwindling at an accelerated rate.

SubQuestion No : 74

Q.74 Select the most appropriate option to fill in blank number 4.

Ans
✘ 1. minute
✘ 2. silent
✔ 3. unique
✘ 4. strangely

Question ID : **264330167947**
Option 1 ID : **264330658686**
Option 2 ID : **264330658684**
Option 3 ID : **264330658685**
Option 4 ID : **264330658683**
Status : **Answered**
Chosen Option : **3**

Comprehension:

In the following passage, some words have been deleted. Read the passage carefully and select the most appropriate option to fill in each blank.
(1)_____, there are numerous products available for customers to select from, whether they are using a physical store or (2)_____ online shopping platform. Almost every product or brand has (3)_____ own USP, packaging, colour combinations and more as marketing tactics, which it uses to market itself to the customers in a (4)_____ manner. Brands find it (5)_____ challenging to engage consumers as their attention spans are dwindling at an accelerated rate.

SubQuestion No : 75

Q.75 Select the most appropriate option to fill in blank number 5.

Ans

✗ 1. increase

✗ 2. increasing

✓ 3. increasingly

✗ 4. increased

Question ID : **264330167948**
Option 1 ID : **264330658687**
Option 2 ID : **264330658689**
Option 3 ID : **264330658690**
Option 4 ID : **264330658688**
Status : **Answered**
Chosen Option : **3**

Comprehension:

In the following passage, some words have been deleted. Read the passage carefully and select the most appropriate option to fill in each blank.
Many years ago, when the art of stunting plants was quite unheard of 1._____ in remote areas of India, Buddhist monks in isolated monasteries in Tibet stunted trees like the oak, orange tree, peepal tree, etc, watching with 2._____ the tree still flowering and 3._____ fruit regardless of this 'deformity'. Since the trees looked so artistically 4._____, the art was learnt by some Chinese monks who taught 'Bonsai' making, an art that became most sought 5._____ in China.

SubQuestion No : 76

Q.76 Select the most appropriate option to fill in blank number 1.

Ans

✓ 1. except

✗ 2. always

✗ 3. expect

✗ 4. excerpt

Question ID : **264330168259**
Option 1 ID : **264330659904**
Option 2 ID : **264330659903**
Option 3 ID : **264330659905**
Option 4 ID : **264330659906**
Status : **Answered**
Chosen Option : **1**

Comprehension:

In the following passage, some words have been deleted. Read the passage carefully and select the most appropriate option to fill in each blank.
Many years ago, when the art of stunting plants was quite unheard of 1._____ in remote areas of India, Buddhist monks in isolated monasteries in Tibet stunted trees like the oak, orange tree, peepal tree, etc, watching with 2._____ the tree still flowering and 3._____ fruit regardless of this 'deformity'. Since the trees looked so artistically 4._____, the art was learnt by some Chinese monks who taught 'Bonsai' making, an art that became most sought 5._____ in China.

SubQuestion No : 77

Q.77 Select the most appropriate option to fill in blank number 2.

Ans

✗ 1. entertainment

✗ 2. embarrassment

✓ 3. excitement

✗ 4. encouragement

Question ID : **264330168260**
Option 1 ID : **264330659908**
Option 2 ID : **264330659910**
Option 3 ID : **264330659907**
Option 4 ID : **264330659909**
Status : **Answered**
Chosen Option : **3**

Comprehension:

In the following passage, some words have been deleted. Read the passage carefully and select the most appropriate option to fill in each blank.
Many years ago, when the art of stunting plants was quite unheard of 1._____ in remote areas of India, Buddhist monks in isolated monasteries in Tibet stunted trees like the oak, orange tree, peepal tree, etc, watching with 2._____ the tree still flowering and 3._____ fruit regardless of this 'deformity'. Since the trees looked so artistically 4._____, the art was learnt by some Chinese monks who taught 'Bonsai' making, an art that became most sought 5._____ in China.

SubQuestion No : 78

Q.78 Select the most appropriate option to fill in blank number 3.

Ans

✗ 1. losing

✗ 2. rising

✓ 3. bearing

✗ 4. ending

Question ID : **264330168261**
Option 1 ID : **264330659912**
Option 2 ID : **264330659911**
Option 3 ID : **264330659914**
Option 4 ID : **264330659913**
Status : **Answered**
Chosen Option : **2**

Comprehension:

In the following passage, some words have been deleted. Read the passage carefully and select the most appropriate option to fill in each blank.
Many years ago, when the art of stunting plants was quite unheard of 1._____ in remote areas of India, Buddhist monks in isolated monasteries in Tibet stunted trees like the oak, orange tree, peepal tree, etc, watching with 2._____ the tree still flowering and 3._____ fruit regardless of this 'deformity'. Since the trees looked so artistically 4._____, the art was learnt by some Chinese monks who taught 'Bonsai' making, an art that became most sought 5._____ in China.

SubQuestion No : 79

Q.79 Select the most appropriate option to fill in blank number 4.

Ans
✔ 1. beautiful
✘ 2. cheerful
✘ 3. harmful
✘ 4. fruitful

Question ID : **264330168262**
Option 1 ID : **264330659917**
Option 2 ID : **264330659916**
Option 3 ID : **264330659918**
Option 4 ID : **264330659915**
Status : **Answered**
Chosen Option : **1**

Comprehension:

In the following passage, some words have been deleted. Read the passage carefully and select the most appropriate option to fill in each blank.
Many years ago, when the art of stunting plants was quite unheard of 1._____ in remote areas of India, Buddhist monks in isolated monasteries in Tibet stunted trees like the oak, orange tree, peepal tree, etc, watching with 2._____ the tree still flowering and 3._____ fruit regardless of this 'deformity'. Since the trees looked so artistically 4._____, the art was learnt by some Chinese monks who taught 'Bonsai' making, an art that became most sought 5._____ in China.

SubQuestion No : 80

Q.80 Select the most appropriate option to fill in blank number 5.

Ans
✘ 1. about
✘ 2. with
✘ 3. for
✔ 4. after

Question ID : **264330168263**
Option 1 ID : **264330659922**
Option 2 ID : **264330659921**
Option 3 ID : **264330659920**
Option 4 ID : **264330659919**
Status : **Answered**
Chosen Option : **3**

Comprehension:

In the following passage, some words have been deleted. Read the passage carefully and select the most appropriate option to fill in each blank.
Trees are one of the gifts of the nature which are of great (1)_____ for all living beings and environment. They have (2)_____ benefits to living beings providing natural herbs, vegetables, fruits, wood, timber, etc. Trees are the (3)_____ of many birds and insects. They are also considered as the (4)_____ part of the atmosphere which help in reducing pollution. Conserving trees and spreading awareness to plant trees will save the atmosphere from depletion and (5)_____ survival of all forms on earth.

SubQuestion No : 81

Q.81 Select the most appropriate option to fill in blank No. 1.

Ans
✗ 1. revolution
✗ 2. transformation
✗ 3. renovation
✓ 4. importance

Question ID : **264330169784**
Option 1 ID : **264330665823**
Option 2 ID : **264330665825**
Option 3 ID : **264330665826**
Option 4 ID : **264330665824**
Status : **Answered**
Chosen Option : **4**

Comprehension:

In the following passage, some words have been deleted. Read the passage carefully and select the most appropriate option to fill in each blank.
Trees are one of the gifts of the nature which are of great (1)_____ for all living beings and environment. They have (2)_____ benefits to living beings providing natural herbs, vegetables, fruits, wood, timber, etc. Trees are the (3)_____ of many birds and insects. They are also considered as the (4)_____ part of the atmosphere which help in reducing pollution. Conserving trees and spreading awareness to plant trees will save the atmosphere from depletion and (5)_____ survival of all forms on earth.

SubQuestion No : 82

Q.82 Select the most appropriate option to fill in blank No. 2.

Ans
✗ 1. minor
✓ 2. ample
✗ 3. acute
✗ 4. less

Question ID : **264330169785**
Option 1 ID : **264330665830**
Option 2 ID : **264330665829**
Option 3 ID : **264330665828**
Option 4 ID : **264330665827**
Status : **Answered**
Chosen Option : **2**

Comprehension:

In the following passage, some words have been deleted. Read the passage carefully and select the most appropriate option to fill in each blank.
Trees are one of the gifts of the nature which are of great (1)_____ for all living beings and environment. They have (2)_____ benefits to living beings providing natural herbs, vegetables, fruits, wood, timber, etc. Trees are the (3)_____ of many birds and insects. They are also considered as the (4)_____ part of the atmosphere which help in reducing pollution. Conserving trees and spreading awareness to plant trees will save the atmosphere from depletion and (5)_____ survival of all forms on earth.

SubQuestion No : 83

Q.83 Select the most appropriate option to fill in blank No. 3.

Ans
✗ 1. refuge
✗ 2. terrain
✓ 3. abode
✗ 4. asylum

Question ID : **264330169786**
Option 1 ID : **264330665831**
Option 2 ID : **264330665834**
Option 3 ID : **264330665832**
Option 4 ID : **264330665833**
Status : **Answered**
Chosen Option : **4**

Comprehension:

In the following passage, some words have been deleted. Read the passage carefully and select the most appropriate option to fill in each blank.
Trees are one of the gifts of the nature which are of great (1)_____ for all living beings and environment. They have (2)_____ benefits to living beings providing natural herbs, vegetables, fruits, wood, timber, etc. Trees are the (3)_____ of many birds and insects. They are also considered as the (4)_____ part of the atmosphere which help in reducing pollution. Conserving trees and spreading awareness to plant trees will save the atmosphere from depletion and (5)_____ survival of all forms on earth.

SubQuestion No : 84

Q.84 Select the most appropriate option to fill in blank No. 4.

Ans
✗ 1. trivial
✗ 2. superficial
✓ 3. integral
✗ 4. petty

Question ID : **264330169787**
Option 1 ID : **264330665835**
Option 2 ID : **264330665838**
Option 3 ID : **264330665836**
Option 4 ID : **264330665837**
Status : **Answered**
Chosen Option : **3**

Comprehension:

In the following passage, some words have been deleted. Read the passage carefully and select the most appropriate option to fill in each blank.
Trees are one of the gifts of the nature which are of great (1)_____ for all living beings and environment. They have (2)_____ benefits to living beings providing natural herbs, vegetables, fruits, wood, timber, etc. Trees are the (3)_____ of many birds and insects. They are also considered as the (4)_____ part of the atmosphere which help in reducing pollution. Conserving trees and spreading awareness to plant trees will save the atmosphere from depletion and (5)_____ survival of all forms on earth.

SubQuestion No : 85

Q.85 Select the most appropriate option to fill in blank No. 5.

Ans
✗ 1. refuse
✗ 2. pretend
✓ 3. ensure
✗ 4. rebuke

Question ID : **264330169788**
Option 1 ID : **264330665839**
Option 2 ID : **264330665842**
Option 3 ID : **264330665840**
Option 4 ID : **264330665841**
Status : **Answered**
Chosen Option : **3**

Comprehension:

Read the given passage and answer the questions that follow.
An important skill we all need to learn, in my opinion, is not to have preconceived notions about anything. Having said that I also know how difficult a thing it can be!
To drop the burden of preconceived notions, we need to unlearn a few things, which again is a tough thing to do. Very early on, we start cramming our brains with ideas and opinions. These notions might have entered our mind from our family, parents, society or some of the books we might have read. We need to understand the fact that everything in life keeps changing and we just cannot stick to something only because that thought might have entered our brains years back!
I always thought ice-creams or chilled items were bad for a child having a cold or a running nose. I was terribly surprised when a GP in London told my four-year-old grandson with a cold to go ahead and have a popsicle. Later I found out that there is no scientific evidence to prove that an ice-cream or a popsicle can aggravate a cold!

SubQuestion No : 86

Q.86 Select the most appropriate theme of the passage.

Ans
✗ 1. The significance of seeking professional advice
✗ 2. The need for evidence-based decision making
✓ 3. The influence of personal experiences on our beliefs
✗ 4. The role of scientific evidence in debunking misconceptions

Question ID : **264330170220**
Option 1 ID : **264330667553**
Option 2 ID : **264330667554**
Option 3 ID : **264330667552**
Option 4 ID : **264330667551**
Status : **Answered**
Chosen Option : **3**

Comprehension:

Read the given passage and answer the questions that follow.
An important skill we all need to learn, in my opinion, is not to have preconceived notions about anything. Having said that I also know how difficult a thing it can be!
To drop the burden of preconceived notions, we need to unlearn a few things, which again is a tough thing to do. Very early on, we start cramming our brains with ideas and opinions. These notions might have entered our mind from our family, parents, society or some of the books we might have read. We need to understand the fact that everything in life keeps changing and we just cannot stick to something only because that thought might have entered our brains years back!
I always thought ice-creams or chilled items were bad for a child having a cold or a running nose. I was terribly surprised when a GP in London told my four-year-old grandson with a cold to go ahead and have a popsicle. Later I found out that there is no scientific evidence to prove that an ice-cream or a popsicle can aggravate a cold!

SubQuestion No : 87

Q.87 Select the statement that is correct according to the passage.

Ans
✗ 1. Scientific research has proven that ice-creams worsen cold symptoms.
✗ 2. The author's grandson was advised to consume ice-creams to treat his cold.
✓ 3. Unlearning preconceived notions is a tough thing to do.
✗ 4. Unlearning preconceived notions is an effortless process.

Question ID : **264330170219**
Option 1 ID : **264330667547**
Option 2 ID : **264330667548**
Option 3 ID : **264330667549**
Option 4 ID : **264330667550**
Status : **Answered**
Chosen Option : **3**

Comprehension:

Read the given passage and answer the questions that follow.
An important skill we all need to learn, in my opinion, is not to have preconceived notions about anything. Having said that I also know how difficult a thing it can be!
To drop the burden of preconceived notions, we need to unlearn a few things, which again is a tough thing to do. Very early on, we start cramming our brains with ideas and opinions. These notions might have entered our mind from our family, parents, society or some of the books we might have read. We need to understand the fact that everything in life keeps changing and we just cannot stick to something only because that thought might have entered our brains years back!
I always thought ice-creams or chilled items were bad for a child having a cold or a running nose. I was terribly surprised when a GP in London told my four-year-old grandson with a cold to go ahead and have a popsicle. Later I found out that there is no scientific evidence to prove that an ice-cream or a popsicle can aggravate a cold!

SubQuestion No : 88

Q.88 Select the most appropriate title for the given passage.

Ans
✗ 1. Evaluating Our Superstitions
✗ 2. Challenging the Thought Process
✓ 3. Unlearning Preconceived Notions
✗ 4. The Power of Our Mind

Question ID : **264330170216**
Option 1 ID : **264330667536**
Option 2 ID : **264330667538**
Option 3 ID : **264330667535**
Option 4 ID : **264330667537**
Status : **Answered**
Chosen Option : **3**

Comprehension:

Read the given passage and answer the questions that follow.
An important skill we all need to learn, in my opinion, is not to have preconceived notions about anything. Having said that I also know how difficult a thing it can be!
To drop the burden of preconceived notions, we need to unlearn a few things, which again is a tough thing to do. Very early on, we start cramming our brains with ideas and opinions. These notions might have entered our mind from our family, parents, society or some of the books we might have read. We need to understand the fact that everything in life keeps changing and we just cannot stick to something only because that thought might have entered our brains years back!
I always thought ice-creams or chilled items were bad for a child having a cold or a running nose. I was terribly surprised when a GP in London told my four-year-old grandson with a cold to go ahead and have a popsicle. Later I found out that there is no scientific evidence to prove that an ice-cream or a popsicle can aggravate a cold!

SubQuestion No : 89

Q.89 What is the tone of the passage?

Ans
✔ 1. Reflective
✘ 2. Sarcastic
✘ 3. Humorous
✘ 4. Humanistic

Question ID : **264330170217**
Option 1 ID : **264330667540**
Option 2 ID : **264330667541**
Option 3 ID : **264330667542**
Option 4 ID : **264330667539**
Status : **Answered**
Chosen Option : **3**

Comprehension:

Read the given passage and answer the questions that follow.
An important skill we all need to learn, in my opinion, is not to have preconceived notions about anything. Having said that I also know how difficult a thing it can be!
To drop the burden of preconceived notions, we need to unlearn a few things, which again is a tough thing to do. Very early on, we start cramming our brains with ideas and opinions. These notions might have entered our mind from our family, parents, society or some of the books we might have read. We need to understand the fact that everything in life keeps changing and we just cannot stick to something only because that thought might have entered our brains years back!
I always thought ice-creams or chilled items were bad for a child having a cold or a running nose. I was terribly surprised when a GP in London told my four-year-old grandson with a cold to go ahead and have a popsicle. Later I found out that there is no scientific evidence to prove that an ice-cream or a popsicle can aggravate a cold!

SubQuestion No : 90

Q.90 Select the most appropriate ANTONYM of the given word used in the passage.
Aggravate

Ans
✘ 1. Pester
✔ 2. Alleviate
✘ 3. Annihilate
✘ 4. Destroy

Question ID : **264330170218**
Option 1 ID : **264330667545**
Option 2 ID : **264330667546**
Option 3 ID : **264330667544**
Option 4 ID : **264330667543**
Status : **Answered**
Chosen Option : **2**

Comprehension:

Read the given passage and answer the questions that follow.
The term 'personalised learning' has been in vogue for a long time. Earlier, it referred to a one-to-one tutoring system, mostly for the privileged. Today, it refers to learning that prioritises an individual student's requirements and uses flexible instructional practices in terms of content, pace and materials. Learning need not be linear as, sometimes, learners may have to take a step back if not equipped with the necessary schemata to understand the content. The entire learning process becomes student-centric and the students are encouraged to design their own learning pathways.
Artificial Intelligence (AI) and Data Analytics play a major role in online and hybrid learning platforms. Globally, HEIs are introducing programmes where AI provides the platform to launch personalised learning. Technology provides a variety of materials in various formats to suit different students and monitor and assess their progress. However, it does not undermine the teacher's role. There are areas such as communication and collaborative skills, and emotional intelligence, which require human intervention. Therefore, the role of teachers in personalised learning remains as important as it is in traditional learning. AI can never replace educators; it can only enhance and support personalised learning by providing automated tasks, assessment platforms and feedback.
Many paths of study emerge and all ultimately merge with the curriculum's common learning outcome. Thus, the pattern of education becomes student-centric. This systemic change gives a new dimension to the teaching-learning process where teaching becomes counseling, and the teacher becomes a mentor. The students are motivated to take control of their learning and become autonomous.

SubQuestion No : 91

Q.91 Select an appropriate title for the given passage.

Ans

✗ 1. Personalised Learning Aims at Teachers' Strength

✗ 2. Technology Formats to Assess Students' Intellect

✗ 3. The Latest Trends of Content

✓ 4. Student-Centric Pedagogy Fosters Learner Autonomy

Question ID : **264330169184**
Option 1 ID : **264330663529**
Option 2 ID : **264330663530**
Option 3 ID : **264330663527**
Option 4 ID : **264330663528**
Status : **Answered**
Chosen Option : **4**

Comprehension:

Read the given passage and answer the questions that follow.
The term 'personalised learning' has been in vogue for a long time. Earlier, it referred to a one-to-one tutoring system, mostly for the privileged. Today, it refers to learning that prioritises an individual student's requirements and uses flexible instructional practices in terms of content, pace and materials. Learning need not be linear as, sometimes, learners may have to take a step back if not equipped with the necessary schemata to understand the content. The entire learning process becomes student-centric and the students are encouraged to design their own learning pathways.
Artificial Intelligence (AI) and Data Analytics play a major role in online and hybrid learning platforms. Globally, HEIs are introducing programmes where AI provides the platform to launch personalised learning. Technology provides a variety of materials in various formats to suit different students and monitor and assess their progress. However, it does not undermine the teacher's role. There are areas such as communication and collaborative skills, and emotional intelligence, which require human intervention. Therefore, the role of teachers in personalised learning remains as important as it is in traditional learning. AI can never replace educators; it can only enhance and support personalised learning by providing automated tasks, assessment platforms and feedback.
Many paths of study emerge and all ultimately merge with the curriculum's common learning outcome. Thus, the pattern of education becomes student-centric. This systemic change gives a new dimension to the teaching-learning process where teaching becomes counseling, and the teacher becomes a mentor. The students are motivated to take control of their learning and become autonomous.

SubQuestion No : 92

Q.92 What is the tone of the given passage?

Ans
✔ 1. Supportive and encouraging
✘ 2. Sorrowful and sympathetic
✘ 3. Humorous and amusing
✘ 4. Outraged and angry

Question ID : **264330169188**
Option 1 ID : **264330663544**
Option 2 ID : **264330663543**
Option 3 ID : **264330663546**
Option 4 ID : **264330663545**
Status : **Answered**
Chosen Option : **1**

Comprehension:

Read the given passage and answer the questions that follow.
The term 'personalised learning' has been in vogue for a long time. Earlier, it referred to a one-to-one tutoring system, mostly for the privileged. Today, it refers to learning that prioritises an individual student's requirements and uses flexible instructional practices in terms of content, pace and materials. Learning need not be linear as, sometimes, learners may have to take a step back if not equipped with the necessary schemata to understand the content. The entire learning process becomes student-centric and the students are encouraged to design their own learning pathways.
Artificial Intelligence (AI) and Data Analytics play a major role in online and hybrid learning platforms. Globally, HEIs are introducing programmes where AI provides the platform to launch personalised learning. Technology provides a variety of materials in various formats to suit different students and monitor and assess their progress. However, it does not undermine the teacher's role. There are areas such as communication and collaborative skills, and emotional intelligence, which require human intervention. Therefore, the role of teachers in personalised learning remains as important as it is in traditional learning. AI can never replace educators; it can only enhance and support personalised learning by providing automated tasks, assessment platforms and feedback.
Many paths of study emerge and all ultimately merge with the curriculum's common learning outcome. Thus, the pattern of education becomes student-centric. This systemic change gives a new dimension to the teaching-learning process where teaching becomes counseling, and the teacher becomes a mentor. The students are motivated to take control of their learning and become autonomous.

SubQuestion No : 93

Q.93 What is the best summary of the given passage?

Ans

✗ 1. The role of teachers in personalised learning does not remain as important as it is in traditional learning.

✗ 2. Artificial Intelligence includes mimicking human cognitive activity and giving freedom to the students to study in a way that suits them partially.

✓ 3. Personalised learning is tailored to the individual needs of each student.

✗ 4. Student-centric learning engages students as a facilitator in their own learning.

Question ID : **264330169186**
Option 1 ID : **264330663538**
Option 2 ID : **264330663536**
Option 3 ID : **264330663535**
Option 4 ID : **264330663537**
Status : **Answered**
Chosen Option : **3**

Comprehension:

Read the given passage and answer the questions that follow.
The term 'personalised learning' has been in vogue for a long time. Earlier, it referred to a one-to-one tutoring system, mostly for the privileged. Today, it refers to learning that prioritises an individual student's requirements and uses flexible instructional practices in terms of content, pace and materials. Learning need not be linear as, sometimes, learners may have to take a step back if not equipped with the necessary schemata to understand the content. The entire learning process becomes student-centric and the students are encouraged to design their own learning pathways.
Artificial Intelligence (AI) and Data Analytics play a major role in online and hybrid learning platforms. Globally, HEIs are introducing programmes where AI provides the platform to launch personalised learning. Technology provides a variety of materials in various formats to suit different students and monitor and assess their progress. However, it does not undermine the teacher's role. There are areas such as communication and collaborative skills, and emotional intelligence, which require human intervention. Therefore, the role of teachers in personalised learning remains as important as it is in traditional learning. AI can never replace educators; it can only enhance and support personalised learning by providing automated tasks, assessment platforms and feedback.
Many paths of study emerge and all ultimately merge with the curriculum's common learning outcome. Thus, the pattern of education becomes student-centric. This systemic change gives a new dimension to the teaching-learning process where teaching becomes counseling, and the teacher becomes a mentor. The students are motivated to take control of their learning and become autonomous.

SubQuestion No : 94

Q.94 The most appropriate synonym of the word 'linear' is:

Ans
✗ 1. ambiguous
✓ 2. continuous
✗ 3. rapid
✗ 4. variable

Question ID : **264330169187**
Option 1 ID : **264330663540**
Option 2 ID : **264330663542**
Option 3 ID : **264330663539**
Option 4 ID : **264330663541**
Status : **Answered**
Chosen Option : **4**

Comprehension:

Read the given passage and answer the questions that follow.
The term 'personalised learning' has been in vogue for a long time. Earlier, it referred to a one-to-one tutoring system, mostly for the privileged. Today, it refers to learning that prioritises an individual student's requirements and uses flexible instructional practices in terms of content, pace and materials. Learning need not be linear as, sometimes, learners may have to take a step back if not equipped with the necessary schemata to understand the content. The entire learning process becomes student-centric and the students are encouraged to design their own learning pathways.
Artificial Intelligence (AI) and Data Analytics play a major role in online and hybrid learning platforms. Globally, HEIs are introducing programmes where AI provides the platform to launch personalised learning. Technology provides a variety of materials in various formats to suit different students and monitor and assess their progress. However, it does not undermine the teacher's role. There are areas such as communication and collaborative skills, and emotional intelligence, which require human intervention. Therefore, the role of teachers in personalised learning remains as important as it is in traditional learning. AI can never replace educators; it can only enhance and support personalised learning by providing automated tasks, assessment platforms and feedback.
Many paths of study emerge and all ultimately merge with the curriculum's common learning outcome. Thus, the pattern of education becomes student-centric. This systemic change gives a new dimension to the teaching-learning process where teaching becomes counseling, and the teacher becomes a mentor. The students are motivated to take control of their learning and become autonomous.

SubQuestion No : 95

Q.95 The passage supports which of the following statements?

Ans

✗ 1. Flexible instructional practices prioritise the learning objectives of the curriculum.

✗ 2. The pattern of education has become teacher-centric today.

✗ 3. Artificial Intelligence and Data Analytics enhance assessment platforms.

✓ 4. The role of teachers in personalised learning remains the same as in traditional learning.

Question ID : **264330169185**
Option 1 ID : **264330663531**
Option 2 ID : **264330663532**
Option 3 ID : **264330663534**
Option 4 ID : **264330663533**
Status : **Answered**
Chosen Option : **4**

Comprehension:

Read the given passage and answer the questions that follow.

Emma had always been a driven and ambitious student. She had a passion for science and medicine, and her dream was to become a doctor. She worked tirelessly throughout her college years, studying long hours and sacrificing her social life in pursuit of her goals. Despite the challenges, Emma was determined to succeed and make a difference in the world.

One fateful evening, while driving home from a late-night study session, Emma's life changed forever. A car came out of nowhere and collided with her vehicle, sending it spinning out of control. When the dust settled, Emma found herself trapped inside the wreckage, unable to move or even scream for help. The accident had left her with a broken leg and several other injuries. Emma was in shock and couldn't believe what had happened to her. She was devastated to think that all her hard work and dedication had been for nothing. She would now have to put her dreams on hold and spend months recovering from her injuries.

As Emma lay in the hospital, she was consumed with anger and frustration. She couldn't understand why this had happened to her, why her life had been turned upside down in an instant. She felt alone and helpless, unable to find any sense of purpose or meaning in her suffering. But as the days turned into weeks, Emma began to notice something different about the people around her. She met a nurse named Mary, who had been working at the hospital for over twenty years. Mary had a kind and caring personality, which Emma found comforting during her stay. She also met a patient named John, who had been in a car accident similar to Emma's. John had suffered a spinal cord injury and was paralysed from the waist down. Despite his condition, John was always positive and never gave up hope.

Emma soon realised that the accident had brought her into contact with these amazing people and had given her the opportunity to learn from them. She learned from Mary how to be kind and caring towards others, even in difficult situations. She learned from John how to be positive and never give up, even when things seem impossible. After several months of recovery, Emma was able to walk again, but she still faced many challenges. She had to work extra hard to catch up with her studies and she had to adjust to life with a permanent scar on her leg. However, she realised that the accident had taught her valuable lessons that would help her become a better doctor. She had learned to empathise with her patients and to be grateful for her own health.

Years later, Emma became a successful doctor and was known for her compassion and empathy towards her patients. She often thought back to the accident and realised that it had been a turning point in her life. It had forced her to slow down and appreciate the small things in life. She was grateful for the people she had met during her recovery and realised that without the accident, she may never have met them. This story reflects that whatever happens, it happens for good. Even though the accident had seemed like a setback for Emma, it had brought her into contact with amazing people and taught her valuable lessons that she would carry with her for the rest of her life. Sometimes, the things we think are obstacles are actually opportunities in disguise. It is up to us to find the silver lining and make the best of every situation.

SubQuestion No : 96

Q.96 Find the ANTONYM of the word 'aggravate' from the passage.

Ans

✔ 1. Oblige

✘ 2. Dedicate

✘ 3. Tease

✘ 4. Irritate

Question ID : **264330168881**
Option 1 ID : **264330662332**
Option 2 ID : **264330662334**
Option 3 ID : **264330662333**
Option 4 ID : **264330662331**
Status : **Answered**
Chosen Option : **1**

Comprehension:

Read the given passage and answer the questions that follow.

Emma had always been a driven and ambitious student. She had a passion for science and medicine, and her dream was to become a doctor. She worked tirelessly throughout her college years, studying long hours and sacrificing her social life in pursuit of her goals. Despite the challenges, Emma was determined to succeed and make a difference in the world.

One fateful evening, while driving home from a late-night study session, Emma's life changed forever. A car came out of nowhere and collided with her vehicle, sending it spinning out of control. When the dust settled, Emma found herself trapped inside the wreckage, unable to move or even scream for help. The accident had left her with a broken leg and several other injuries. Emma was in shock and couldn't believe what had happened to her. She was devastated to think that all her hard work and dedication had been for nothing. She would now have to put her dreams on hold and spend months recovering from her injuries.

As Emma lay in the hospital, she was consumed with anger and frustration. She couldn't understand why this had happened to her, why her life had been turned upside down in an instant. She felt alone and helpless, unable to find any sense of purpose or meaning in her suffering. But as the days turned into weeks, Emma began to notice something different about the people around her. She met a nurse named Mary, who had been working at the hospital for over twenty years. Mary had a kind and caring personality, which Emma found comforting during her stay. She also met a patient named John, who had been in a car accident similar to Emma's. John had suffered a spinal cord injury and was paralysed from the waist down. Despite his condition, John was always positive and never gave up hope.

Emma soon realised that the accident had brought her into contact with these amazing people and had given her the opportunity to learn from them. She learned from Mary how to be kind and caring towards others, even in difficult situations. She learned from John how to be positive and never give up, even when things seem impossible. After several months of recovery, Emma was able to walk again, but she still faced many challenges. She had to work extra hard to catch up with her studies and she had to adjust to life with a permanent scar on her leg. However, she realised that the accident had taught her valuable lessons that would help her become a better doctor. She had learned to empathise with her patients and to be grateful for her own health.

Years later, Emma became a successful doctor and was known for her compassion and empathy towards her patients. She often thought back to the accident and realised that it had been a turning point in her life. It had forced her to slow down and appreciate the small things in life. She was grateful for the people she had met during her recovery and realised that without the accident, she may never have met them. This story reflects that whatever happens, it happens for good. Even though the accident had seemed like a setback for Emma, it had brought her into contact with amazing people and taught her valuable lessons that she would carry with her for the rest of her life. Sometimes, the things we think are obstacles are actually opportunities in disguise. It is up to us to find the silver lining and make the best of every situation.

SubQuestion No : 97

Q.97 What was Emma's dream before the accident?

Ans

✗ 1. To become a lawyer

✗ 2. To become a teacher

✓ 3. To become a doctor

✗ 4. To become a nurse

Question ID : **264330168877**
Option 1 ID : **264330662318**
Option 2 ID : **264330662317**
Option 3 ID : **264330662316**
Option 4 ID : **264330662315**
Status : **Answered**
Chosen Option : **3**

Comprehension:

Read the given passage and answer the questions that follow.
Emma had always been a driven and ambitious student. She had a passion for science and medicine, and her dream was to become a doctor. She worked tirelessly throughout her college years, studying long hours and sacrificing her social life in pursuit of her goals. Despite the challenges, Emma was determined to succeed and make a difference in the world.
One fateful evening, while driving home from a late-night study session, Emma's life changed forever. A car came out of nowhere and collided with her vehicle, sending it spinning out of control. When the dust settled, Emma found herself trapped inside the wreckage, unable to move or even scream for help. The accident had left her with a broken leg and several other injuries. Emma was in shock and couldn't believe what had happened to her. She was devastated to think that all her hard work and dedication had been for nothing. She would now have to put her dreams on hold and spend months recovering from her injuries.
As Emma lay in the hospital, she was consumed with anger and frustration. She couldn't understand why this had happened to her, why her life had been turned upside down in an instant. She felt alone and helpless, unable to find any sense of purpose or meaning in her suffering. But as the days turned into weeks, Emma began to notice something different about the people around her. She met a nurse named Mary, who had been working at the hospital for over twenty years. Mary had a kind and caring personality, which Emma found comforting during her stay. She also met a patient named John, who had been in a car accident similar to Emma's. John had suffered a spinal cord injury and was paralysed from the waist down. Despite his condition, John was always positive and never gave up hope.
Emma soon realised that the accident had brought her into contact with these amazing people and had given her the opportunity to learn from them. She learned from Mary how to be kind and caring towards others, even in difficult situations. She learned from John how to be positive and never give up, even when things seem impossible. After several months of recovery, Emma was able to walk again, but she still faced many challenges. She had to work extra hard to catch up with her studies and she had to adjust to life with a permanent scar on her leg. However, she realised that the accident had taught her valuable lessons that would help her become a better doctor. She had learned to empathise with her patients and to be grateful for her own health.
Years later, Emma became a successful doctor and was known for her compassion and empathy towards her patients. She often thought back to the accident and realised that it had been a turning point in her life. It had forced her to slow down and appreciate the small things in life. She was grateful for the people she had met during her recovery and realised that without the accident, she may never have met them. This story reflects that whatever happens, it happens for good. Even though the accident had seemed like a setback for Emma, it had brought her into contact with amazing people and taught her valuable lessons that she would carry with her for the rest of her life. Sometimes, the things we think are obstacles are actually opportunities in disguise. It is up to us to find the silver lining and make the best of every situation.

SubQuestion No : 98

Q.98 What challenges did Emma face after her recovery?

Ans
✔ 1. She had to adjust to life with a permanent scar on her leg.
✘ 2. She had to adjust to life with a permanent scar on her face.
✘ 3. She had to adjust to life with a permanent scar on her back.
✘ 4. She had to adjust to life with a permanent scar on her arm.

Question ID : **264330168878**
Option 1 ID : **264330662319**
Option 2 ID : **264330662321**
Option 3 ID : **264330662322**
Option 4 ID : **264330662320**
Status : **Answered**
Chosen Option : **1**

Comprehension:

Read the given passage and answer the questions that follow.
Emma had always been a driven and ambitious student. She had a passion for science and medicine, and her dream was to become a doctor. She worked tirelessly throughout her college years, studying long hours and sacrificing her social life in pursuit of her goals. Despite the challenges, Emma was determined to succeed and make a difference in the world.
One fateful evening, while driving home from a late-night study session, Emma's life changed forever. A car came out of nowhere and collided with her vehicle, sending it spinning out of control. When the dust settled, Emma found herself trapped inside the wreckage, unable to move or even scream for help. The accident had left her with a broken leg and several other injuries. Emma was in shock and couldn't believe what had happened to her. She was devastated to think that all her hard work and dedication had been for nothing. She would now have to put her dreams on hold and spend months recovering from her injuries.
As Emma lay in the hospital, she was consumed with anger and frustration. She couldn't understand why this had happened to her, why her life had been turned upside down in an instant. She felt alone and helpless, unable to find any sense of purpose or meaning in her suffering. But as the days turned into weeks, Emma began to notice something different about the people around her. She met a nurse named Mary, who had been working at the hospital for over twenty years. Mary had a kind and caring personality, which Emma found comforting during her stay. She also met a patient named John, who had been in a car accident similar to Emma's. John had suffered a spinal cord injury and was paralysed from the waist down. Despite his condition, John was always positive and never gave up hope.
Emma soon realised that the accident had brought her into contact with these amazing people and had given her the opportunity to learn from them. She learned from Mary how to be kind and caring towards others, even in difficult situations. She learned from John how to be positive and never give up, even when things seem impossible. After several months of recovery, Emma was able to walk again, but she still faced many challenges. She had to work extra hard to catch up with her studies and she had to adjust to life with a permanent scar on her leg. However, she realised that the accident had taught her valuable lessons that would help her become a better doctor. She had learned to empathise with her patients and to be grateful for her own health.
Years later, Emma became a successful doctor and was known for her compassion and empathy towards her patients. She often thought back to the accident and realised that it had been a turning point in her life. It had forced her to slow down and appreciate the small things in life. She was grateful for the people she had met during her recovery and realised that without the accident, she may never have met them. This story reflects that whatever happens, it happens for good. Even though the accident had seemed like a setback for Emma, it had brought her into contact with amazing people and taught her valuable lessons that she would carry with her for the rest of her life. Sometimes, the things we think are obstacles are actually opportunities in disguise. It is up to us to find the silver lining and make the best of every situation.

SubQuestion No : 99

Q.99 What is the significance of the patient John in the story?

Ans

✔ 1. He helps Emma recover from her injuries and shows her how to be positive and never give up

✘ 2. He is a fellow colleague of Emma's who is also recovering from an injury

✘ 3. He teaches Emma how to be kind and caring towards others, even in difficult situations

✘ 4. He is a doctor who specialises in spinal cord injuries and helps Emma learn about the medical field

Question ID : **264330168880**
Option 1 ID : **264330662328**
Option 2 ID : **264330662329**
Option 3 ID : **264330662327**
Option 4 ID : **264330662330**
Status : **Answered**
Chosen Option : **1**

Comprehension:

Read the given passage and answer the questions that follow.
Emma had always been a driven and ambitious student. She had a passion for science and medicine, and her dream was to become a doctor. She worked tirelessly throughout her college years, studying long hours and sacrificing her social life in pursuit of her goals. Despite the challenges, Emma was determined to succeed and make a difference in the world.
One fateful evening, while driving home from a late-night study session, Emma's life changed forever. A car came out of nowhere and collided with her vehicle, sending it spinning out of control. When the dust settled, Emma found herself trapped inside the wreckage, unable to move or even scream for help. The accident had left her with a broken leg and several other injuries. Emma was in shock and couldn't believe what had happened to her. She was devastated to think that all her hard work and dedication had been for nothing. She would now have to put her dreams on hold and spend months recovering from her injuries.
As Emma lay in the hospital, she was consumed with anger and frustration. She couldn't understand why this had happened to her, why her life had been turned upside down in an instant. She felt alone and helpless, unable to find any sense of purpose or meaning in her suffering. But as the days turned into weeks, Emma began to notice something different about the people around her. She met a nurse named Mary, who had been working at the hospital for over twenty years. Mary had a kind and caring personality, which Emma found comforting during her stay. She also met a patient named John, who had been in a car accident similar to Emma's. John had suffered a spinal cord injury and was paralysed from the waist down. Despite his condition, John was always positive and never gave up hope.
Emma soon realised that the accident had brought her into contact with these amazing people and had given her the opportunity to learn from them. She learned from Mary how to be kind and caring towards others, even in difficult situations. She learned from John how to be positive and never give up, even when things seem impossible. After several months of recovery, Emma was able to walk again, but she still faced many challenges. She had to work extra hard to catch up with her studies and she had to adjust to life with a permanent scar on her leg. However, she realised that the accident had taught her valuable lessons that would help her become a better doctor. She had learned to empathise with her patients and to be grateful for her own health.
Years later, Emma became a successful doctor and was known for her compassion and empathy towards her patients. She often thought back to the accident and realised that it had been a turning point in her life. It had forced her to slow down and appreciate the small things in life. She was grateful for the people she had met during her recovery and realised that without the accident, she may never have met them. This story reflects that whatever happens, it happens for good. Even though the accident had seemed like a setback for Emma, it had brought her into contact with amazing people and taught her valuable lessons that she would carry with her for the rest of her life. Sometimes, the things we think are obstacles are actually opportunities in disguise. It is up to us to find the silver lining and make the best of every situation.

SubQuestion No : 100

Q.100 What is the central theme of the story?

Ans
✗ 1. The value of hard work and dedication in achieving one's dreams
✗ 2. The importance of staying positive in difficult situations
✗ 3. The challenges of recovering from a serious injury
✓ 4. The idea that obstacles can present unexpected opportunities

Question ID : **264330168879**
Option 1 ID : **264330662325**
Option 2 ID : **264330662323**
Option 3 ID : **264330662324**
Option 4 ID : **264330662326**
Status : **Answered**
Chosen Option : **4**